Easter Subtraction

Easter Worksheet

Count the objects and solve the equation.

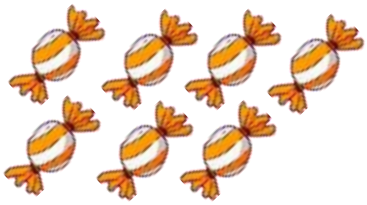
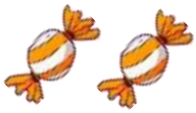

_____ - _____ =

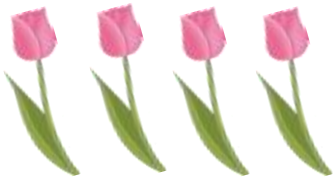
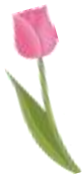

_____ - _____ =

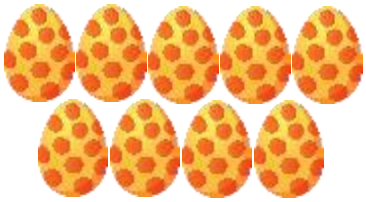
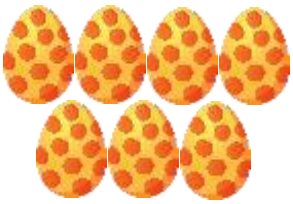

_____ - _____ =

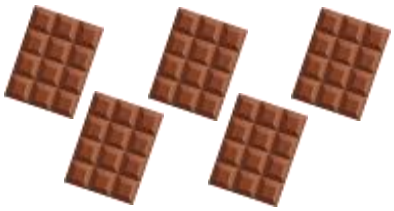
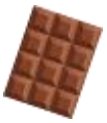

_____ - _____ =

© www.k5learning.com

Easter Subtraction

Easter Worksheet

Count the objects and solve the equation.

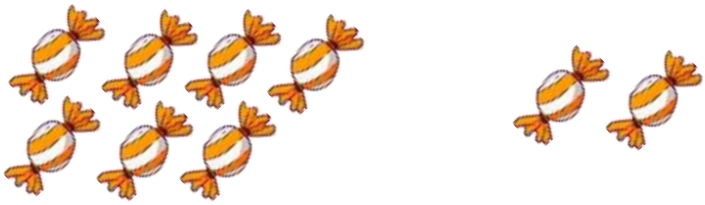

7 - 2 = 5

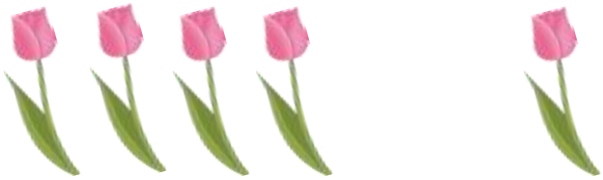

4 - 1 = 3

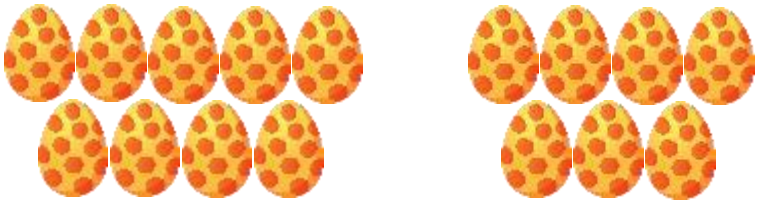

9 - 7 = 2

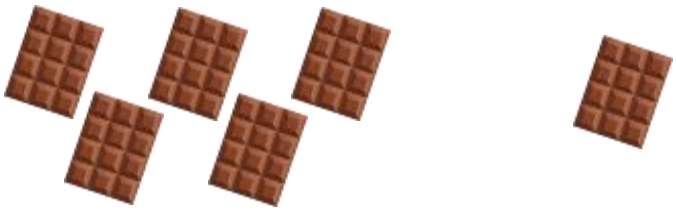

5 - 1 = 4

© www.k5learning.com