Even and odd numbers

Kindergarten Numbers Worksheet

Circle pairs of candies.

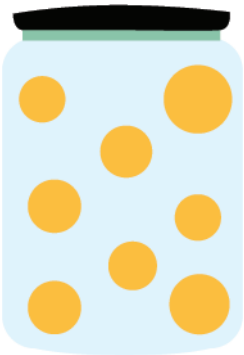

Is there an even number or an odd number?

ODD ☐
EVEN ☐

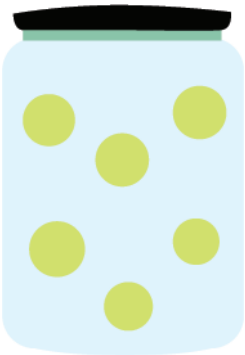

ODD ☐
EVEN ☐

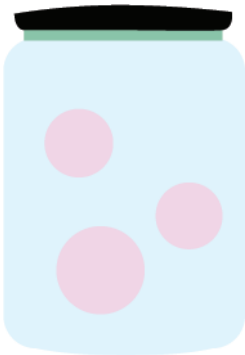

ODD ☐
EVEN ☐

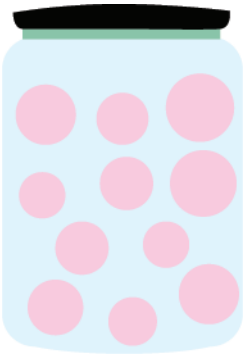

ODD ☐
EVEN ☐

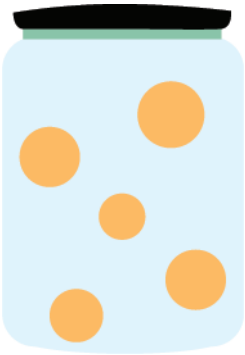

ODD ☐
EVEN ☐

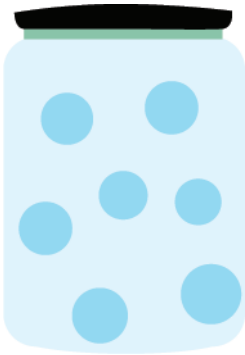

ODD ☐
EVEN ☐

© www.k5learning.com

Even and odd numbers

Answers:

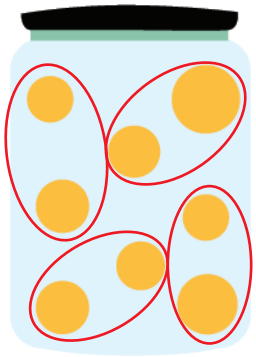

ODD ☐
EVEN ☑

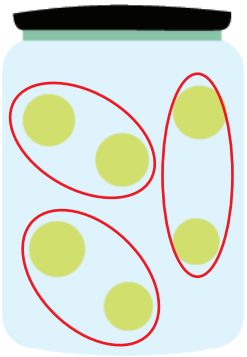

ODD ☐
EVEN ☑

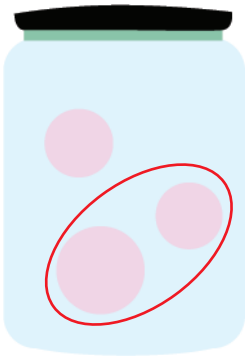

ODD ☑
EVEN ☐

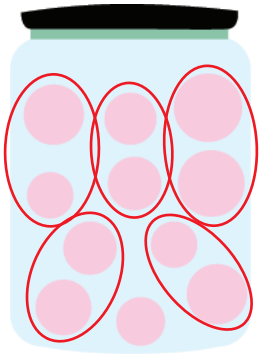

ODD ☑
EVEN ☐

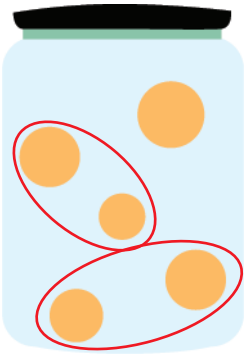

ODD ☑
EVEN ☐

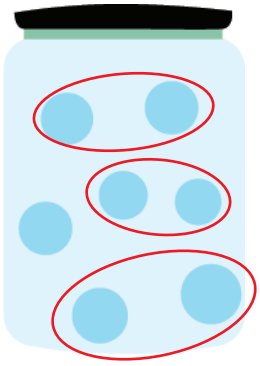

ODD ☑
EVEN ☐

© www.k5learning.com