Counting pennies and dimes

Kindergarten Money Worksheet

Count the coins and match their value to the amounts shown.

1. 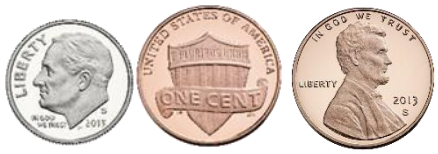

- 21¢

2. 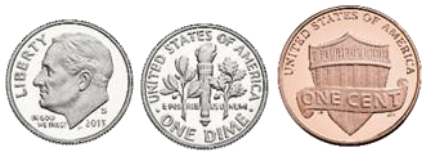

- 31¢

3. 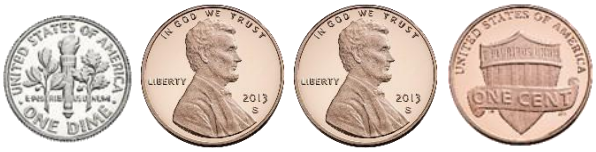

- 12¢

4. 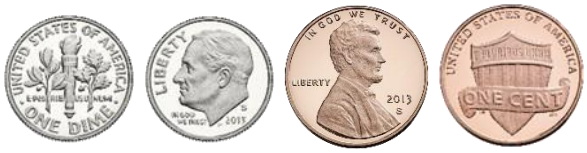

- 13¢

5. 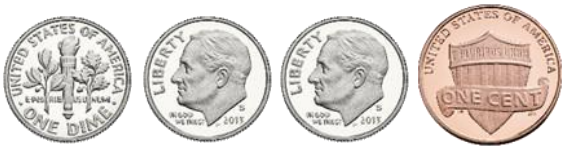

- 14¢

6. 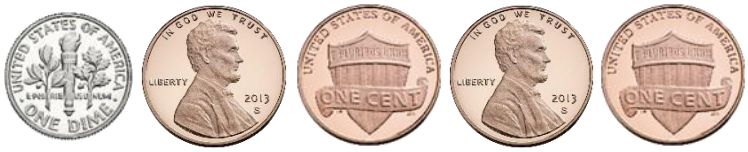

- 22¢

© www.k5learning.com

Counting pennies and dimes

Kindergarten Money Worksheet

Answers:

1. 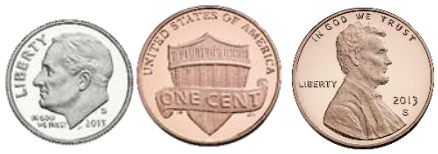

2. 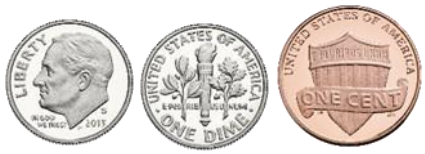

3. 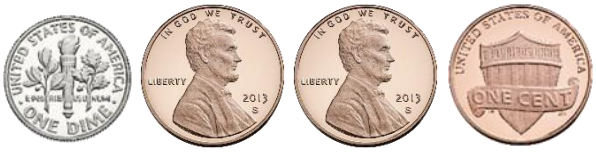

4. 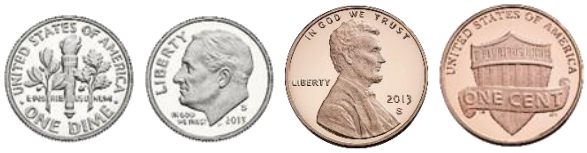

5. 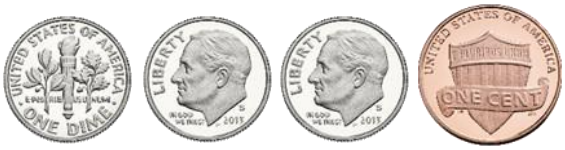

6. 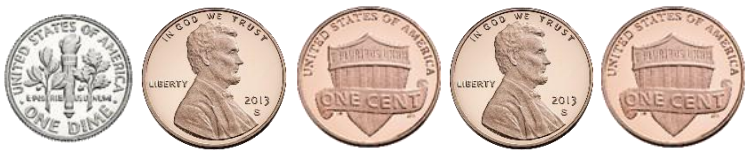

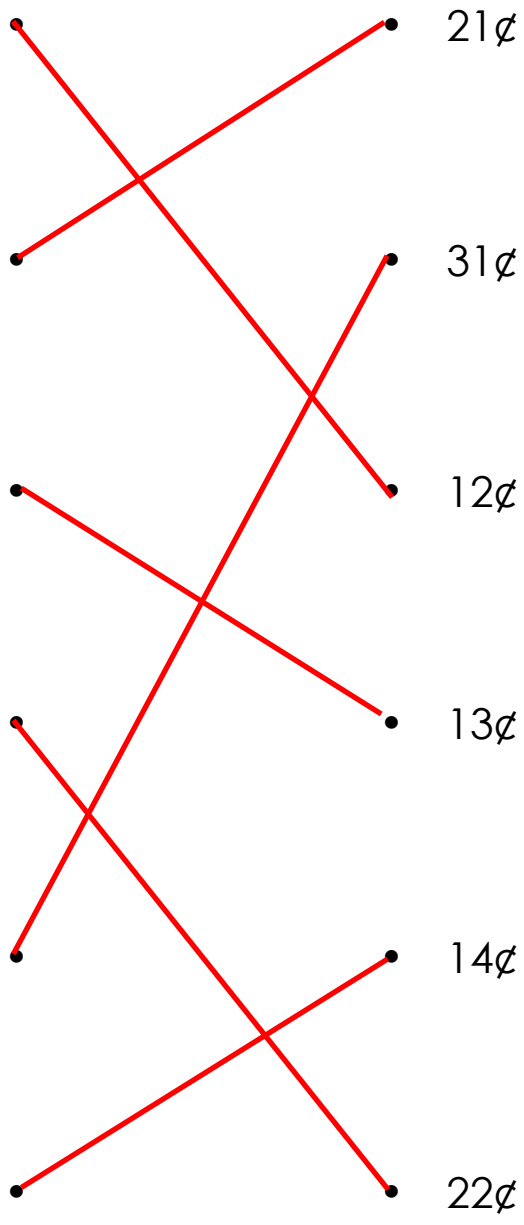

© www.k5learning.com