Counting snacks bar chart

Data and Graphing Worksheet

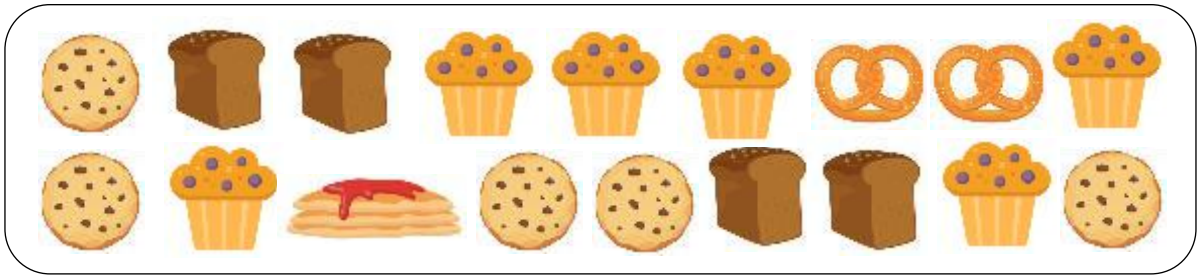

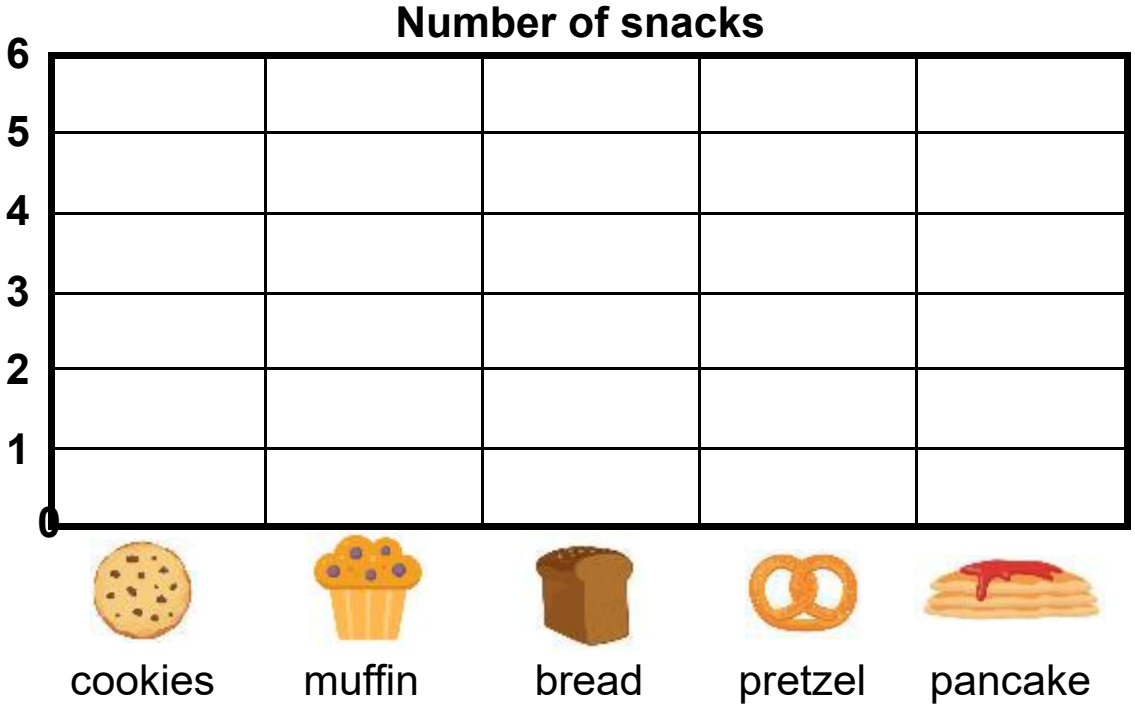

Count each snack.

Make a bar graph by coloring one box for each snack.

1. How many pretzels are there? _____
2. How many bread loaves are there? _____
3. How many cookies are there? _____
4. Which snack has the least in number? _____
5. Which snack has the greatest in number? _____

© www.k5learning.com

Answers

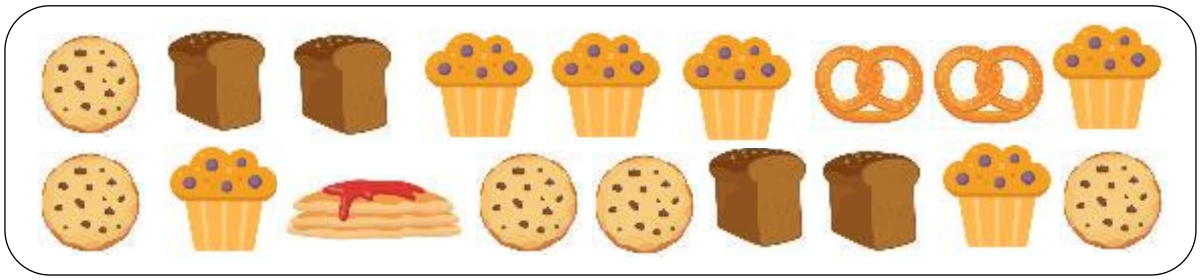

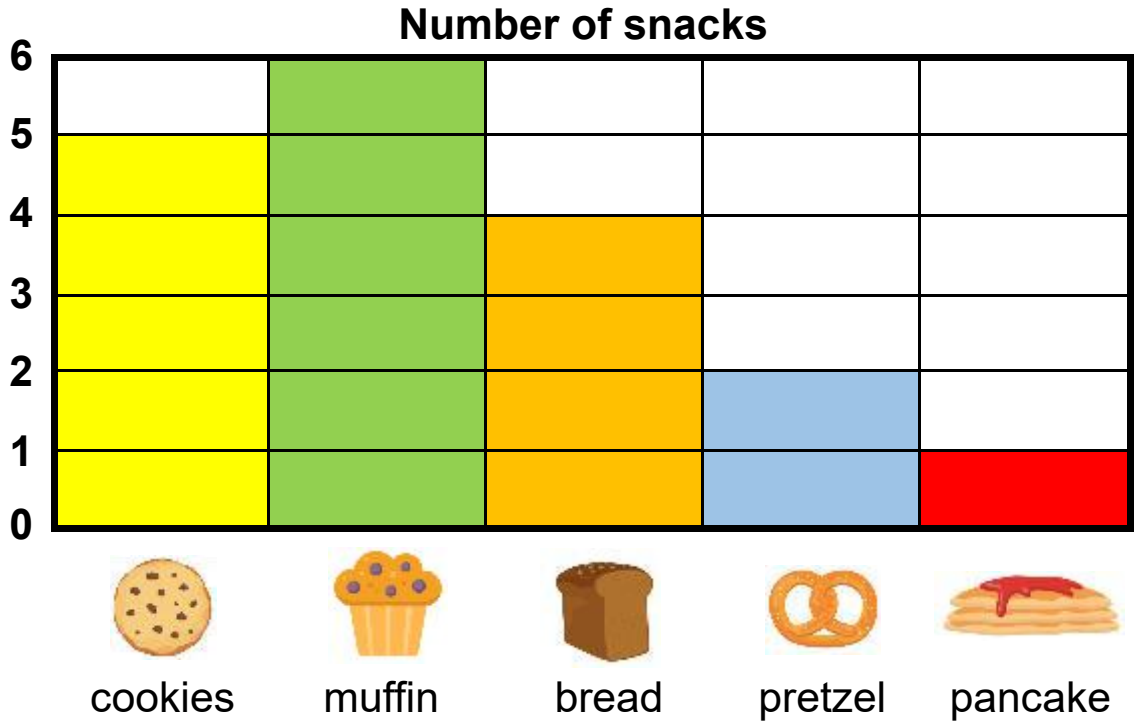

1. How many pretzels are there? 2
2. How many bread loaves are there? 4
3. How many cookies are there? 5
4. Which snack has the least in number? pancake
5. Which snack has the greatest in number? muffin

© www.k5learning.com