Donation boxes bar graph

Data and Graphing Worksheet

Sam, Lily, Tom and Mae collected boxes for the donation drive.

Create a bar graph and answer the questions.

Name	Number of boxes
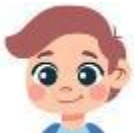 Sam	5
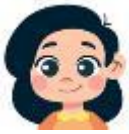 Lily	4
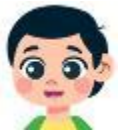 Tom	8
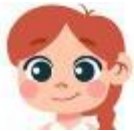 Mae	6

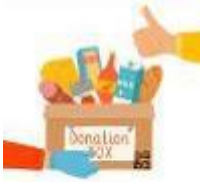

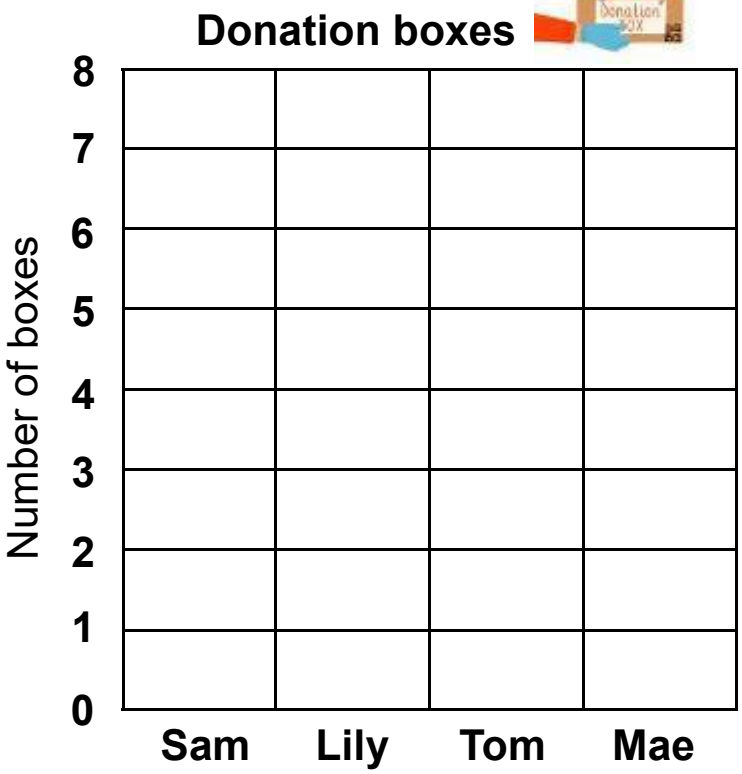

1. Who collected the fewest boxes? _____

2. Who collected the most boxes? _____

3. How many more boxes did Mae collect than Sam? _____

4. How many more boxes did Tom collect than Lily? _____

5. Who collected more boxes, Mae or Lily? _____

© www.k5learning.com

Answers

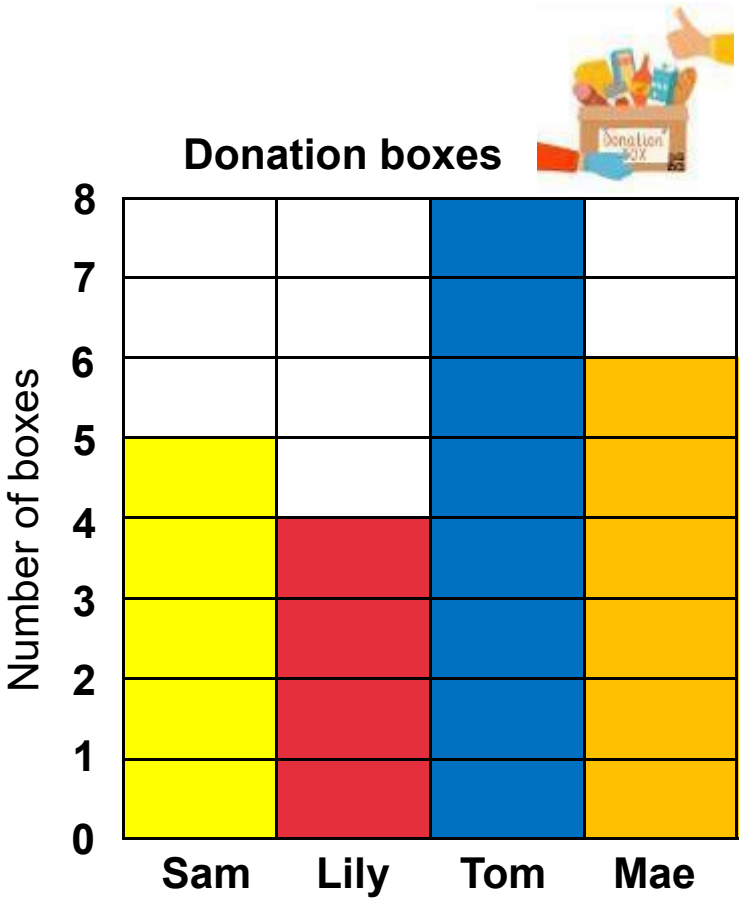

Name	Number of boxes
Sam	5
Lily	4
Tom	8
Mae	6

Who collected the fewest boxes?	Lily
Who collected the most boxes?	Tom
How many more boxes did Mae collect than Sam?	1
How many more boxes did Tom collect than Lily?	4
Who collected more boxes, Mae or Lily?	Mae

© www.k5learning.com