Drawing tally marks

Data and Graphing Worksheet

Draw tally marks for each number.

	=	18
	=	22
	=	15
	=	11
	=	25

© www.k5learning.com

Answers

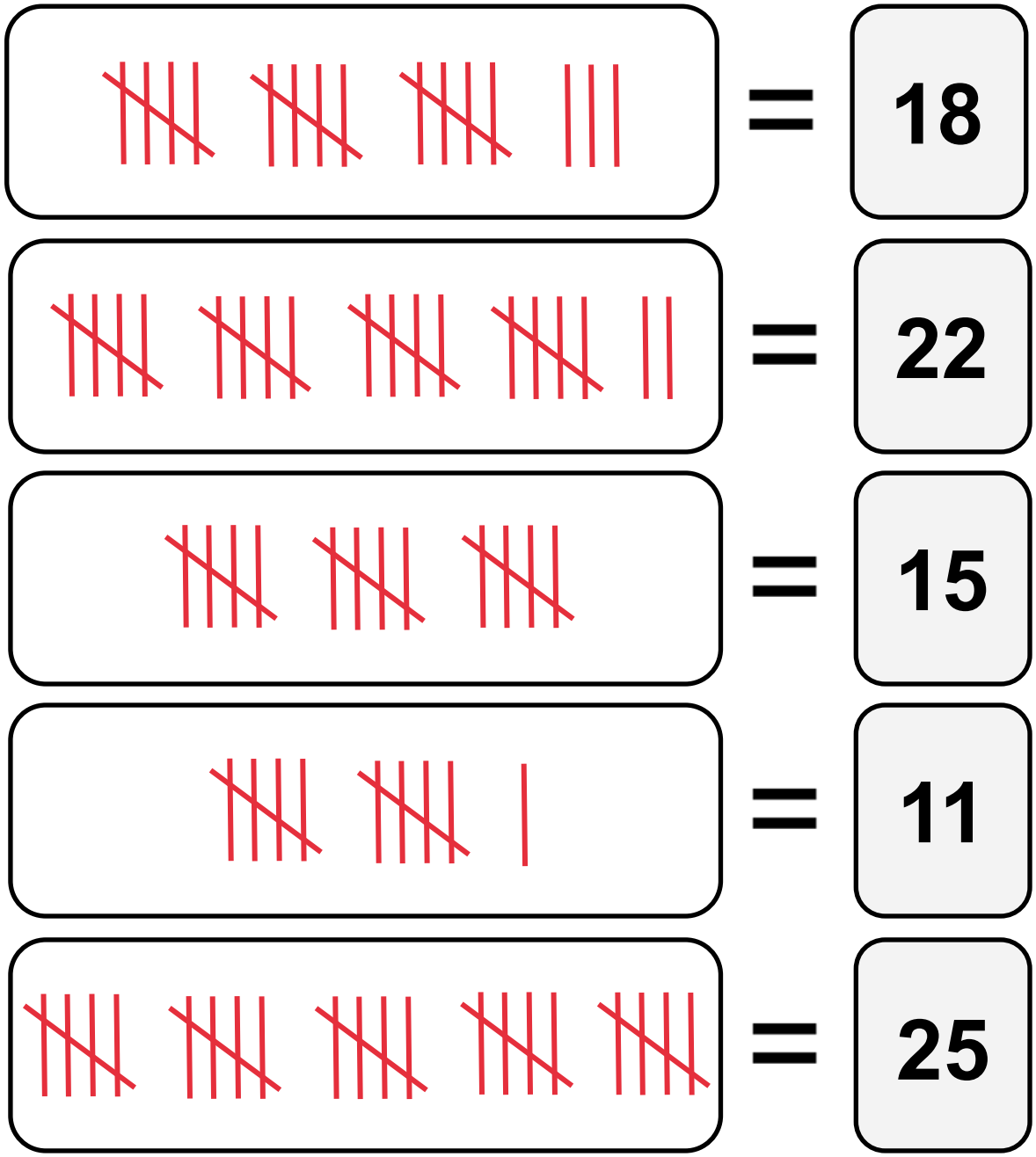

© www.k5learning.com