Count and compare

Grade 1 Counting Worksheet

Before counting:

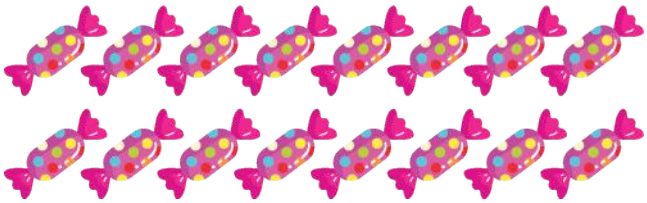

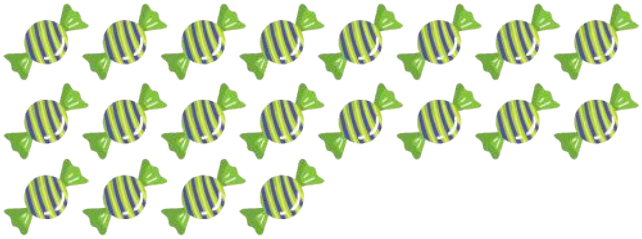

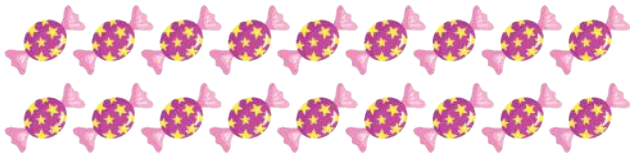

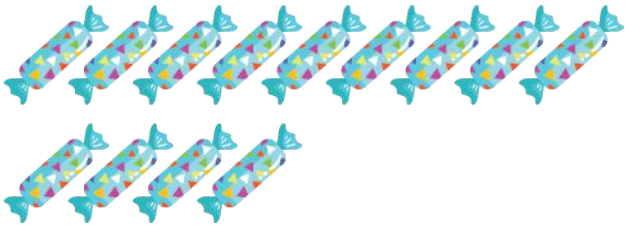

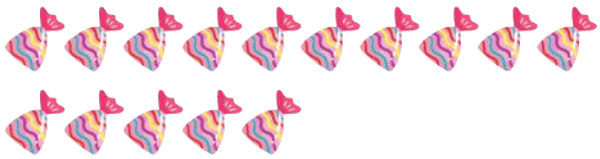

Circle the group you think has the most items.
Then count.

Did you circle the correct group? Yes / No
Now cross out the group with the least items.

© www.k5learning.com

Answers

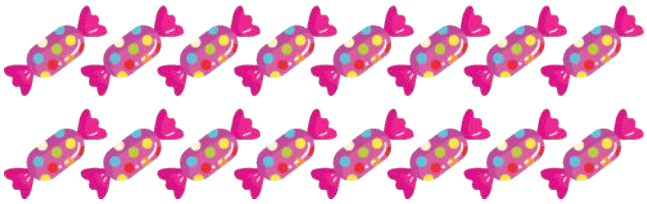

16

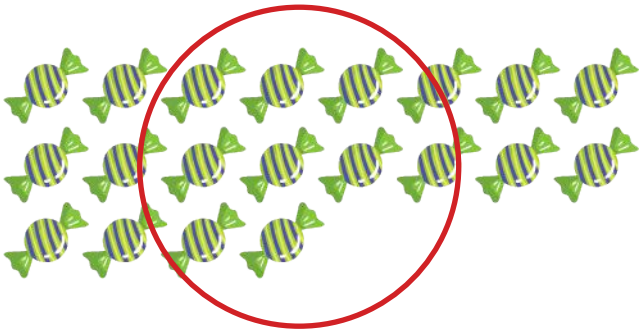

20

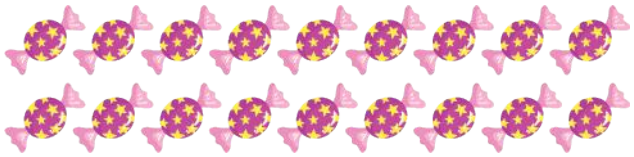

18

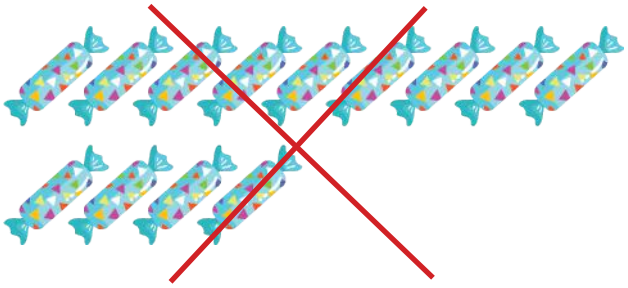

13

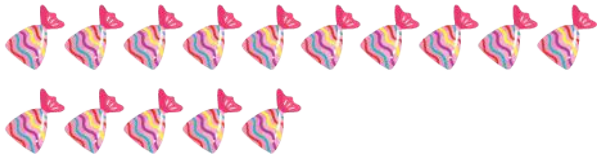

15

© www.k5learning.com