# Rotating shapes

Grade 1 Geometry Worksheet

Draw 3 more triangles by rotating the first triangle.

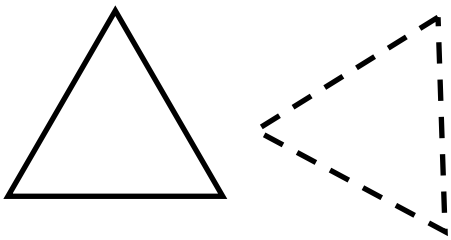

Draw 3 more squares by rotating the first square.

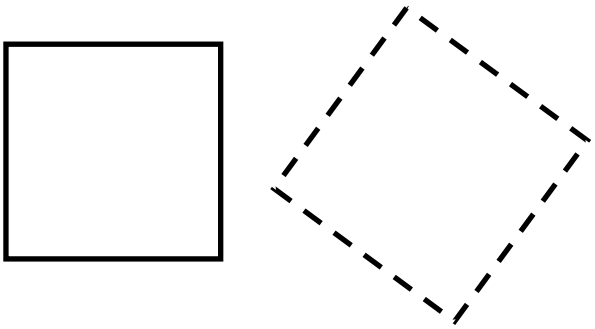

Draw 3 more ovals by rotating the first oval.

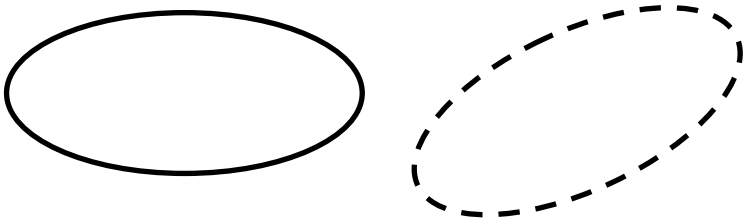

What happens if you rotate a shape all the way around?

_____

_____


© www.k5learning.com

## Answers

Draw 3 more triangles by rotating the first triangle.

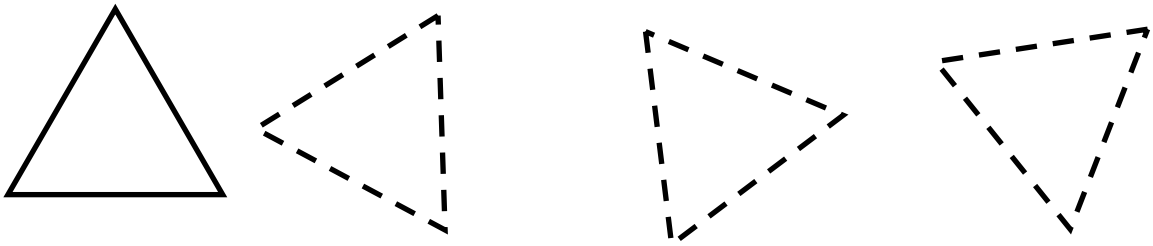

Draw 3 more squares by rotating the first square.

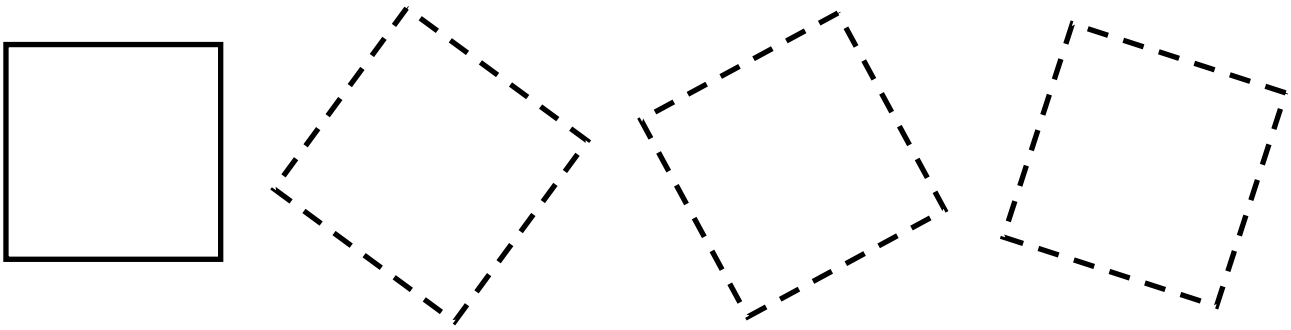

Draw 3 more ovals by rotating the first oval.

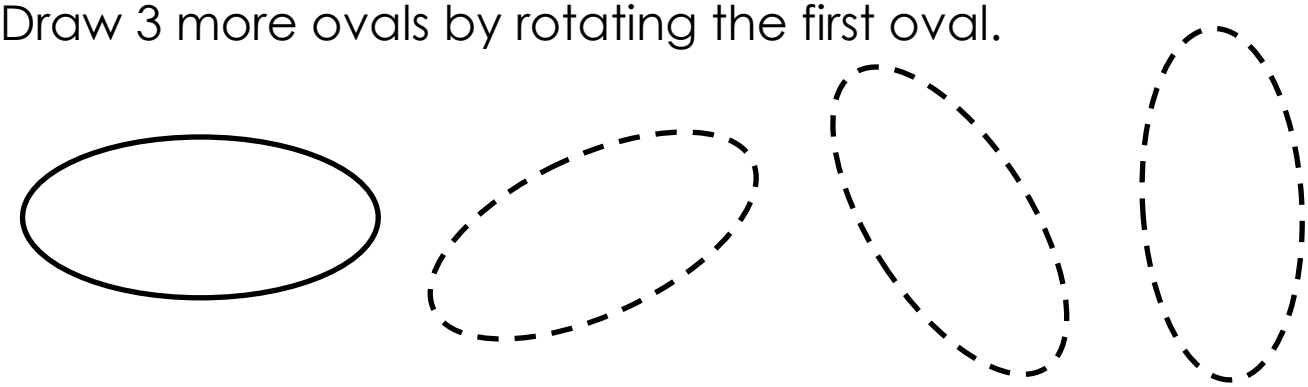

What happens if you rotate a shape all the way around?

It looks the same as before it was rotated.


© www.k5learning.com