Ten frames counting

Grade 1 Counting Worksheet

Draw the counters for each frame.

1.

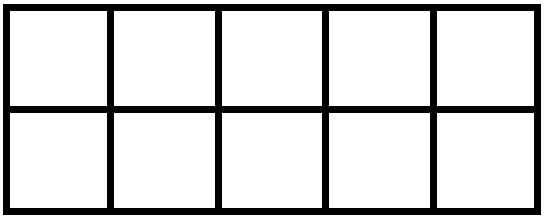

2 counters

2.

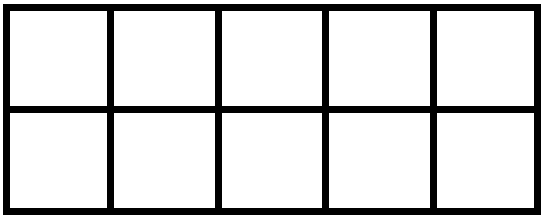

7 counters

3.

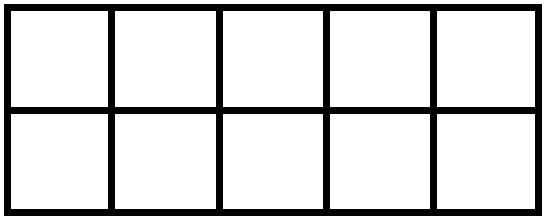

4 counters

4.

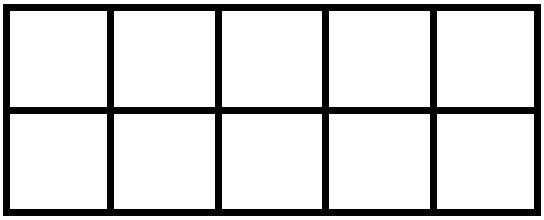

6 counters

5.

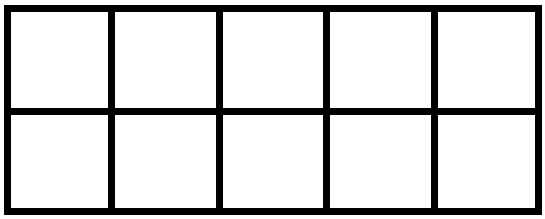

10 counters

6.

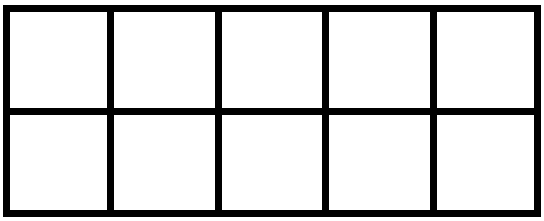

3 counters

7.

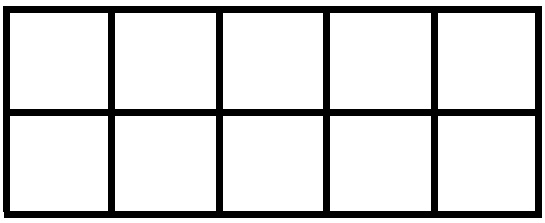

1 counter

8.

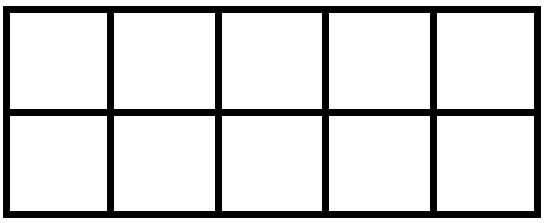

9 counters

© www.k5learning.com

Ten frames counting

Grade 1 Counting Worksheet

Answers:

1.

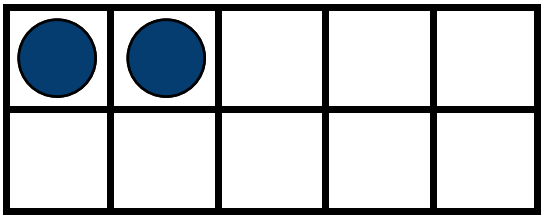

2 counters

2.

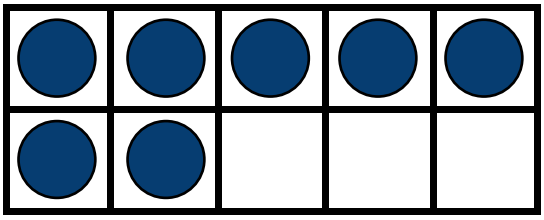

7 counters

3.

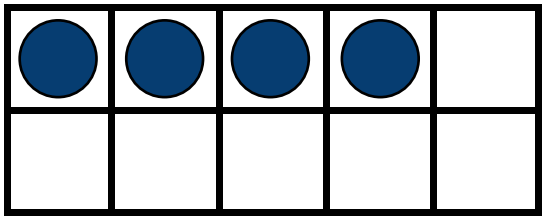

4 counters

4.

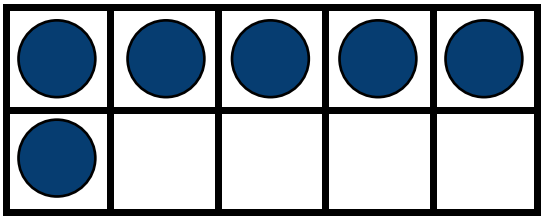

6 counters

5.

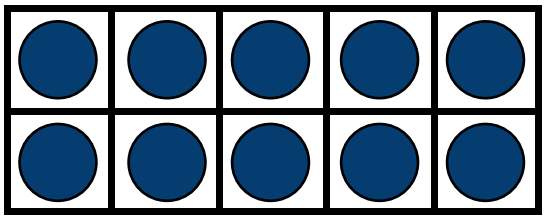

10 counters

6.

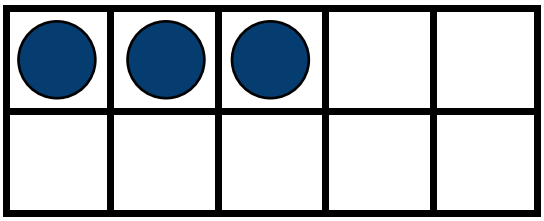

3 counters

7.

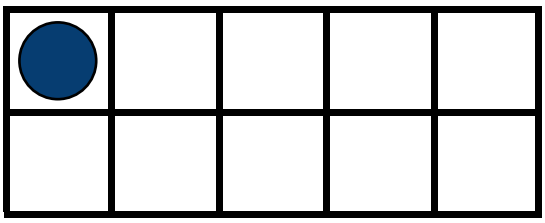

1 counter

8.

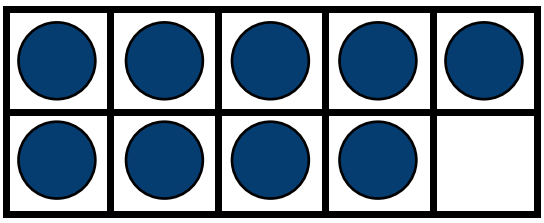

9 counters

© www.k5learning.com