Elapsed time - half hours

Grade 2 Time Worksheet

Draw the clock hands to show the time it will be.

1.

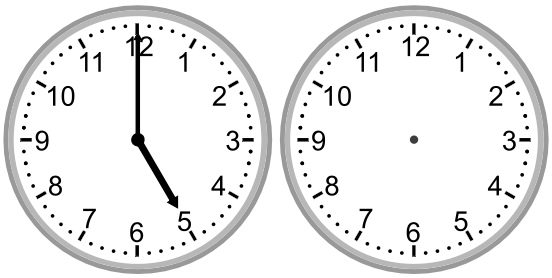

What time will it be in 2 hours 30 minutes?

2.

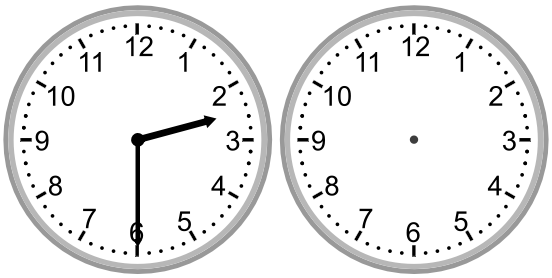

What time will it be in 1 hour 30 minutes?

3.

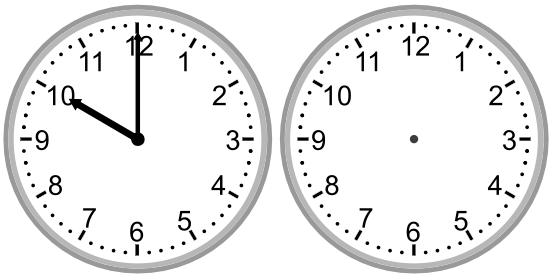

What time will it be in 2 hours?

4.

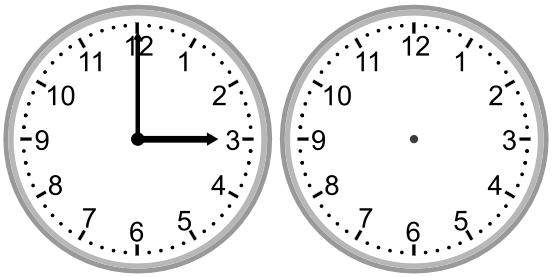

What time will it be in 3 hours?

5.

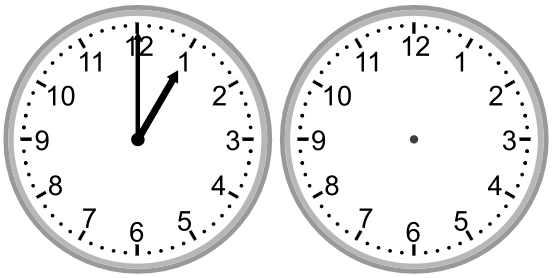

What time will it be in 3 hours 30 minutes?

6.

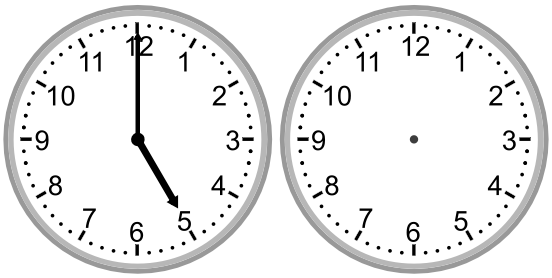

What time will it be in 1 hour 30 minutes?

© www.k5learning.com

Elapsed time - half hours

Grade 2 Time Worksheet

Answers:

1.

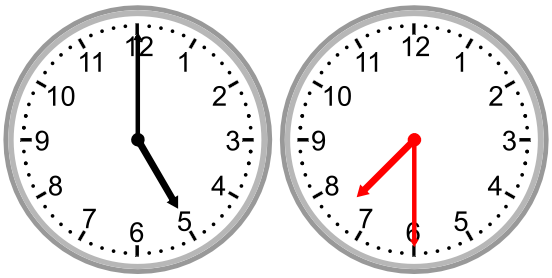

What time will it be in 2 hours 30 minutes?

2.

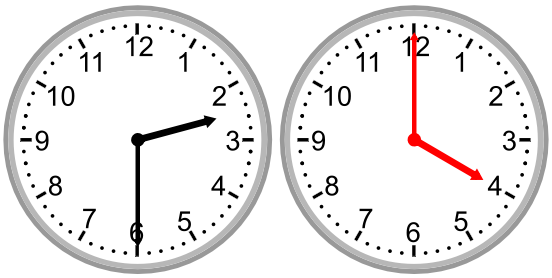

What time will it be in 1 hour 30 minutes?

3.

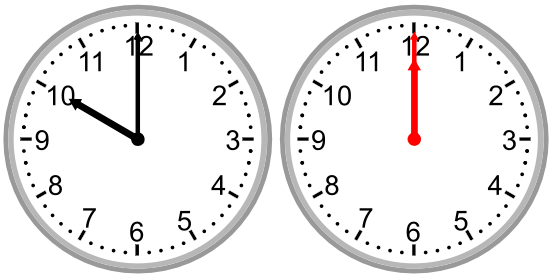

What time will it be in 2 hours?

4.

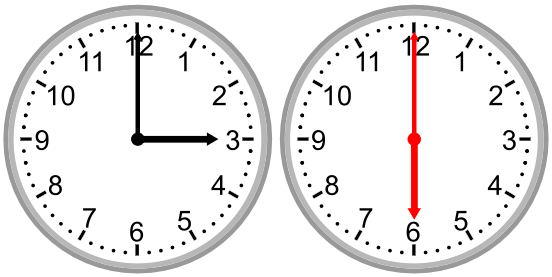

What time will it be in 3 hours?

5.

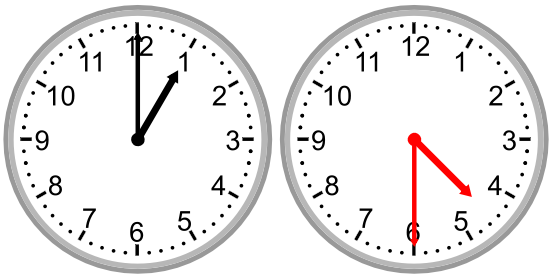

What time will it be in 3 hours 30 minutes?

6.

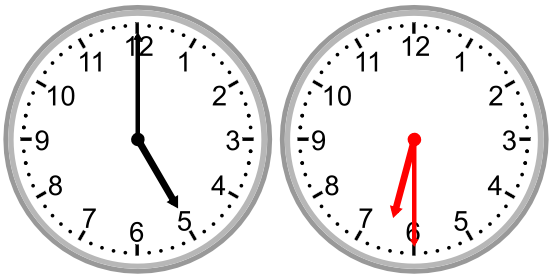

What time will it be in 1 hour 30 minutes?

© www.k5learning.com