Identify fractions

Grade 2 Fractions Worksheet

Color the shapes according to the fractions below each shape.

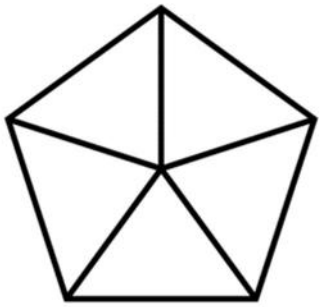 $\frac{1}{5}$	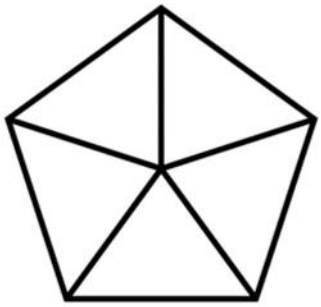 $\frac{4}{5}$	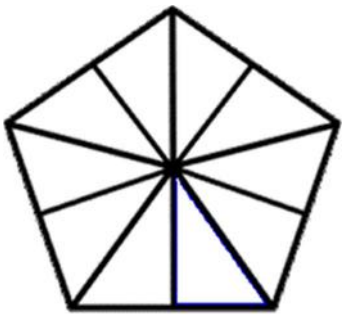 $\frac{2}{5}$
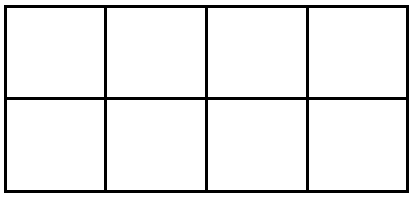 $\frac{3}{8}$	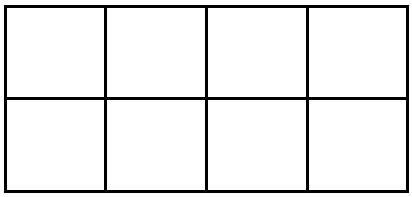 $\frac{6}{8}$	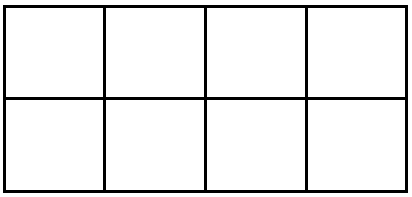 $\frac{1}{4}$
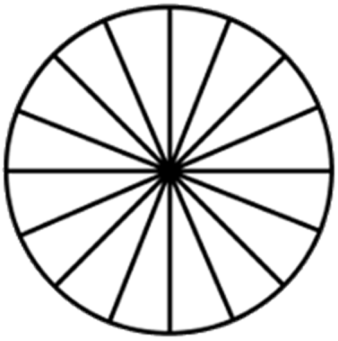 $\frac{5}{16}$	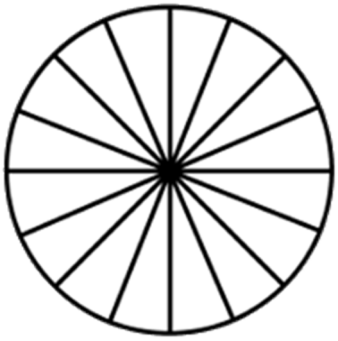 $\frac{9}{16}$	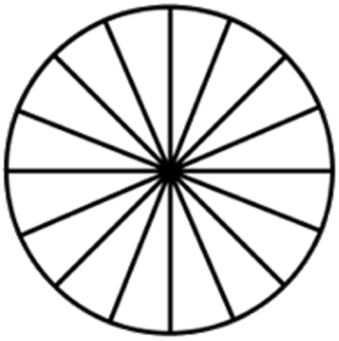 $\frac{3}{4}$

© www.k5learning.com

Answers

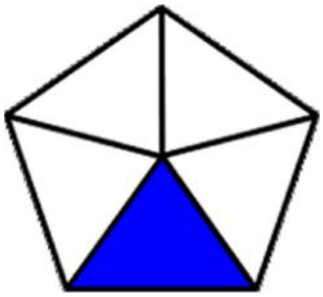 $\frac{1}{5}$	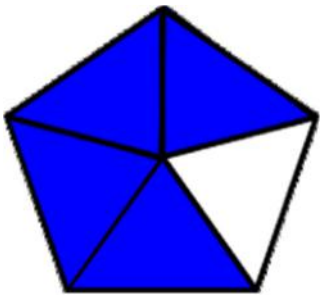 $\frac{4}{5}$	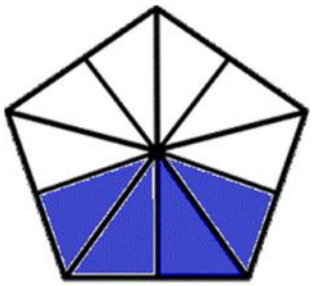 $\frac{2}{5}$
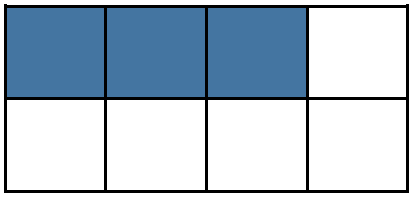 $\frac{3}{8}$	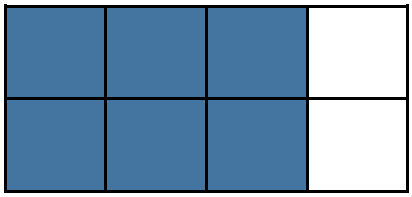 $\frac{6}{8}$	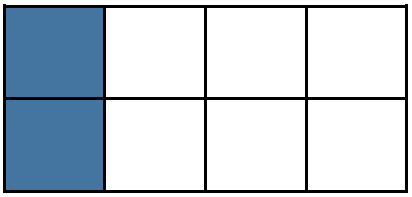 $\frac{1}{4}$
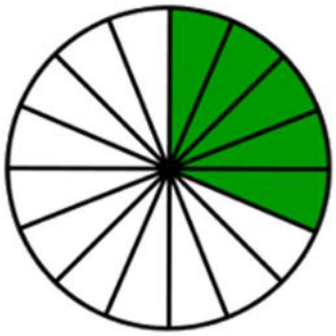 $\frac{5}{16}$	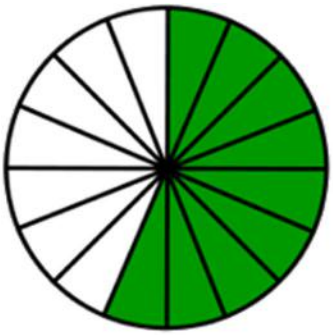 $\frac{9}{16}$	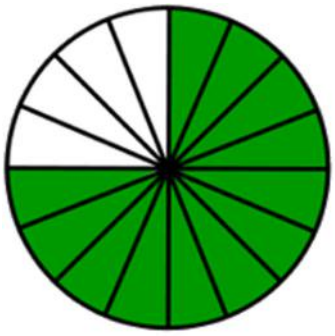 $\frac{3}{4}$

© www.k5learning.com