Identify fractions

Grade 2 Fractions Worksheet

Color the shapes according to the fractions below each shape.

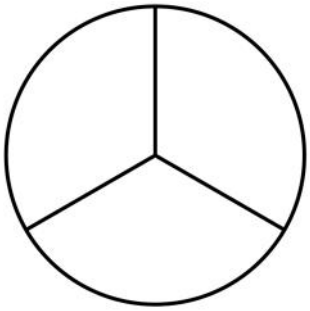 $\frac{1}{3}$	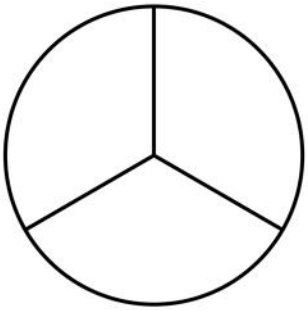 $\frac{2}{3}$	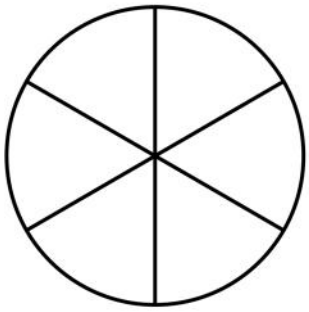 $\frac{2}{3}$
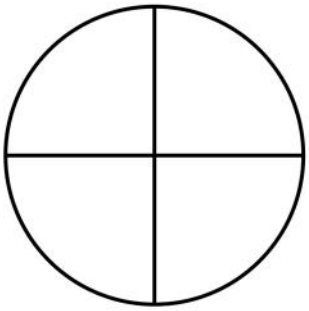 $\frac{3}{4}$	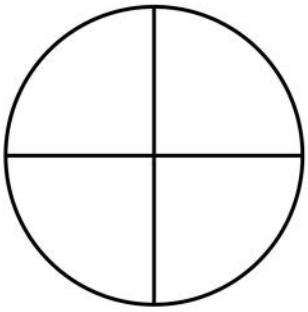 $\frac{1}{4}$	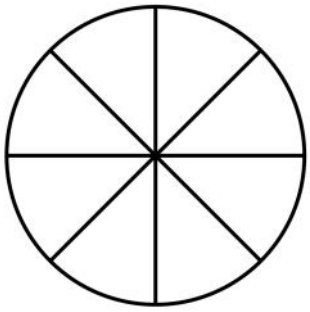 $\frac{1}{4}$
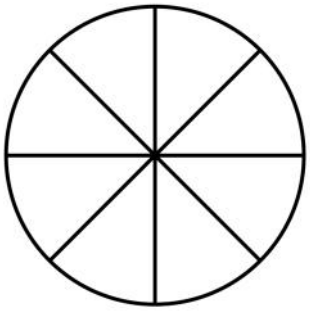 $\frac{1}{8}$	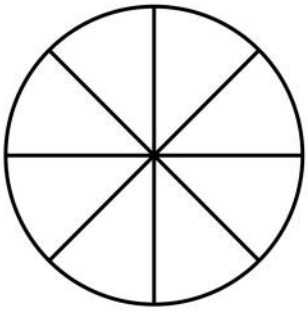 $\frac{3}{8}$	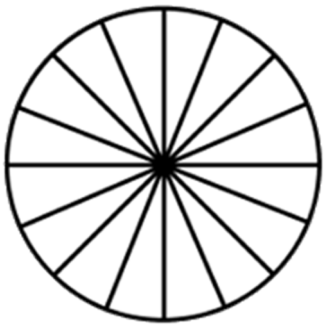 $\frac{5}{8}$

© www.k5learning.com

Answers

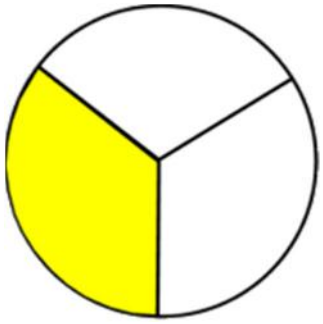 $\frac{1}{3}$	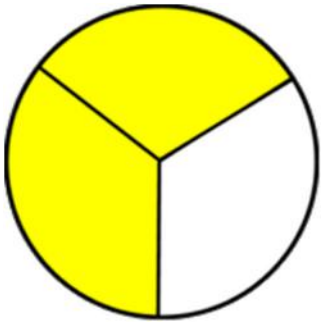 $\frac{2}{3}$	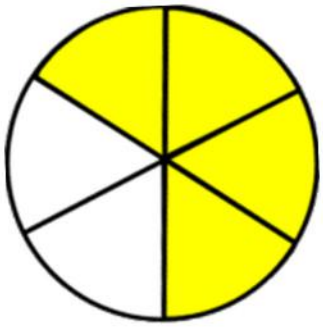 $\frac{2}{3}$
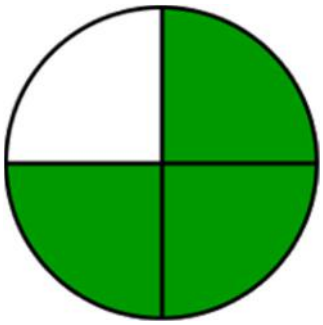 $\frac{3}{4}$	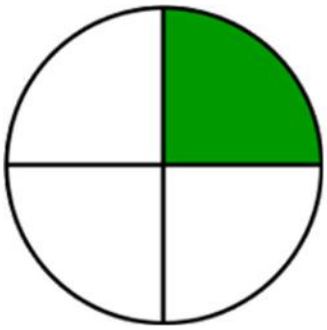 $\frac{1}{4}$	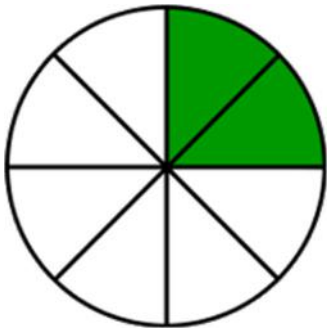 $\frac{1}{4}$
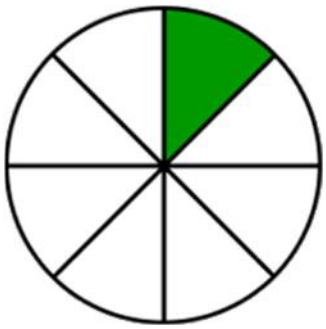 $\frac{1}{8}$	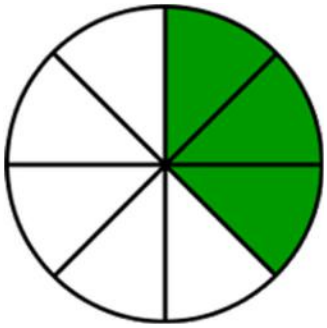 $\frac{3}{8}$	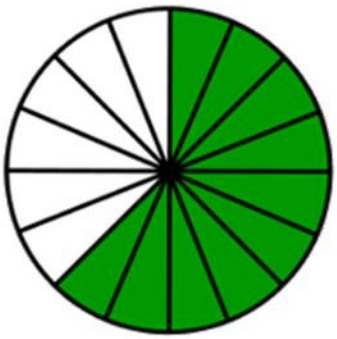 $\frac{5}{8}$

© www.k5learning.com