Parts of a set

Grade 2 Fractions Worksheet

Write the fractions.

What fraction of the circles are blue? 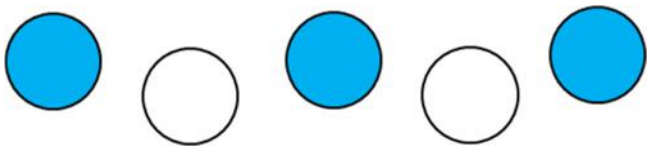	
What fraction of the stars are yellow? 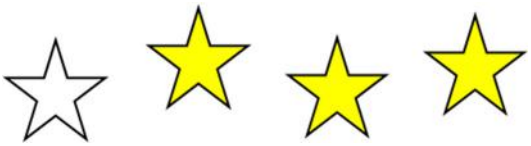	
What fraction of the trees are green? 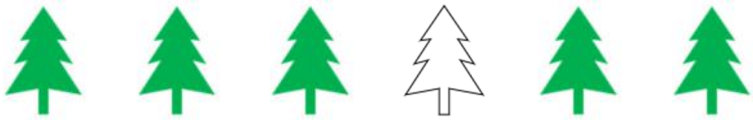	
What fraction of the flowers are white? 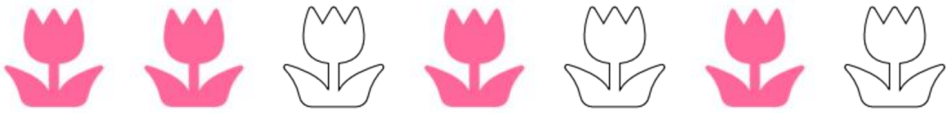	
What fraction of the houses are blue? 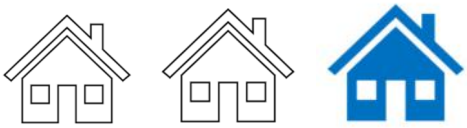	
What fraction of the ducks are white? 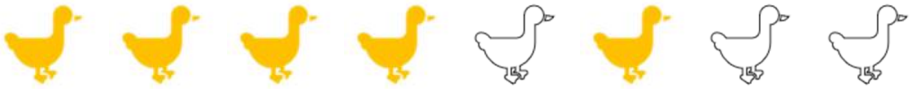	

© www.k5learning.com

Answers

What fraction of the circles are blue? 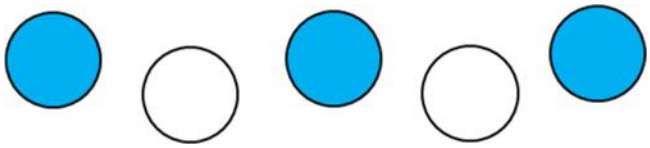	$\frac{3}{5}$
What fraction of the stars are yellow? 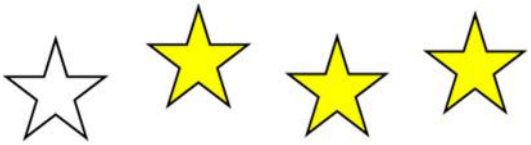	$\frac{3}{4}$
What fraction of the trees are green? 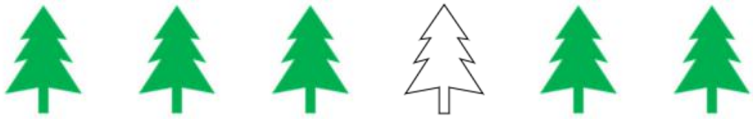	$\frac{5}{6}$
What fraction of the flowers are white? 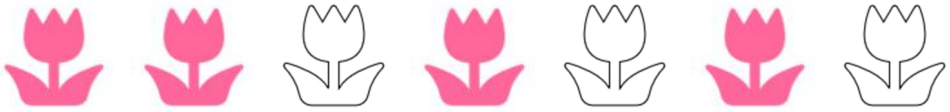	$\frac{3}{7}$
What fraction of the houses are blue? 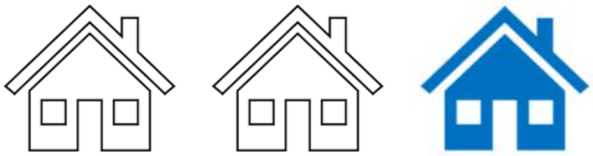	$\frac{1}{3}$
What fraction of the ducks are white? 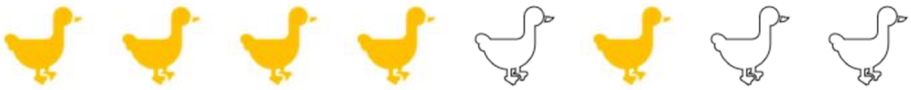	$\frac{5}{8}$

© www.k5learning.com