Writing fractions from numerators and denominators

Grade 2 Fractions Worksheet

Write the fractions in the first column.

Fraction		Numerator	Denominator
		1	2
		2	3
		3	4
		4	5
		7	8
		5	9
		9	12

Answers

Fraction		Numerator	Denominator
$\frac{1}{2}$	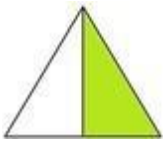	1	2
$\frac{2}{3}$	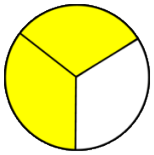	2	3
$\frac{3}{4}$	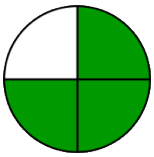	3	4
$\frac{4}{5}$	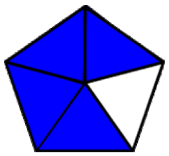	4	5
$\frac{7}{8}$	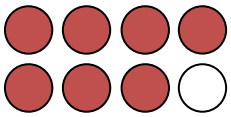	7	8
$\frac{5}{9}$	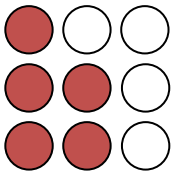	5	9
$\frac{9}{12}$	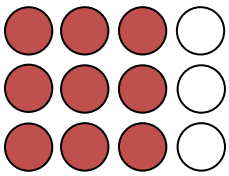	9	12