Writing fractions from numerators and denominators

Grade 2 Fractions Worksheet

Write the fractions in the first column.

Fraction		Numerator	Denominator
		2	5
		1	4
		4	6
		3	8
		2	10
		2	3
		10	16

© www.k5learning.com

Answers

Fraction		Numerator	Denominator
$\frac{2}{5}$		2	5
$\frac{1}{4}$		1	4
$\frac{4}{6}$		4	6
$\frac{3}{8}$		3	8
$\frac{2}{10}$		2	10
$\frac{2}{3}$		2	3
$\frac{10}{16}$		10	16