Faces, Edges and Vertices of 3-D Shapes

Grade 2 Geometry Worksheet

Fill in the following table.

Shape	Name	Number of Faces	Number of Edges	Number of Vertices
	Triangular Pyramid			
	Square Pyramid			
	Cube			
	Cuboid			
	Triangular Prism			
	Pentagonal Prism			
	Hexagonal Prism			

© www.k5learning.com

Answers

Shape	Name	Number of Faces	Number of Edges	Number of Vertices
	Triangular Pyramid	4	6	4
	Square Pyramid	5	8	5
	Cube	6	12	8
	Cuboid	6	12	8
	Triangular Prism	5	9	6
	Pentagonal Prism	7	15	10
	Hexagonal Prism	8	18	12