Comparing faces, edges and vertices of 3-D shapes

Grade 2 Geometry Worksheet

Circle the shape with **more faces**.

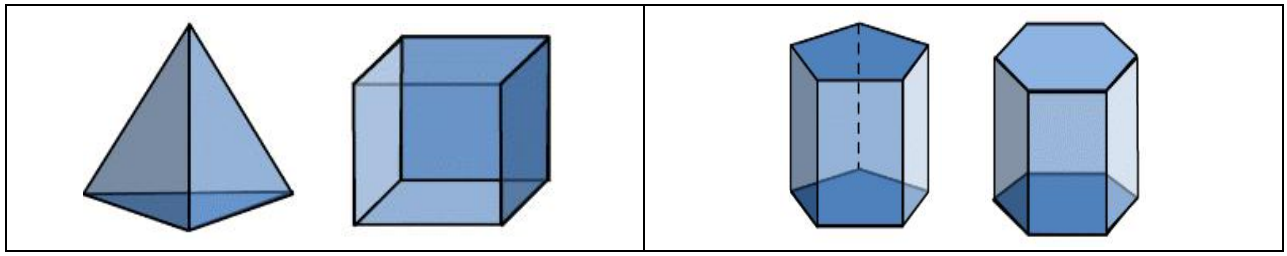

Circle the shape with **more edges**.

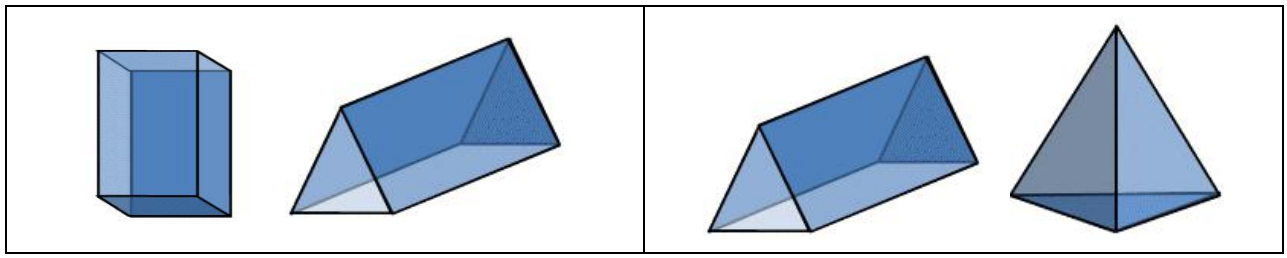

Circle the shape with **fewer vertices**.

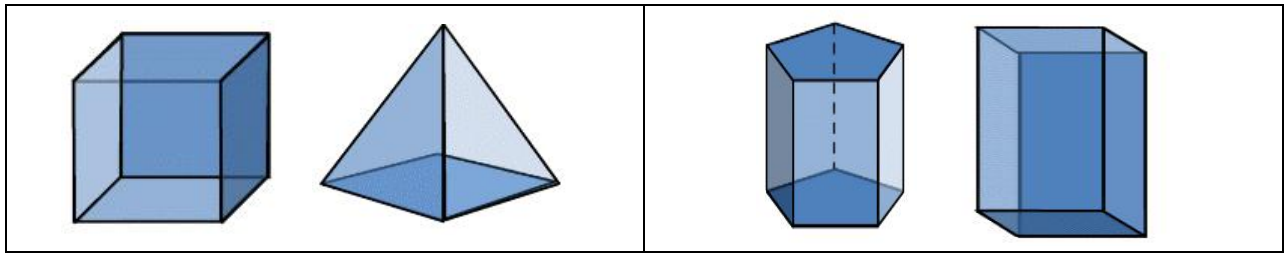

Circle the shape with **fewer edges**.

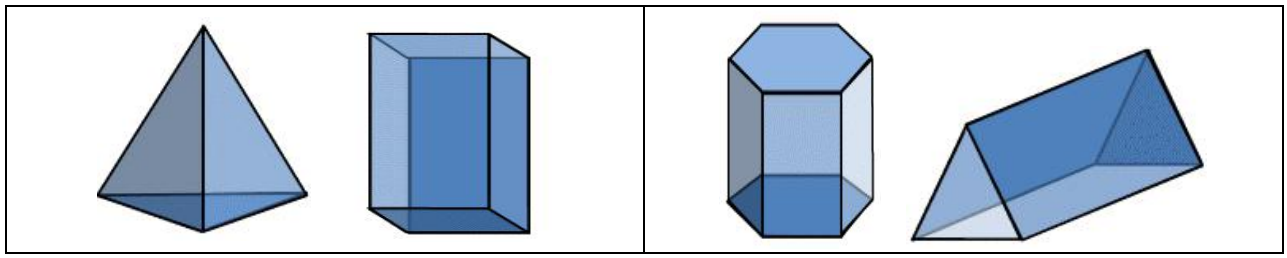

Answers

Circle the shape with **more faces**.

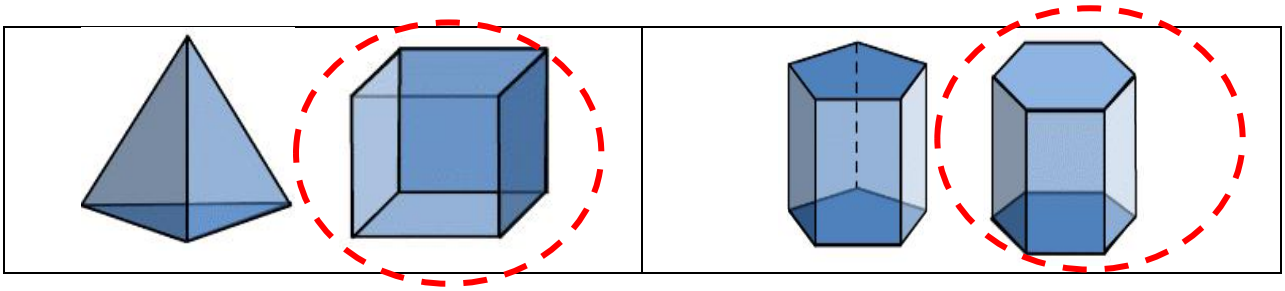

Circle the shape with **more edges**.

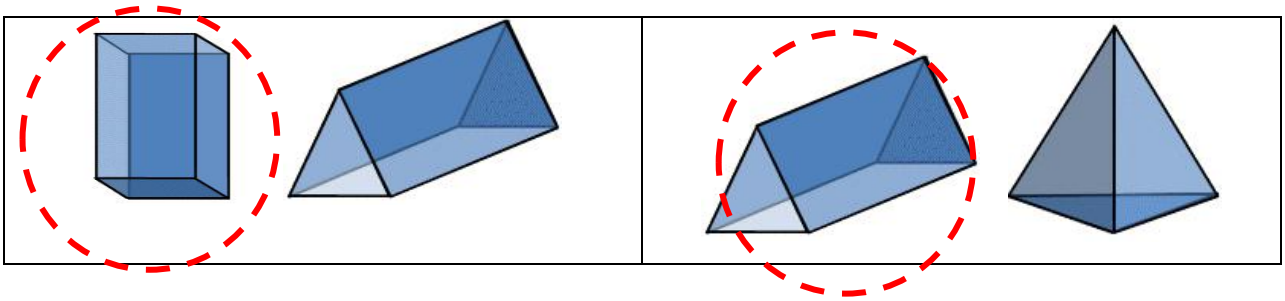

Circle the shape with **fewer vertices**.

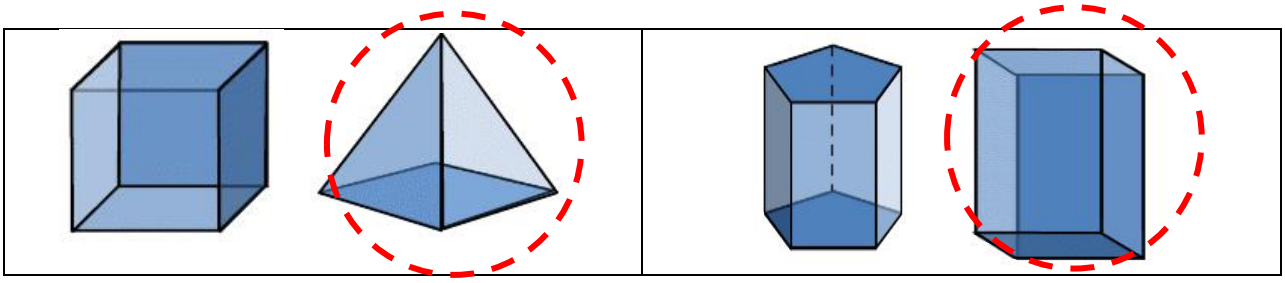

Circle the shape with **fewer edges**.

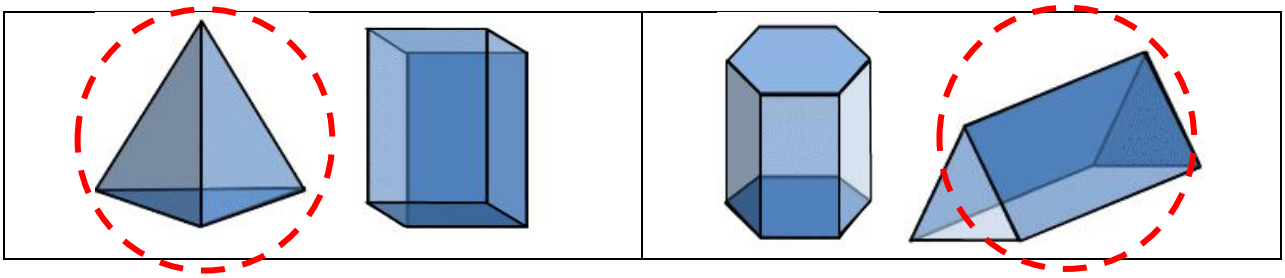