Using a benchmark to estimate lengths (centimeters)

Grade 2 Measurement Worksheet

Use pennies (real ones or the cutouts below) as a benchmark to measure the following objects. **Each penny is about 2 cm wide**. Use the pennies to estimate the measurements of these objects.

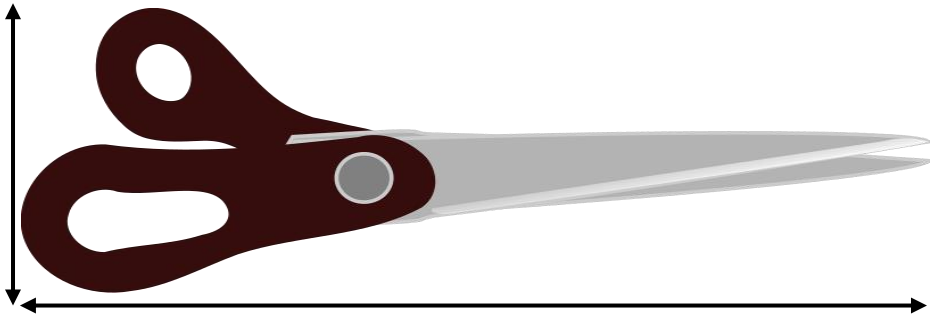

Width:

_____ pennies

Length of this pair of scissors: _____ cm

Width of this pair of scissors: _____ cm

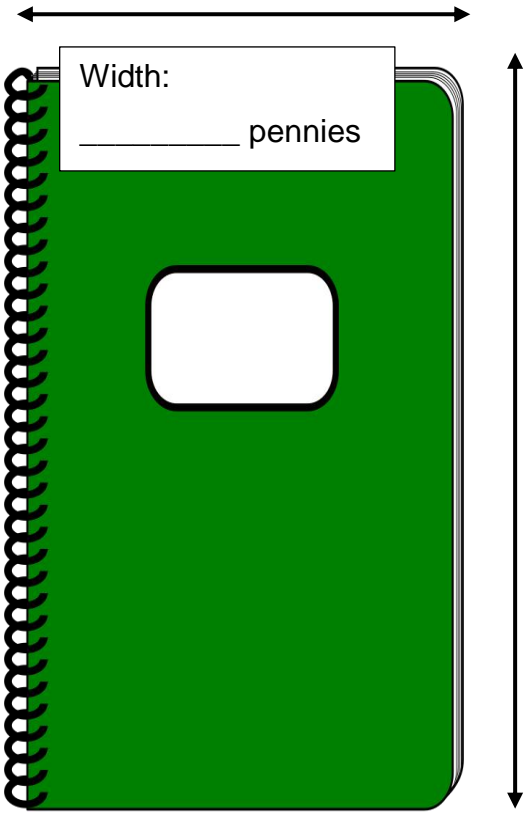

Length:

_____ pennies

Width:

_____ pennies

Length:

_____ pennies

Length of this notebook:

_____ cm

Width of this notebook:

_____ cm

© www.k5learning.com

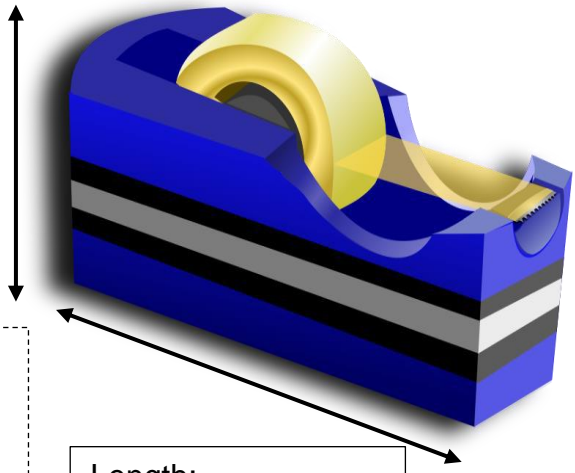

Height:

_____ pennies

Length of this tape dispenser:

_____ cm

Height of this tape dispenser:

_____ cm

Length:

_____ pennies

Width:

_____ pennies

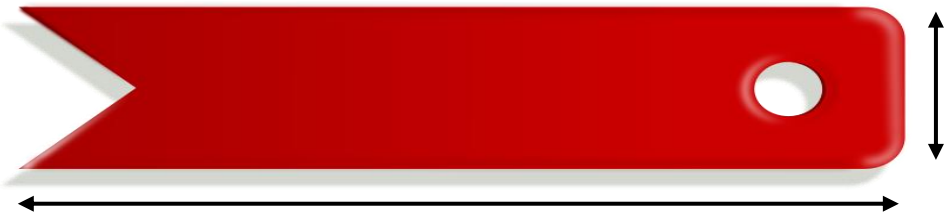

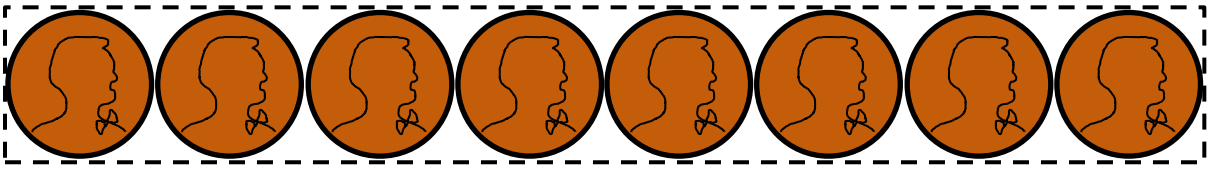

Length:

_____ pennies

Length of this book mark:

_____ cm

Width of this book mark:

_____ cm

Cut out the rows of pennies along the dotted line.

Answers

Pair of Scissors
Width: 2 pennies
Length: 6 pennies
Width: 4 cm
Length: 12 cm

Notebook
Width: 3 pennies
Length: 5 pennies
Width: 6 cm
Length: 10 cm

Tape Dispenser
Height: 2 pennies
Length: 3 pennies
Height: 4 cm
Length: 6 cm

Bookmark
Width: 1 pennies
Length: 6 pennies
Width: 2 cm
Length: 12 cm