# Using a benchmark to estimate lengths (centimeters)

*Grade 2 Measurement Worksheet*

Use the nail cutouts at the end of this worksheet as a benchmark to measure the following objects. **Each nail is about 1 1/2 cm wide**. Use the nails to estimate the measurements of these objects.

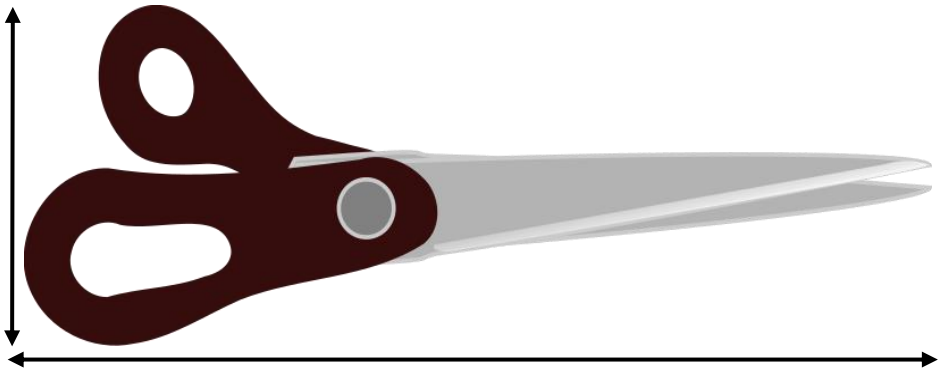

Width:

_____ nails

Length of this pair of scissors: _____ cm

Width of this pair of scissors: _____ cm

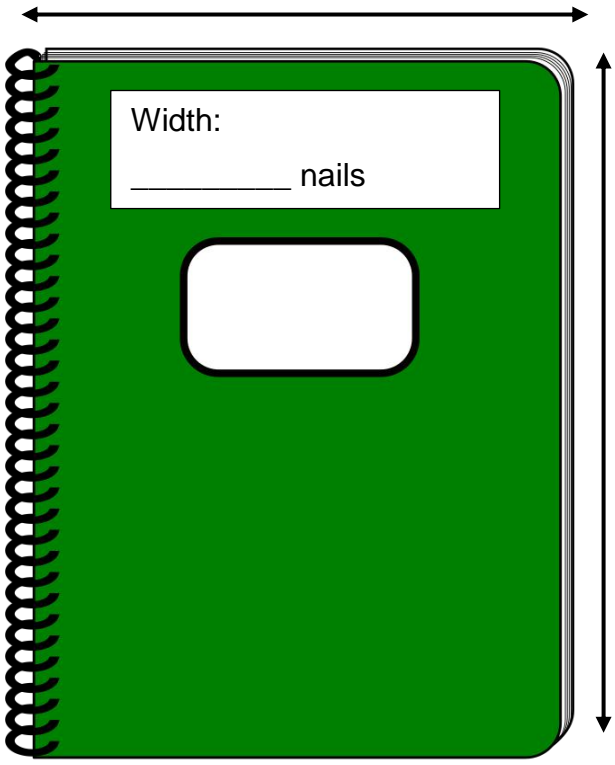

Length:

_____ nails

Width:

_____ nails

Length:

_____ nails

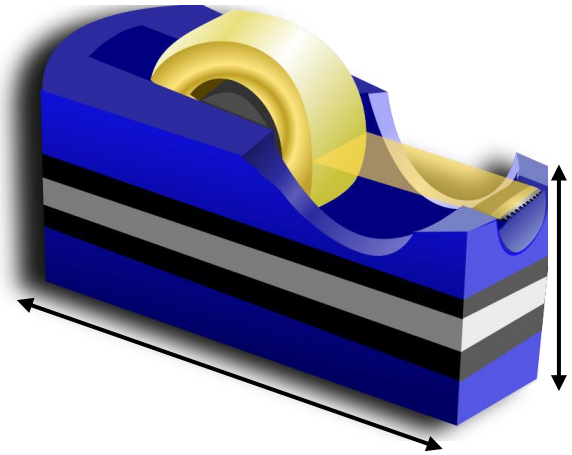

Length of this notebook:

_____ cm

Width of this notebook:

_____ cm

Height:

_____ nails

Length of this tape dispenser:

_____ cm

Height of this tape dispenser:

_____ cm

Length:

_____ nails

Width:

_____ nails

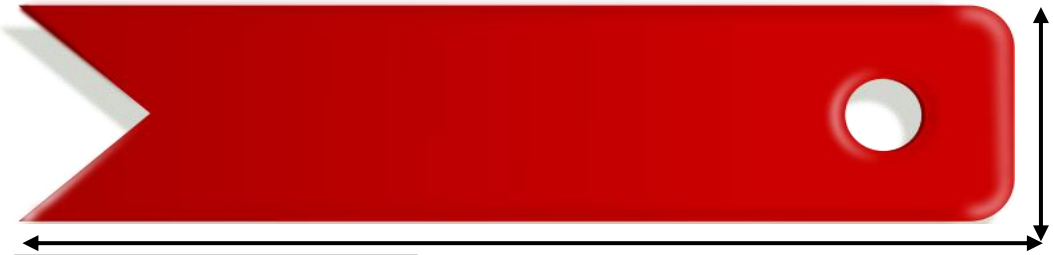

Length:

_____ nails

Length of this book mark: _____ cm

Width of this book mark: _____ cm

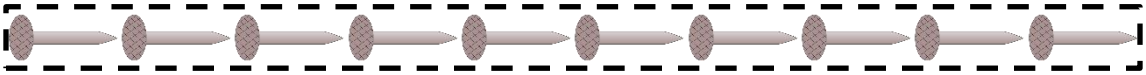

**Cut out the rows of nails along the dotted line.**

# Answers

**Pair of Scissors**
Width: 3 nails
Length: 8 nails
Width: 4.5 cm
Length: 12 cm

**Notebook**
Width: 5 nails
Length: 6 nails
Width: 7.5 cm
Length: 9 cm

**Tape Dispenser**
Height: 2 nails
Length: 4 nails
Height: 3 cm
Length: 6 cm

**Bookmark**
Width: 2 nails
Length: 9 nails
Width: 3 cm
Length: 13.5 cm