Subtraction sentences

Grade 2 Subtraction Worksheet

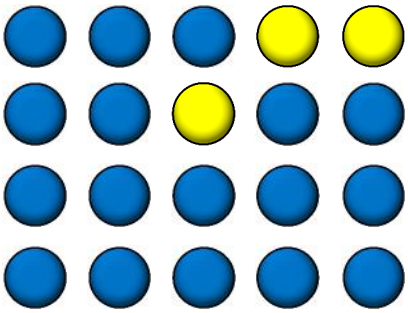

There are 20 balls. How many are blue? Circle the two equations that would help answer the question and write the answers.

20 - 3 = ____

20 + 3 = ____

____ + 3 = 20

3 - 20 = ____

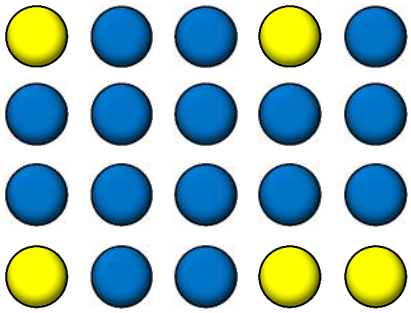

5 + ____ = 20

3 + ____ = 20

20 - 3 = ____

20 - 5 = ____

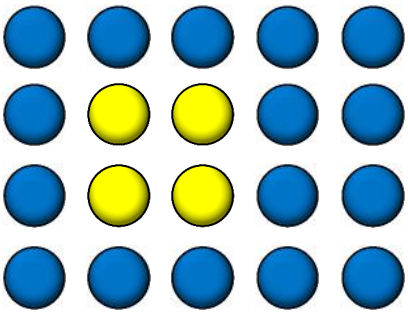

16 - 4 = ____

____ + 4 = 20

20 - 4 = ____

16 - 8 = ____

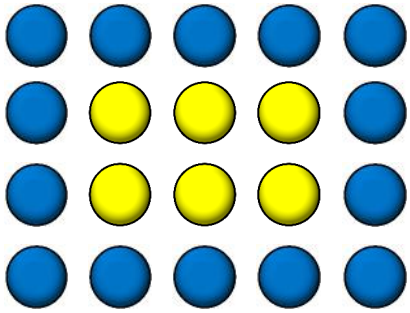

20 + 6 = ____

____ + 20 = 6

20 - 6 = ____

6 + ____ = 20

© www.k5learning.com

Answers

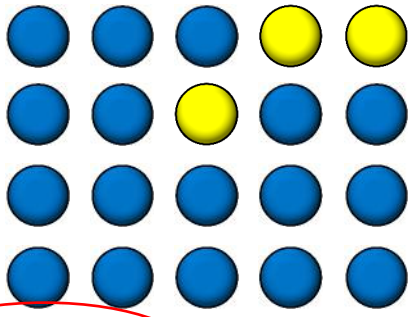

There are 20 balls. How many are blue? Circle the two equations that would help answer the question and write the answers.

20 - 3 = 17

20 + 3 = ____

17 + 3 = 20

3 - 20 = ____

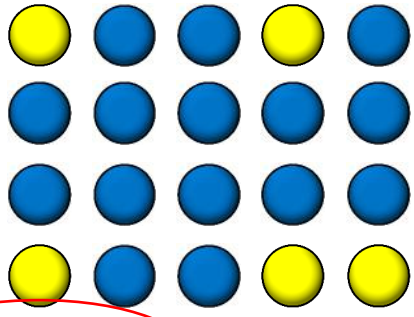

5 + 15 = 20

3 + ____ = 20

20 - 3 = ____

20 - 5 = 15

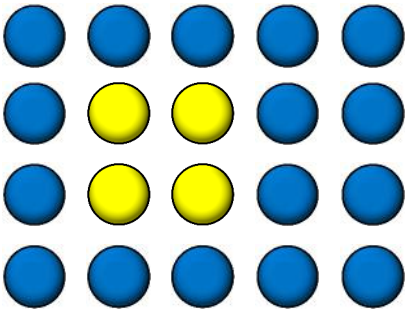

16 - 4 = ____

16 + 4 = 20

20 - 4 = 16

16 - 8 = ____

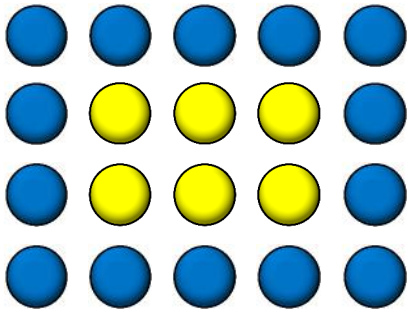

20 + 6 = ____

____ + 20 = 6

20 - 6 = 14

6 + 14 = 20

© www.k5learning.com