Telling time - half hours

Grade 2 Time Worksheet

Write the time below each clock.

1. 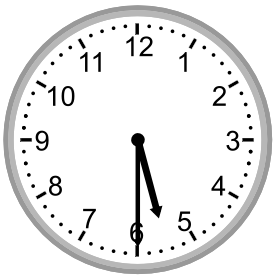

2. 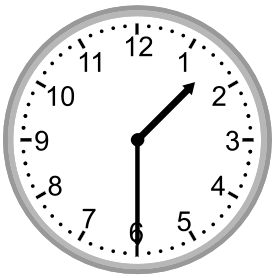

3. 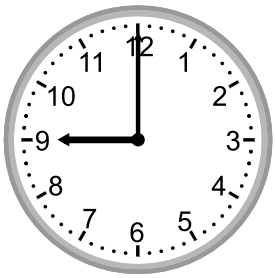

4. 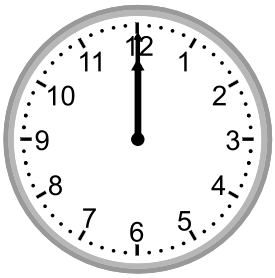

5. 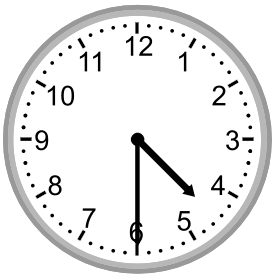

6. 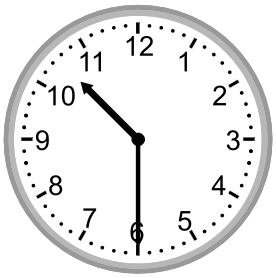

7. 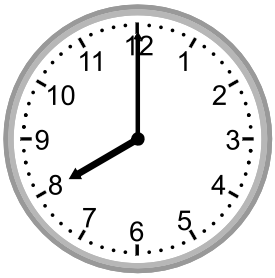

8. 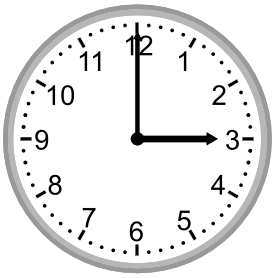

9. 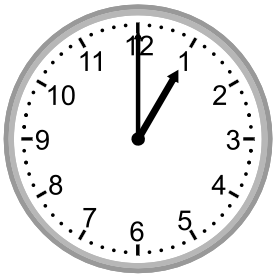

© www.k5learning.com

Telling time - half hours

Grade 2 Time Worksheet

Write the time below each clock.

1. 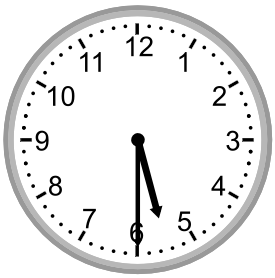

5:30

2. 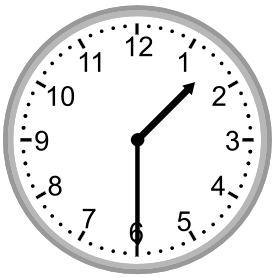

1:30

3. 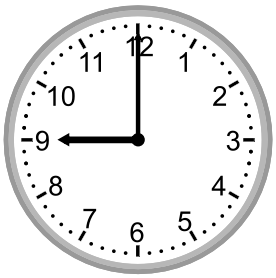

9:00

4. 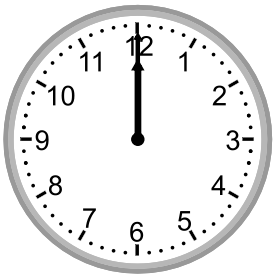

12:00

5. 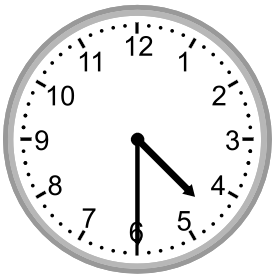

4:30

6. 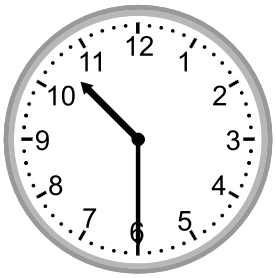

10:30

7. 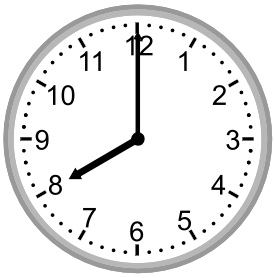

8:00

8. 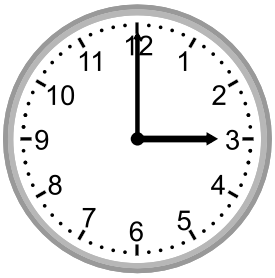

3:00

9. 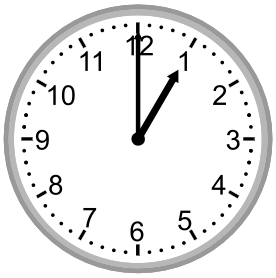

1:00

© www.k5learning.com