Telling time - half hours

Grade 2 Time Worksheet

Write the time below each clock.

1. 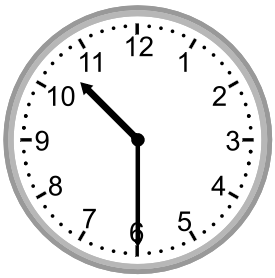

2. 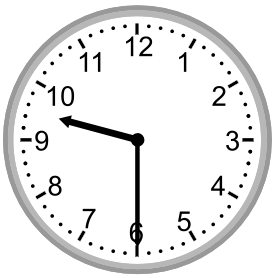

3. 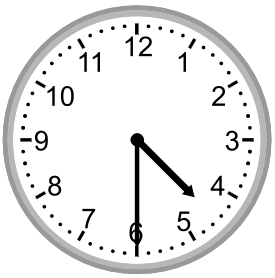

4. 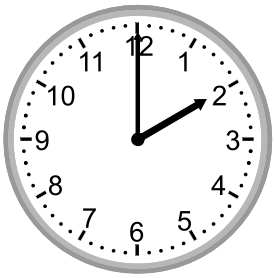

5. 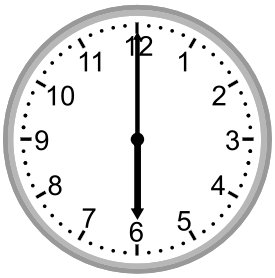

6. 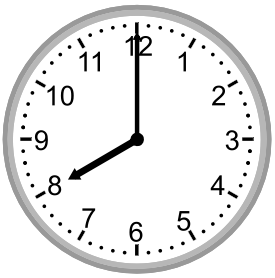

7. 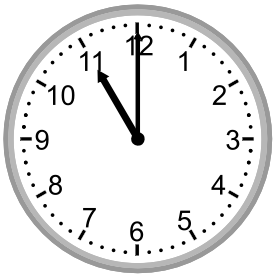

8. 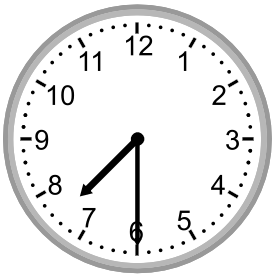

9. 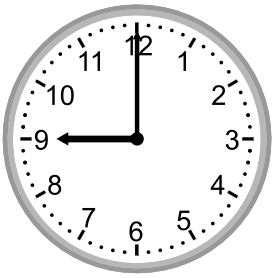

© www.k5learning.com

Telling time - half hours

Grade 2 Time Worksheet

Write the time below each clock.

1.

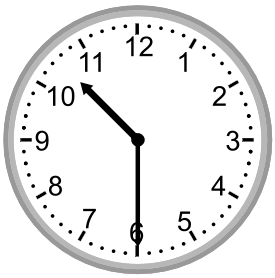

10:30

2.

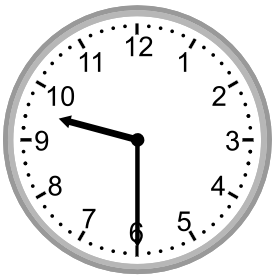

9:30

3.

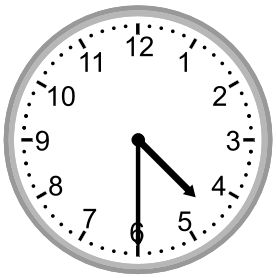

4:30

4.

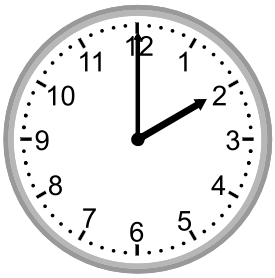

2:00

5.

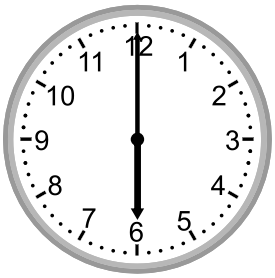

6:00

6.

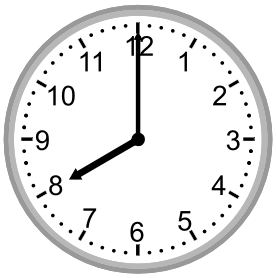

8:00

7.

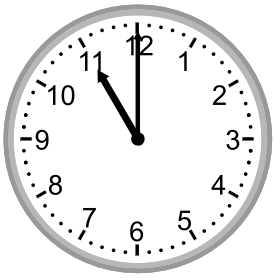

11:00

8.

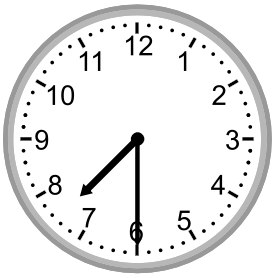

7:30

9.

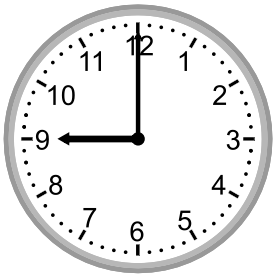

9:00

© www.k5learning.com