Telling time - quarter hours

Grade 2 Time Worksheet

Write the time below each clock.

1.

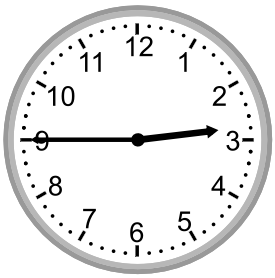

2.

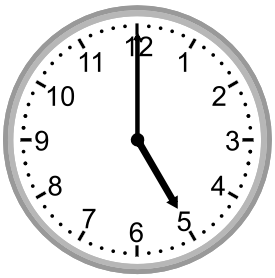

3.

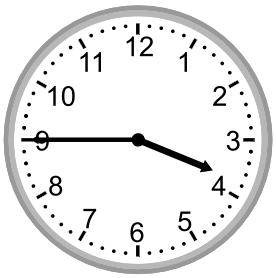

4.

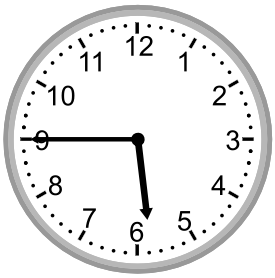

5.

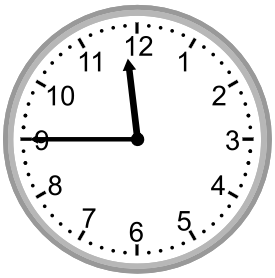

6.

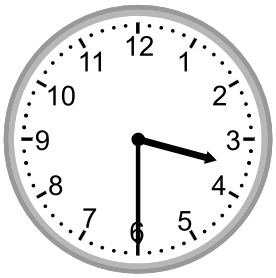

7.

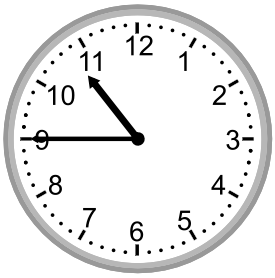

8.

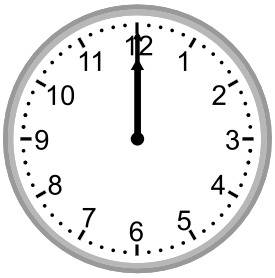

9.

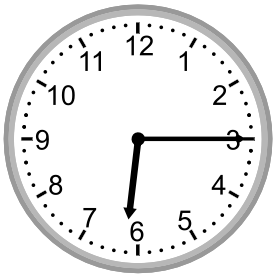

© www.k5learning.com

Telling time - quarter hours

Grade 2 Time Worksheet

Write the time below each clock.

1. 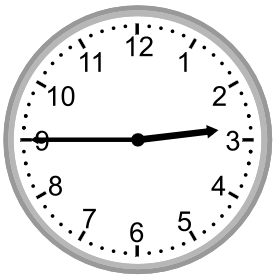

2:45

2. 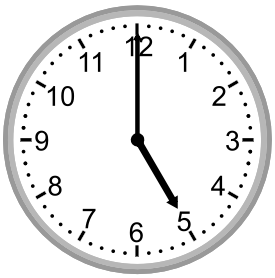

5:00

3. 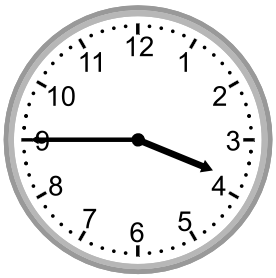

3:45

4. 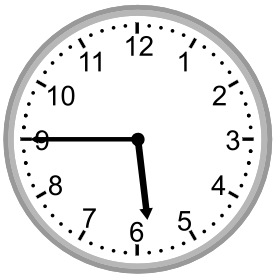

5:45

5. 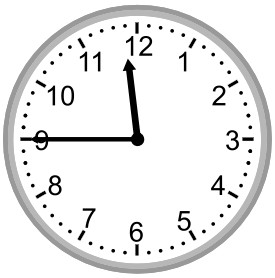

11:45

6. 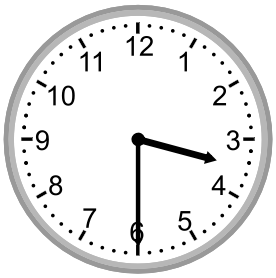

3:30

7. 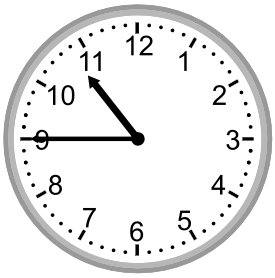

10:45

8. 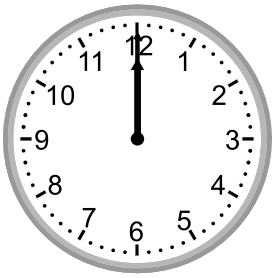

12:00

9. 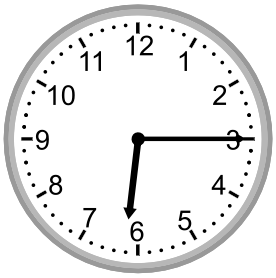

6:15

© www.k5learning.com