Telling time - quarter hours

Grade 2 Time Worksheet

Write the time below each clock.

1.

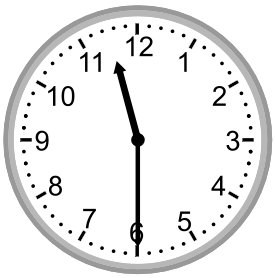

2.

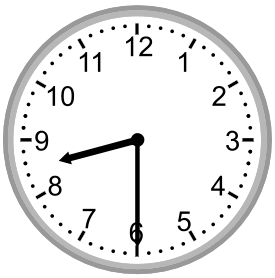

3.

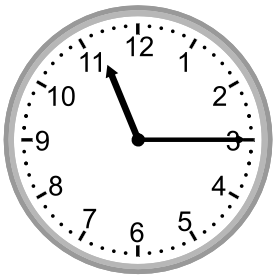

4.

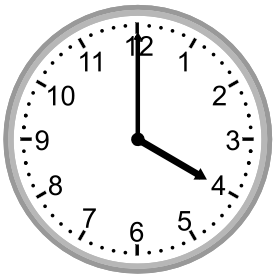

5.

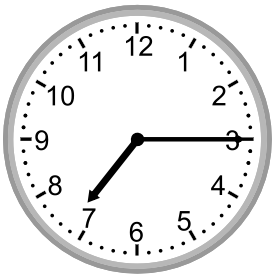

6.

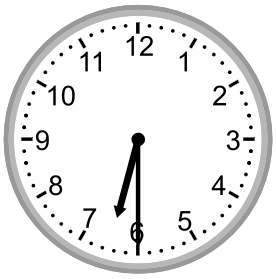

7.

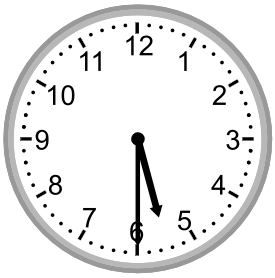

8.

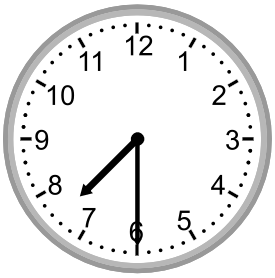

9.

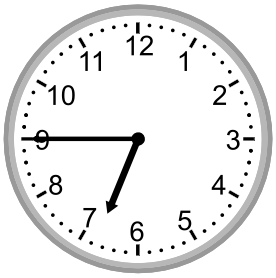

© www.k5learning.com

Telling time - quarter hours

Grade 2 Time Worksheet

Write the time below each clock.

1.

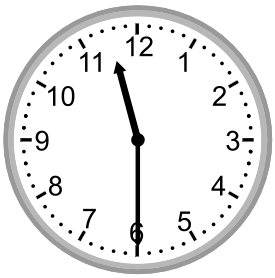

11:30

2.

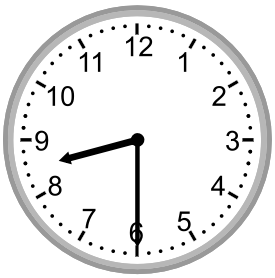

8:30

3.

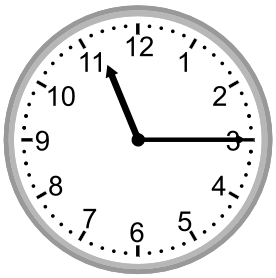

11:15

4.

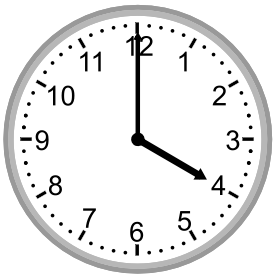

4:00

5.

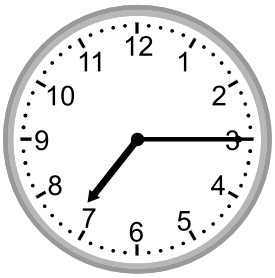

7:15

6.

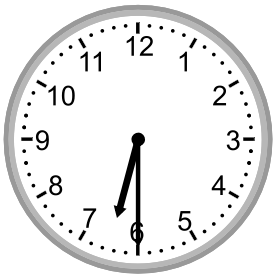

6:30

7.

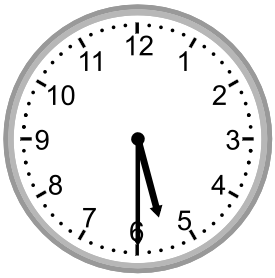

5:30

8.

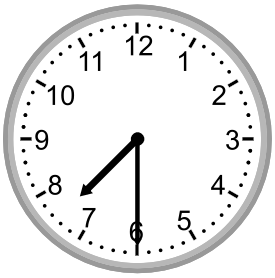

7:30

9.

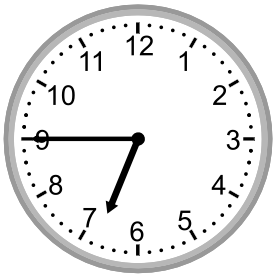

6:45

© www.k5learning.com