Fractional part of a set

Grade 4 Fractions Worksheet

Answer the questions. If it helps, draw the objects and divide them into equal groups.

What is 3/5 of 15? ___

What is 2/3 of 18? ___

What is 3/4 of 16? ___

What is 2/5 of 20? ___

© www.k5learning.com

Fractional part of a set

Grade 4 Fractions Worksheet

Answer the questions. If it helps, draw the objects and divide them into equal groups.

What is 3/5 of 15? **9**

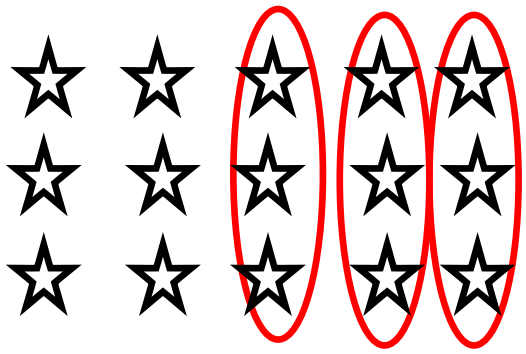

3/5 of 15 = 9

What is 2/3 of 18? **12**

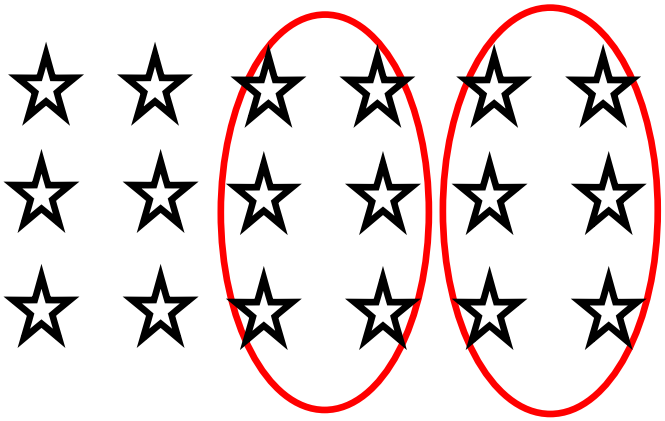

2/3 of 18 = 12

What is 3/4 of 16? **12**

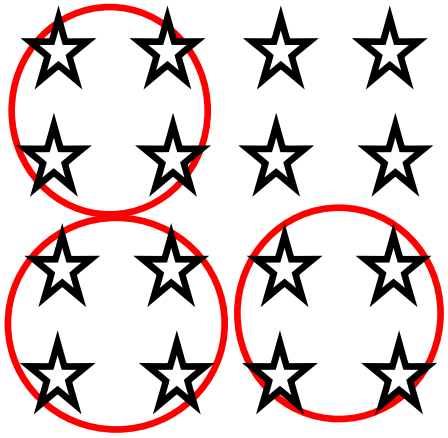

3/4 of 16 = 12

What is 2/5 of 20? **8**

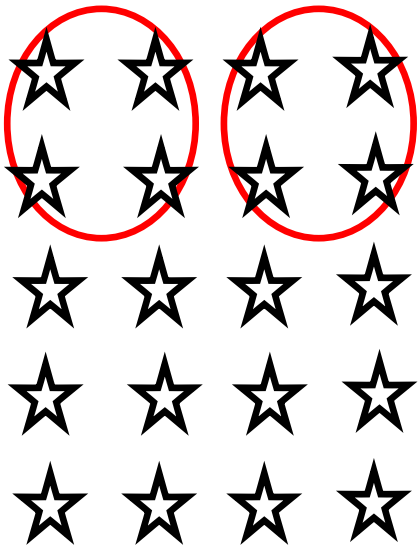

2/5 of 20 = 8

© www.k5learning.com