Rectangles - area and perimeter

Grade 4 Geometry Worksheet

Find the perimeter and area of each rectangle.

1.

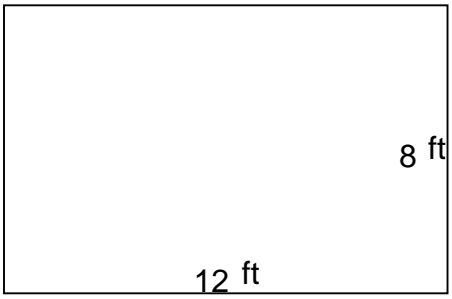

2.

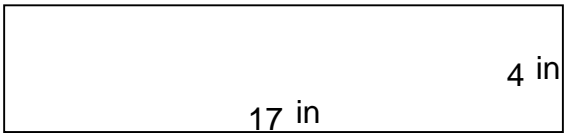

3.

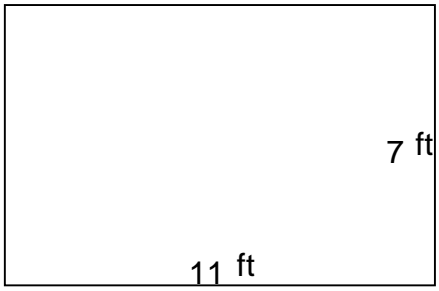

4.

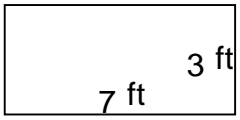

5.

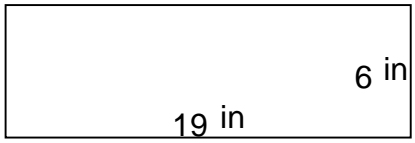

6.

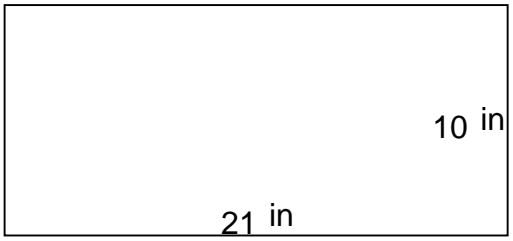

7.

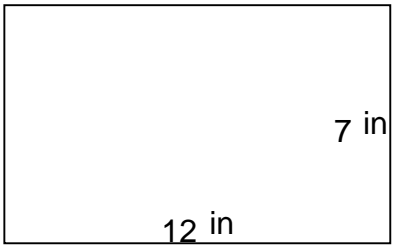

8.

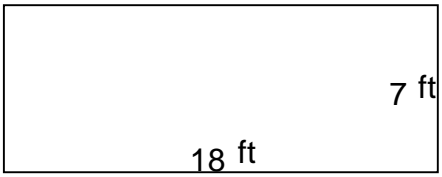

© www.k5learning.com

Rectangles - area and perimeter

Grade 4 Geometry Worksheet

Find the perimeter and area of each rectangle.

1.

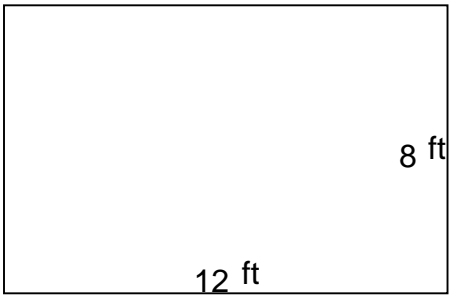

P = 40 ft A = 96 ft²

2.

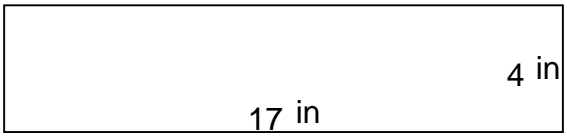

P = 42 in A = 68 in²

3.

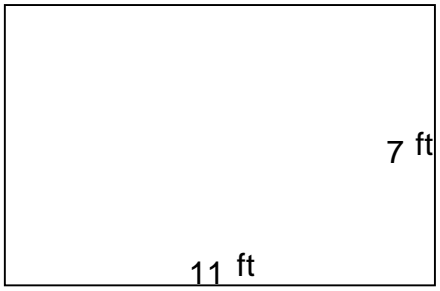

P = 36 ft A = 77 ft²

4.

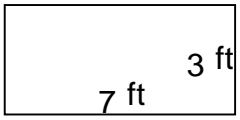

P = 20 ft A = 21 ft²

5.

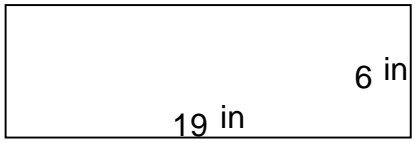

P = 50 in A = 114 in²

6.

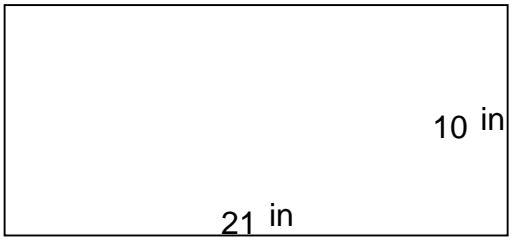

P = 62 in A = 210 in²

7.

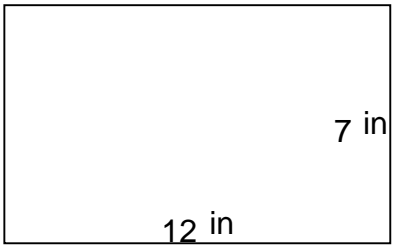

P = 38 in A = 84 in²

8.

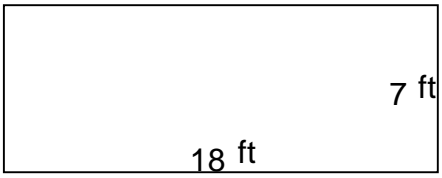

P = 50 ft A = 126 ft²

© www.k5learning.com