Rectangular shapes - area and perimeter

Grade 4 Geometry Worksheet

Find the perimeter and area of each rectangular shape.

1.

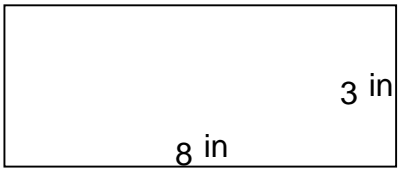

2.

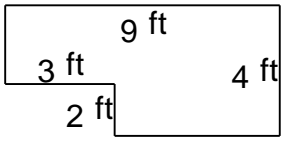

3.

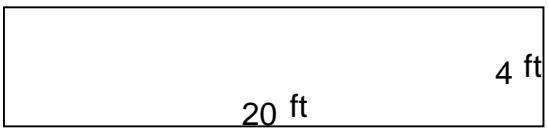

4.

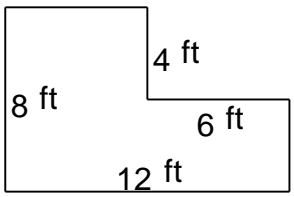

5.

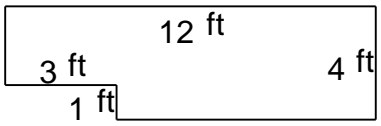

6.

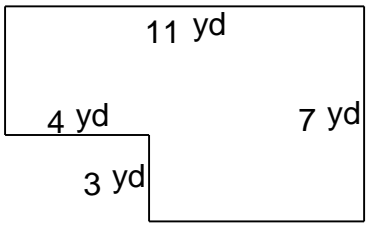

7.

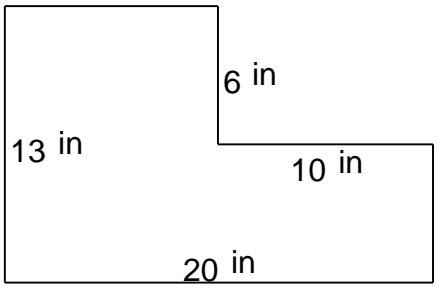

8.

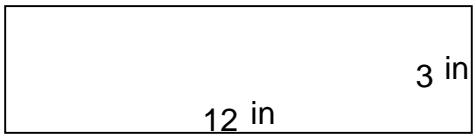

© www.k5learning.com

Rectangular shapes - area and perimeter

Grade 4 Geometry Worksheet

Find the perimeter and area of each rectangular shape.

1.

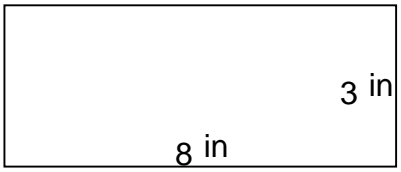

P = 22 in A = 24 in²

2.

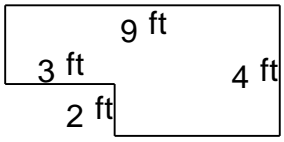

P = 26 ft A = 30 ft²

3.

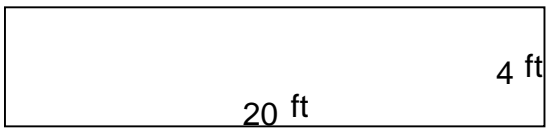

P = 48 ft A = 80 ft²

4.

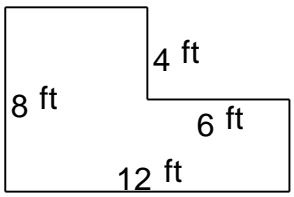

P = 40 ft A = 72 ft²

5.

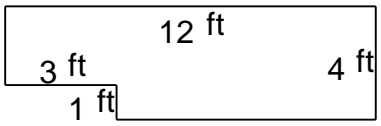

P = 32 ft A = 45 ft²

6.

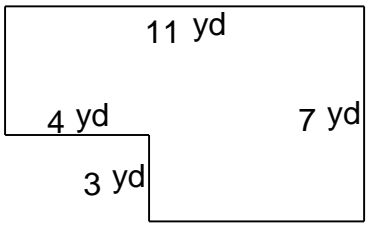

P = 36 yd A = 65 yd²

7.

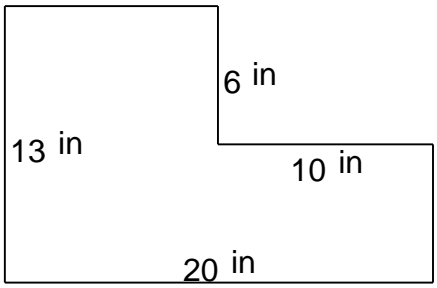

P = 66 in A = 200 in²

8.

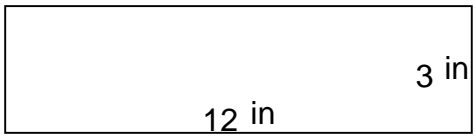

P = 30 in A = 36 in²

© www.k5learning.com