Light and dark

Grade 1 Science Worksheet

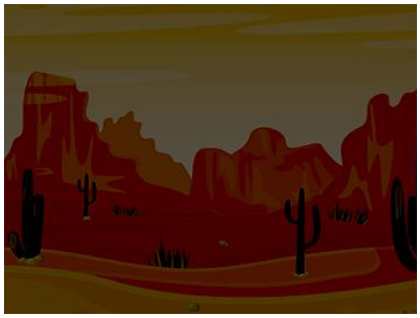

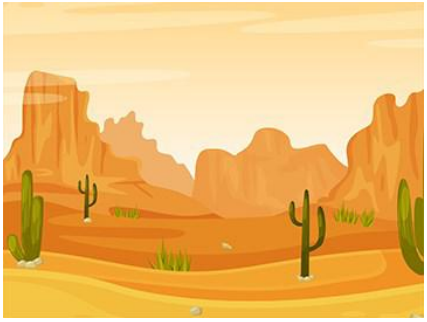

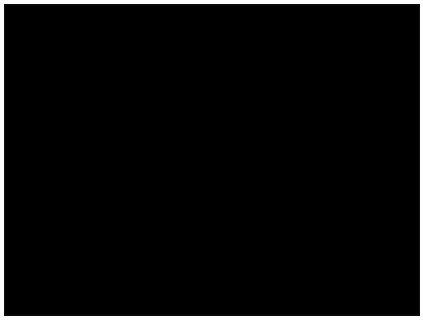

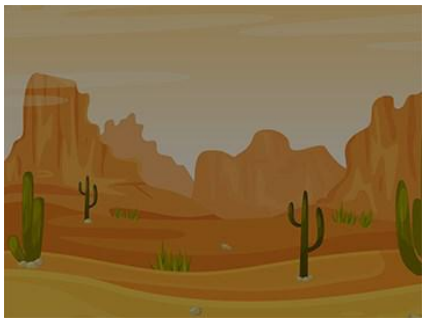

Which pictures have the most light?
Write 1 - 4 beside the pictures, with 1 being for the picture with the most light.

Can we see better during the day or night? *(Day / Night)*

Why? _____

© www.k5learning.com

Answers

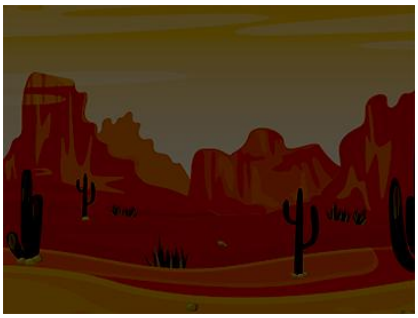

3

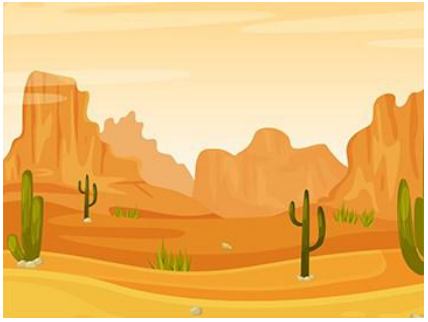

1

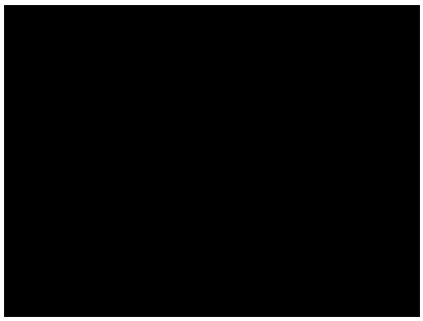

4

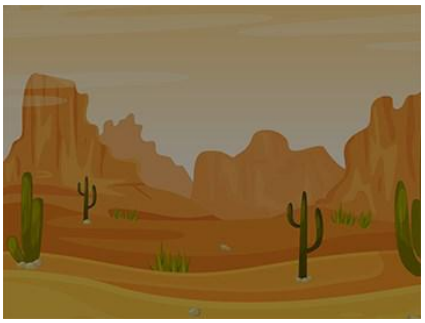

2

Can we see better during the day or night? *(Day / Night)*

Why?

We see better during the day because there is more light.

© www.k5learning.com