Balanced or unbalanced forces?

Grade 3 Science Worksheet

Look at each diagram. Write **balanced forces** or **unbalanced forces**.

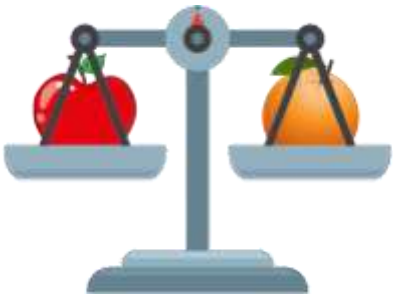

_____

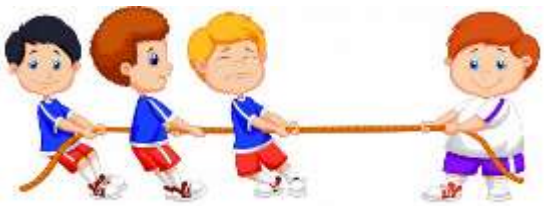

_____

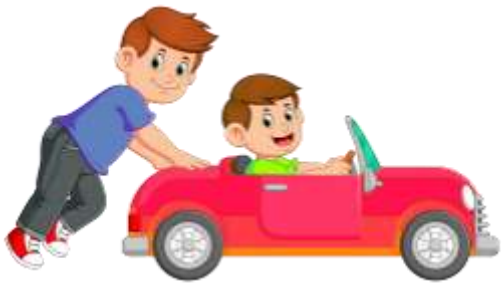

_____

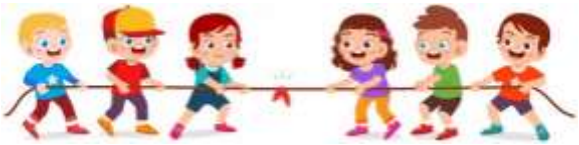

_____

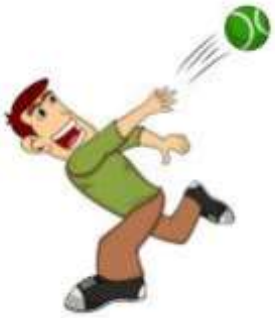

_____

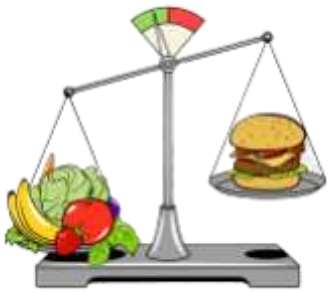

_____

© www.k5learning.com

Answers

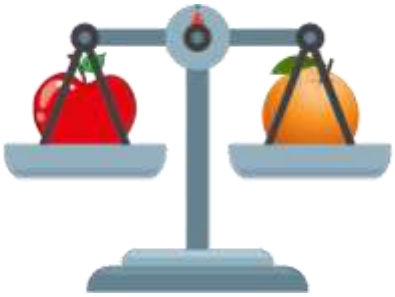

balanced force

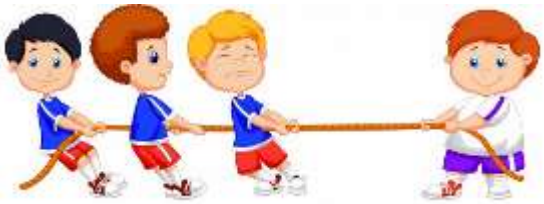

unbalanced force

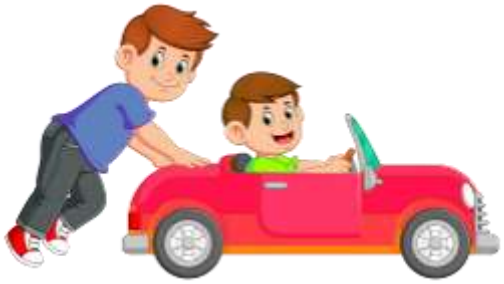

unbalanced force

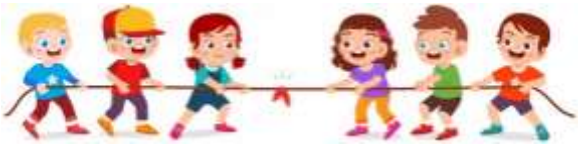

balanced force

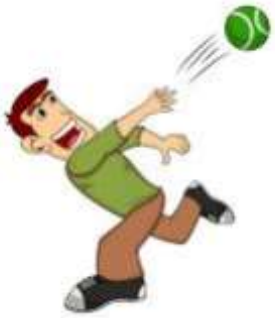

unbalanced force

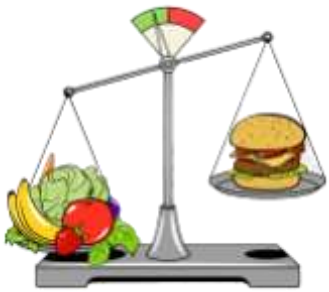

unbalanced force

© www.k5learning.com