Addition

Valentine's Day Worksheet

Count the objects and write the numbers.
Then solve the equations.

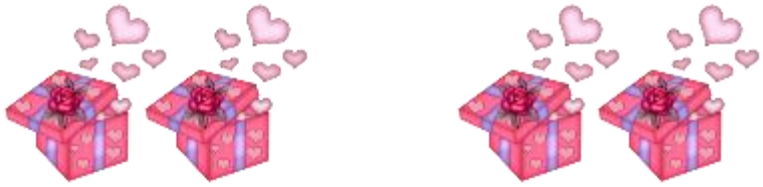

_____ + _____ = ☐

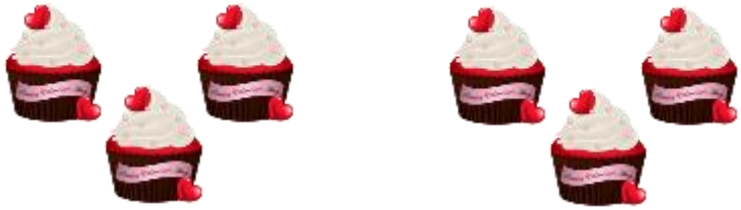

_____ + _____ = ☐

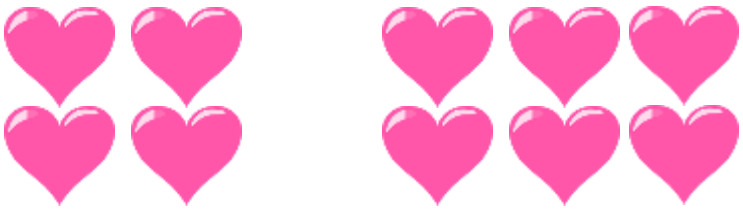

_____ + _____ = ☐

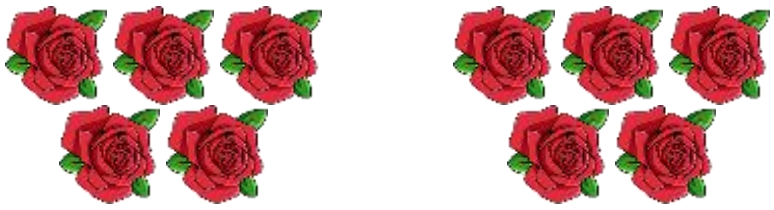

_____ + _____ = ☐

© www.k5learning.com

Addition

Valentine's Day Worksheet

Count the objects and write the numbers.
Then solve the equations.

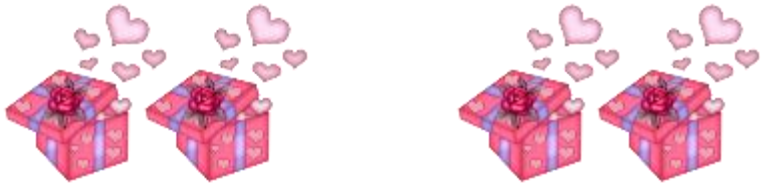

2 + 2 = 4

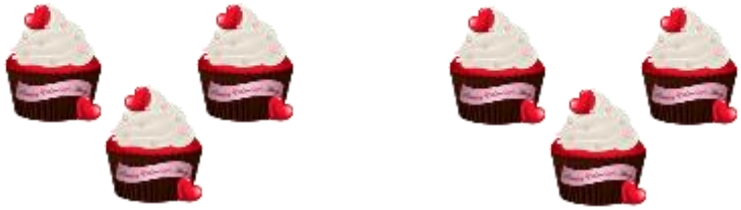

3 + 3 = 6

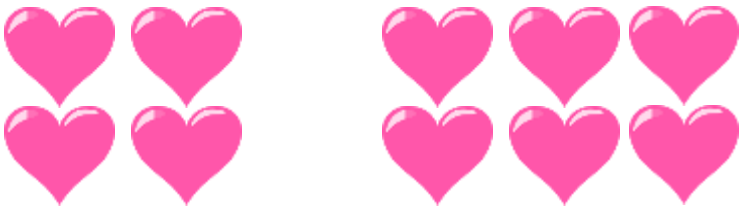

4 + 6 = 10

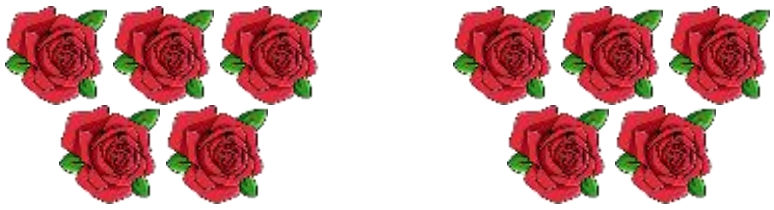

5 + 5 = 10

© www.k5learning.com