Comparing proper and improper fractions

Grade 3 Fractions Worksheet

Write > (greater than), < (less than) or = (equal to) between the fractions.

1)

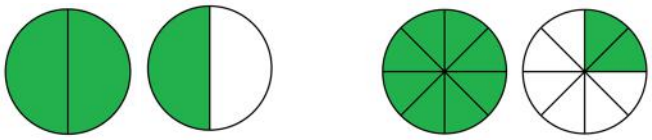

$\frac{3}{2}$ ☐ $\frac{10}{8}$

2)

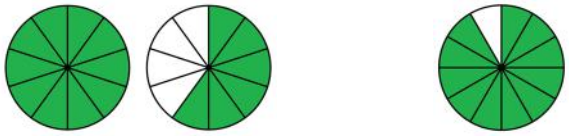

$\frac{16}{10}$ ☐ $\frac{11}{12}$

3)

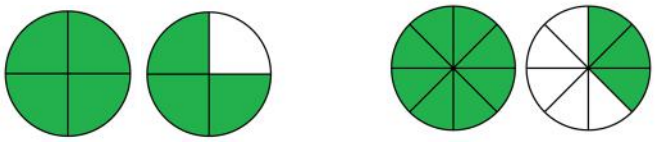

$\frac{7}{4}$ ☐ $\frac{11}{8}$

4)

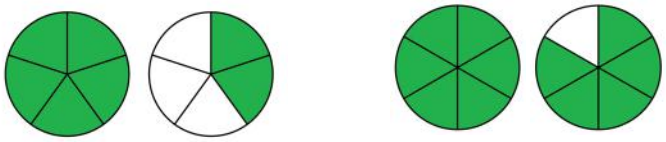

$\frac{7}{5}$ ☐ $\frac{11}{6}$

5)

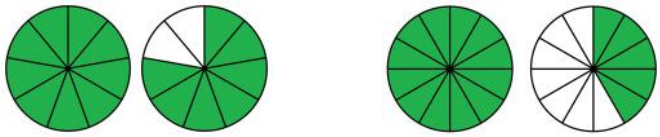

$\frac{16}{9}$ ☐ $\frac{17}{12}$

6)

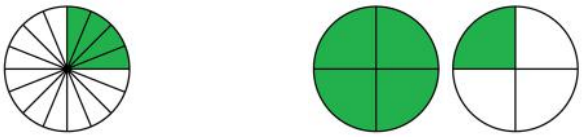

$\frac{4}{16}$ ☐ $\frac{5}{4}$

7)

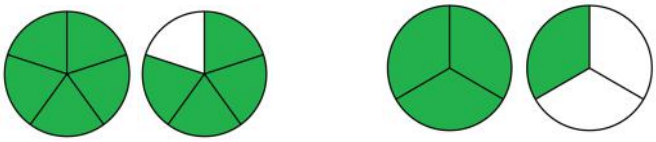

$\frac{9}{5}$ ☐ $\frac{4}{3}$

8)

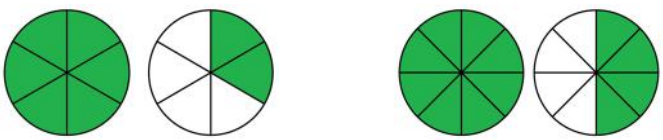

$\frac{8}{6}$ ☐ $\frac{12}{8}$

© www.k5learning.com

Answers

1)

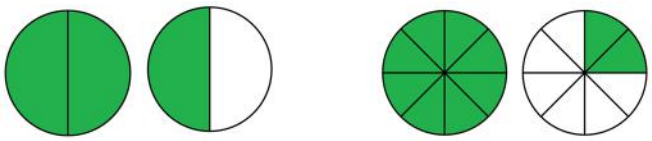

$\frac{3}{2}$ > $\frac{10}{8}$

2)

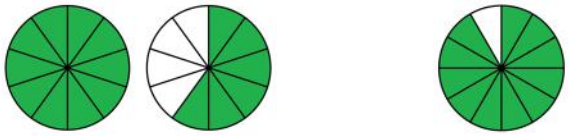

$\frac{16}{10}$ > $\frac{11}{12}$

3)

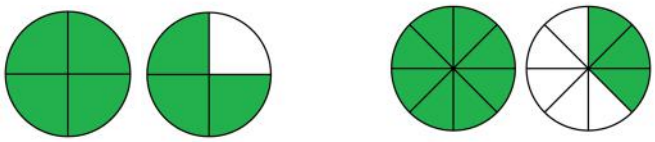

$\frac{7}{4}$ > $\frac{11}{8}$

4)

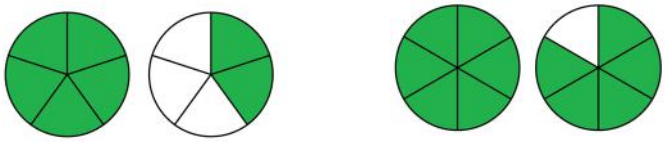

$\frac{7}{5}$ < $\frac{11}{6}$

5)

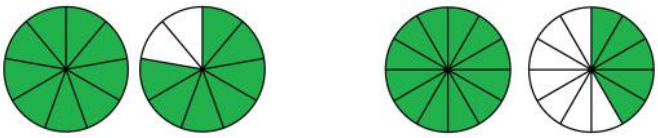

$\frac{16}{9}$ > $\frac{17}{12}$

6)

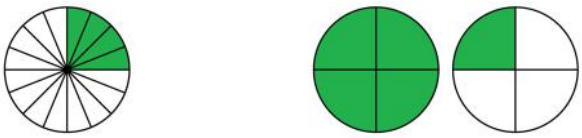

$\frac{4}{16}$ < $\frac{5}{4}$

7)

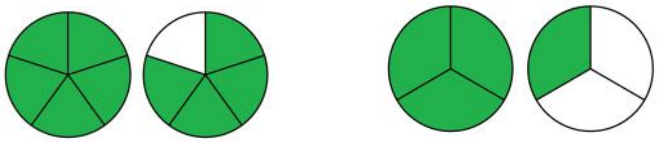

$\frac{9}{5}$ > $\frac{4}{3}$

8)

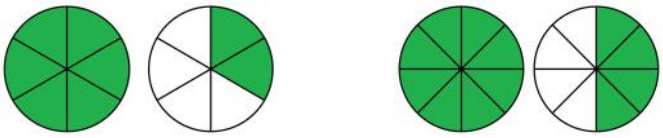

$\frac{8}{6}$ < $\frac{12}{8}$

© www.k5learning.com