Dividing into equal groups

Grade 3 Division Worksheet

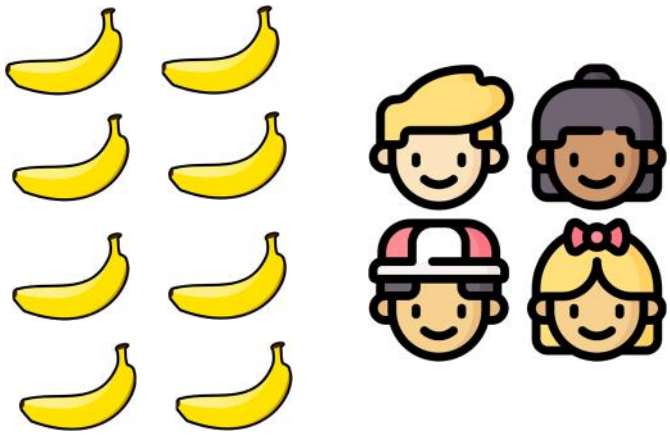

Divide the food between the kids & write the division equation.

____ ÷ ____ = ____

How many bananas does each kid get? _____

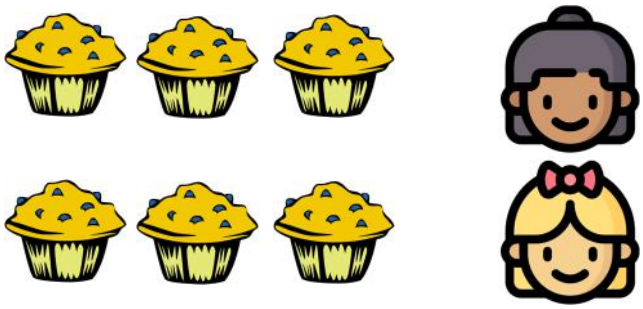

____ ÷ ____ = ____

How many muffins does each kid get? _____

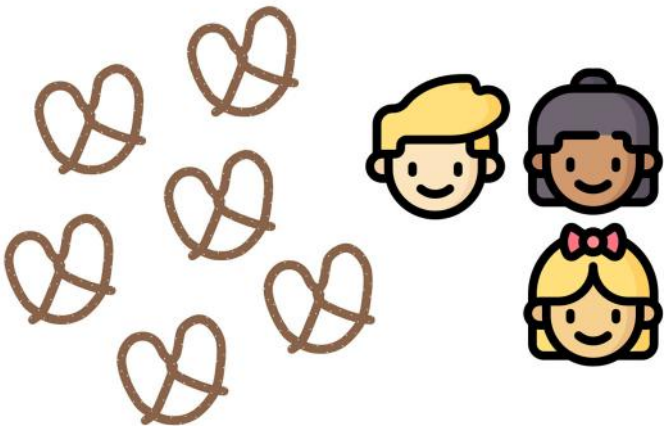

____ ÷ ____ = ____

How many pretzels does each kid get? _____

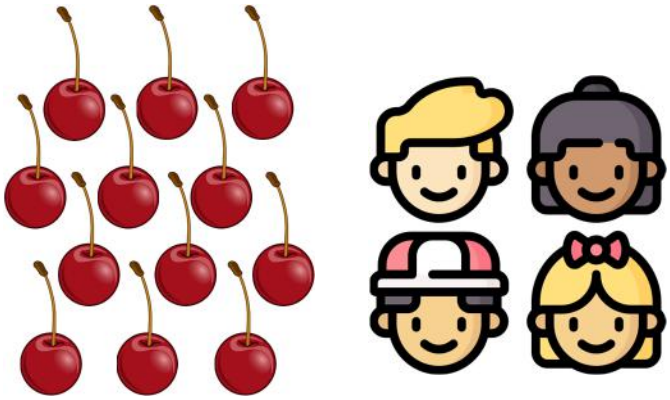

____ ÷ ____ = ____

How many cherries does each kid get? _____

© www.k5learning.com

Answers

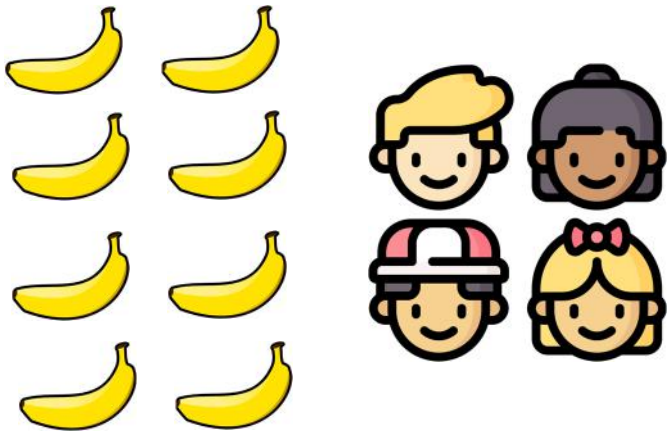

$8 \div 4 = 2$

How many bananas does each kid get? 2

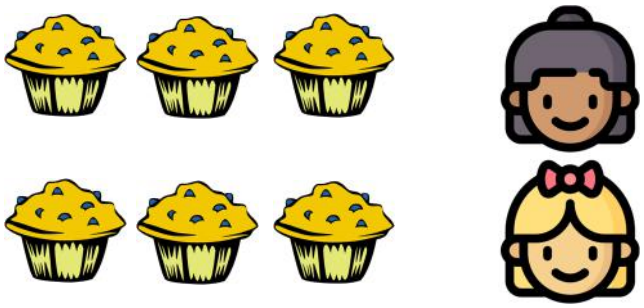

$6 \div 2 = 3$

How many muffins does each kid get? 3

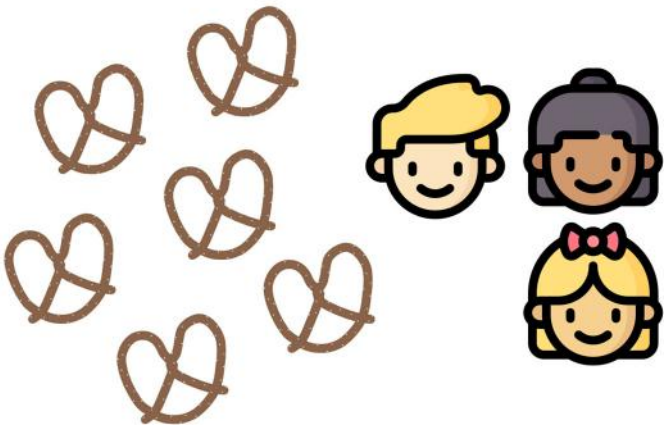

$6 \div 3 = 2$

How many pretzels does each kid get? 2

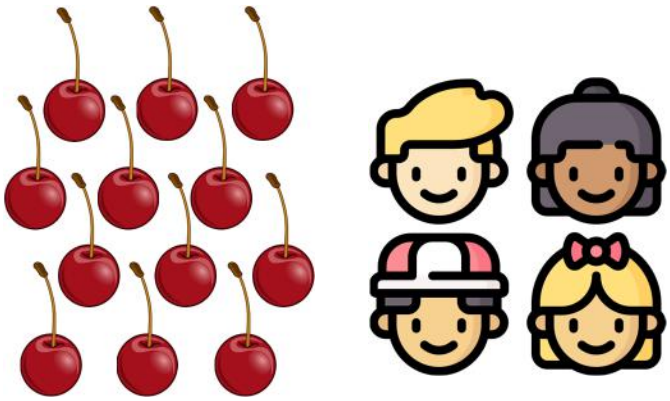

$12 \div 4 = 3$

How many cherries does each kid get? 3

© www.k5learning.com