Elapsed time - forward and backwards (1 minute increments)

Grade 3 Time Worksheet

Draw the clock hands to show the time it was or will be.

1.

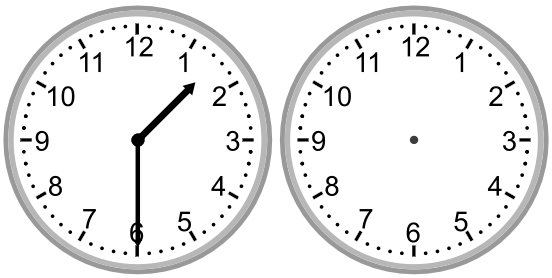

What time will it be in 1 hour 38 minutes?

2.

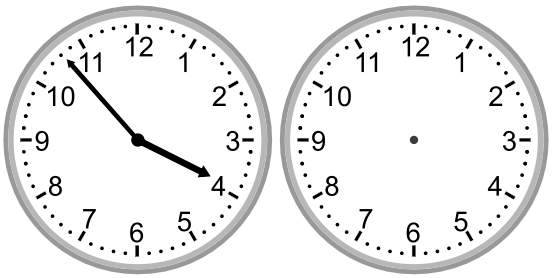

What time will it be in 1 hour 8 minutes?

3.

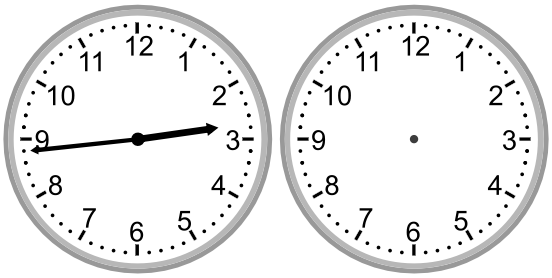

What time was it 4 hours 27 minutes ago?

4.

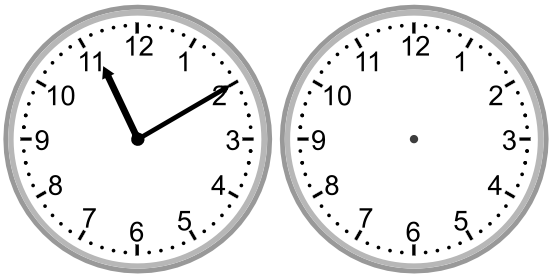

What time was it 3 hours 46 minutes ago?

5.

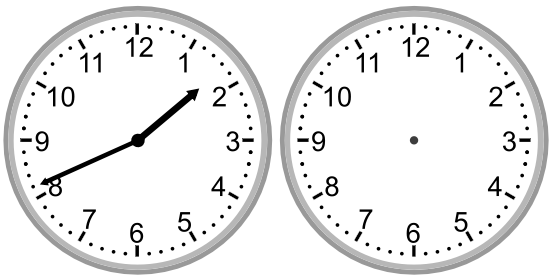

What time was it 4 hours 47 minutes ago?

6.

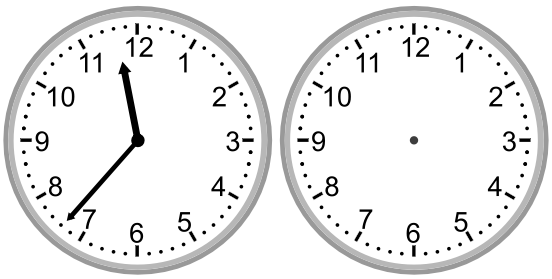

What time was it 4 hours 54 minutes ago?

© www.k5learning.com

Elapsed time - forward and backwards (1 minute increments)

Grade 3 Time Worksheet

Answers:

1.

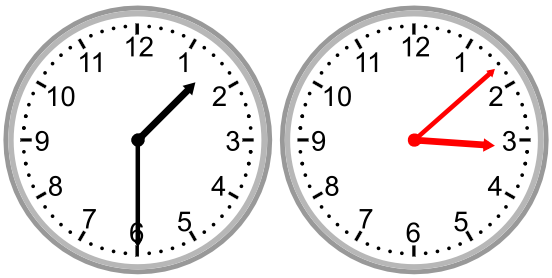

What time will it be in 1 hour 38 minutes?

2.

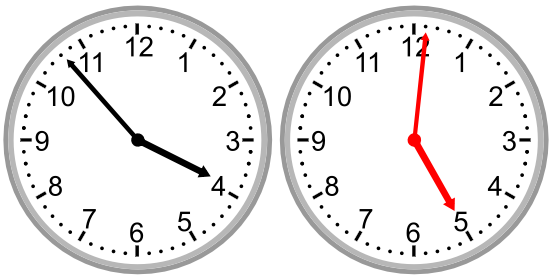

What time will it be in 1 hour 8 minutes?

3.

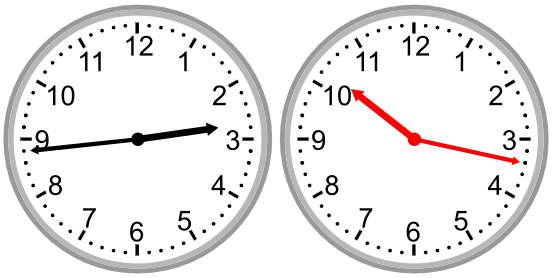

What time was it 4 hours 27 minutes ago?

4.

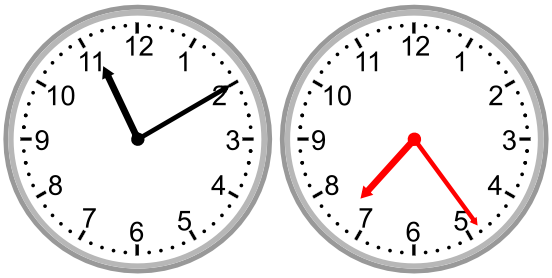

What time was it 3 hours 46 minutes ago?

5.

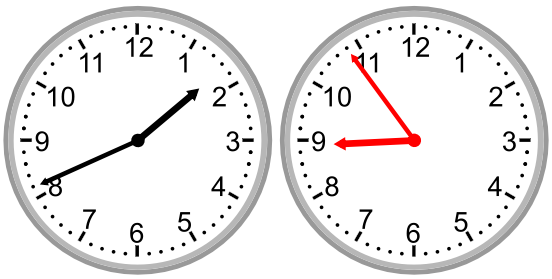

What time was it 4 hours 47 minutes ago?

6.

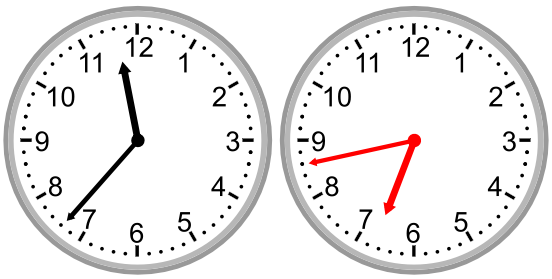

What time was it 4 hours 54 minutes ago?

© www.k5learning.com