Elapsed time - forward and backwards (15 minute increments)

Grade 3 Time Worksheet

Draw the clock hands to show the time it was or will be.

1.

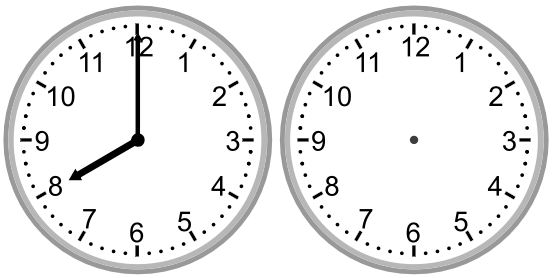

What time was it 5 hours 45 minutes ago?

2.

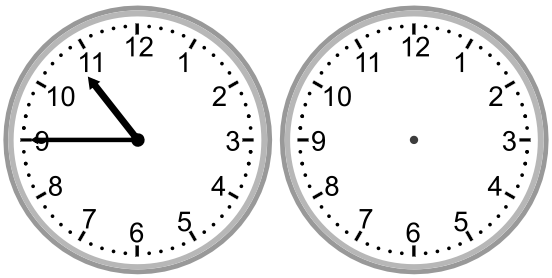

What time will it be in 3 hours 45 minutes?

3.

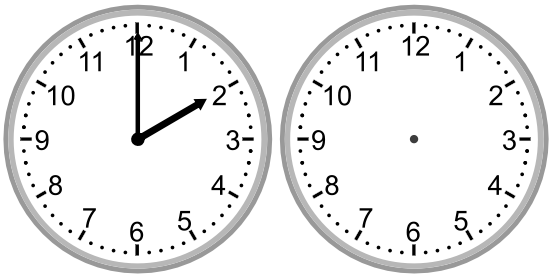

What time was it 1 hour 30 minutes ago?

4.

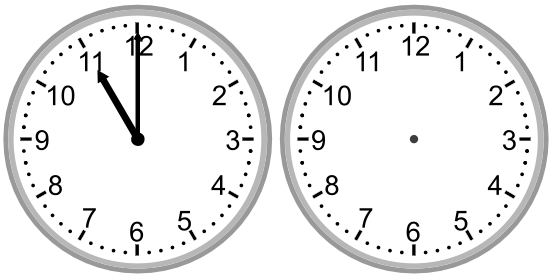

What time will it be in 2 hours 15 minutes?

5.

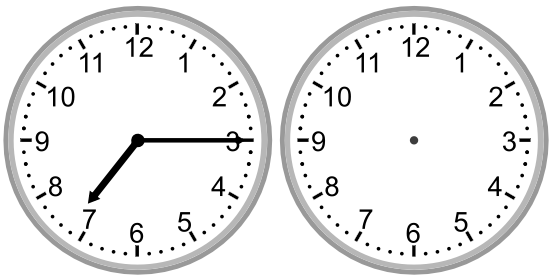

What time will it be in 1 hour 15 minutes?

6.

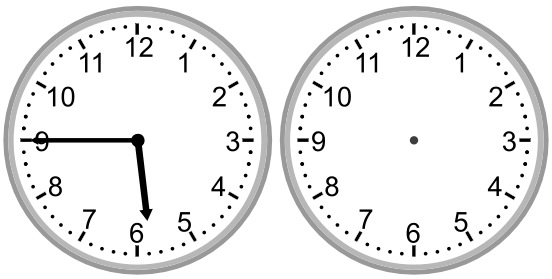

What time will it be in 2 hours 30 minutes?

© www.k5learning.com

Elapsed time - forward and backwards (15 minute increments)

Grade 3 Time Worksheet

Answers:

1.

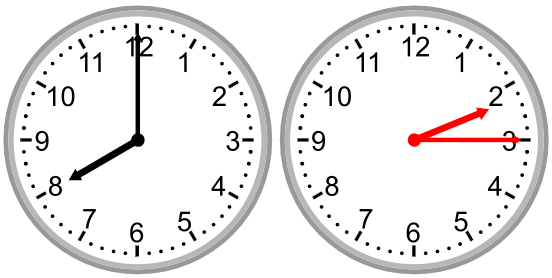

What time was it 5 hours 45 minutes ago?

2.

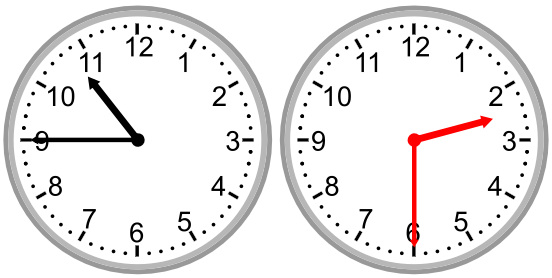

What time will it be in 3 hours 45 minutes?

3.

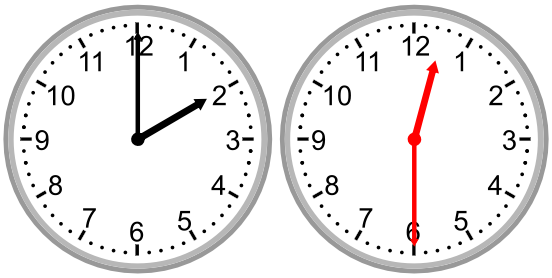

What time was it 1 hour 30 minutes ago?

4.

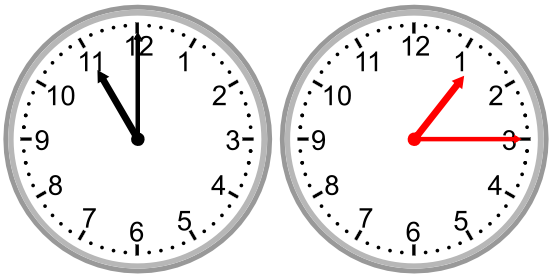

What time will it be in 2 hours 15 minutes?

5.

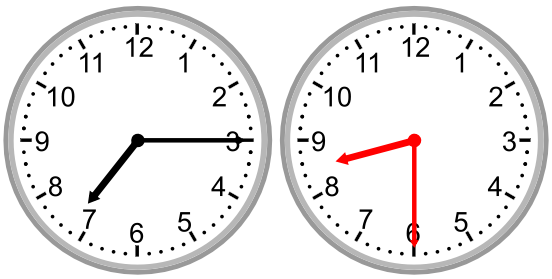

What time will it be in 1 hour 15 minutes?

6.

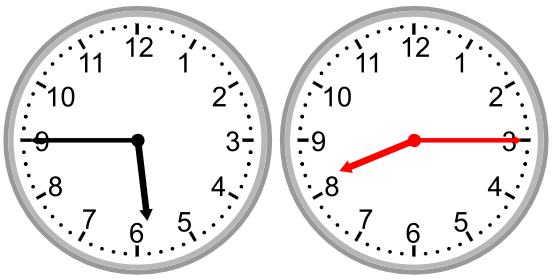

What time will it be in 2 hours 30 minutes?

© www.k5learning.com