Multiplication & division fact families

Grade 3 Division Worksheet

Complete each family of facts.

1.

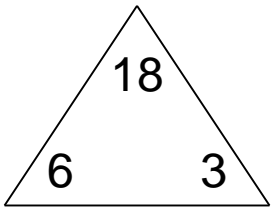

	×		=	
	×		=	
	÷		=	
	÷		=	

2.

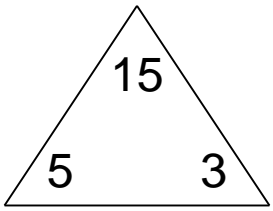

	×		=	
	×		=	
	÷		=	
	÷		=	

3.

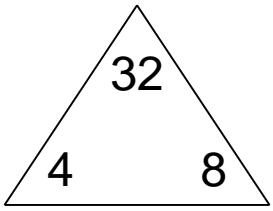

	×		=	
	×		=	
	÷		=	
	÷		=	

4.

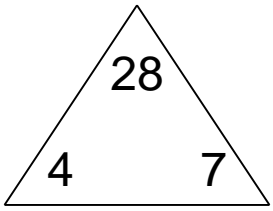

	×		=	
	×		=	
	÷		=	
	÷		=	

© www.k5learning.com

Multiplication & division fact families

Grade 3 Division Worksheet

Complete each family of facts.

1.

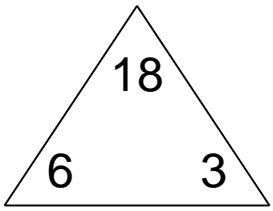

6	×	3	=	18
3	×	6	=	18
18	÷	6	=	3
18	÷	3	=	6

2.

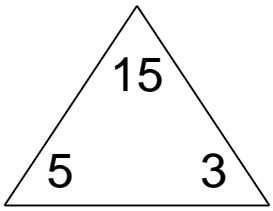

5	×	3	=	15
3	×	5	=	15
15	÷	5	=	3
15	÷	3	=	5

3.

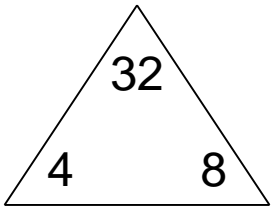

4	×	8	=	32
8	×	4	=	32
32	÷	4	=	8
32	÷	8	=	4

4.

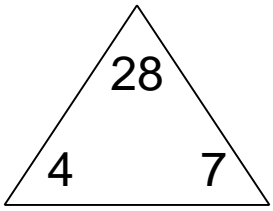

4	×	7	=	28
7	×	4	=	28
28	÷	4	=	7
28	÷	7	=	4

© www.k5learning.com