Perimeter of rectangles

Grade 3 Geometry Worksheet

Find the perimeter of each rectangle.

1) 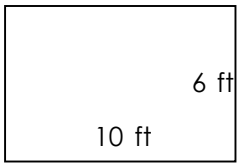

_____

2) 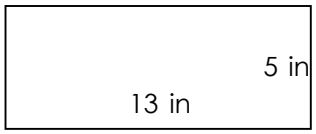

_____

3) 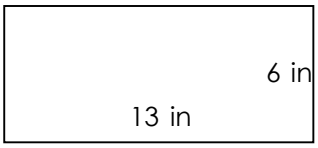

_____

4) 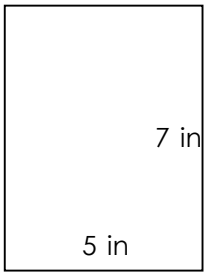

_____

5) 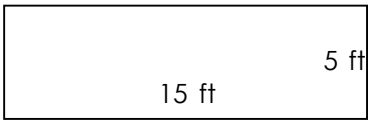

_____

6) 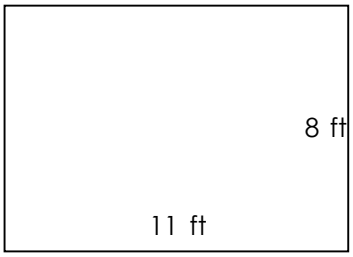

_____

7) 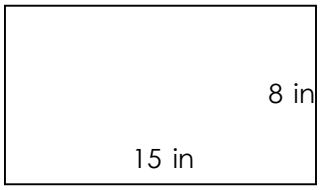

_____

8) 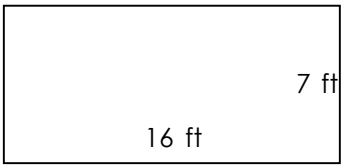

_____

9) 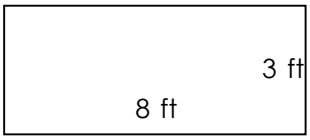

_____

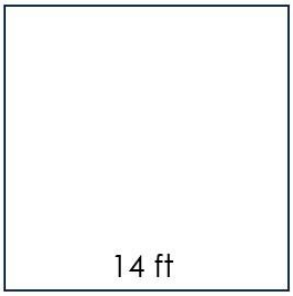

Find the perimeter of the square.

© www.k5learning.com

Perimeter of rectangles

Grade 3 Geometry Worksheet

Find the perimeter of each rectangle.

1) 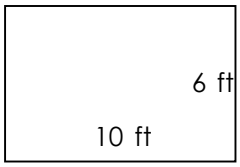

P = 32 ft

2) 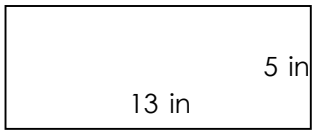

P = 36 in

3) 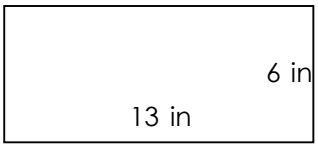

P = 38 in

4) 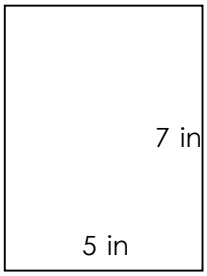

P = 24 in

5) 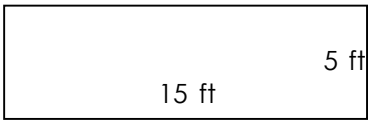

P = 40 ft

6) 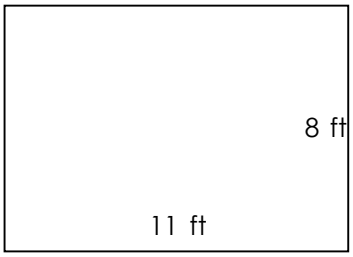

P = 38 ft

7) 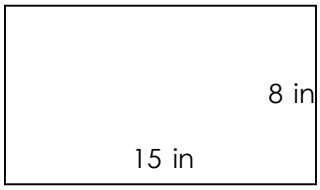

P = 46 in

8) 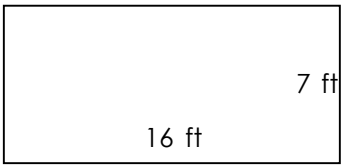

P = 46 ft

9) 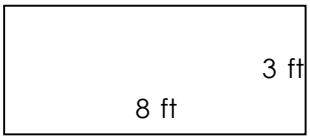

P = 22 ft

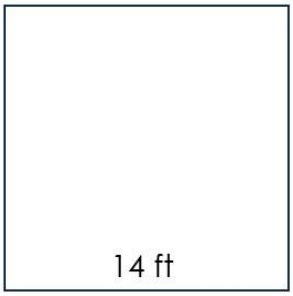

Find the perimeter of the square.

Perimeter = 56 ft

© www.k5learning.com