Multiplication sentences and arrays

Grade 3 Multiplication Worksheet

Write a multiplication equation to find the number of shapes.

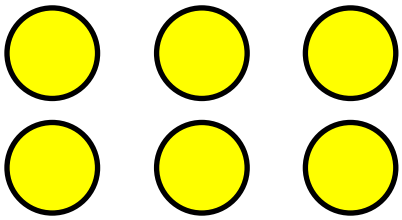

☐ x ☐ = ☐

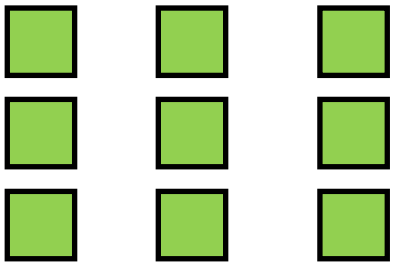

☐ x ☐ = ☐

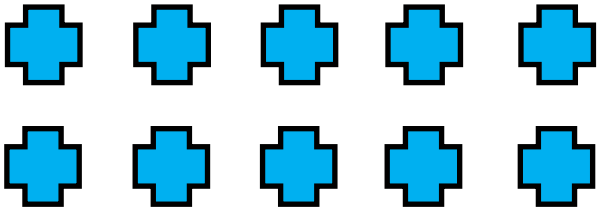

☐ x ☐ = ☐

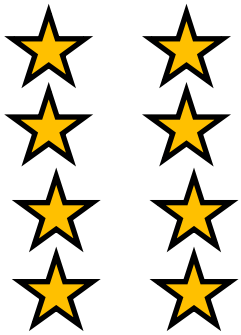

☐ x ☐ = ☐

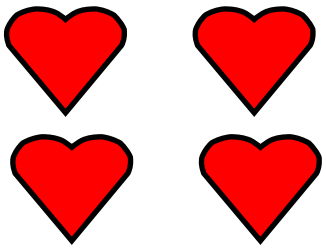

☐ x ☐ = ☐

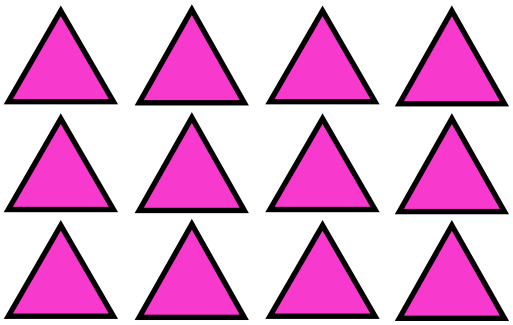

☐ x ☐ = ☐

© www.k5learning.com

Answers

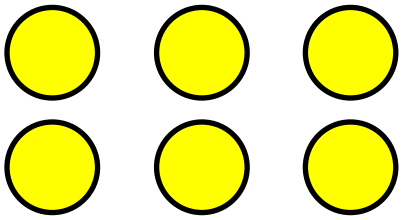

2 x 3 = 6 or
3 x 2 = 6

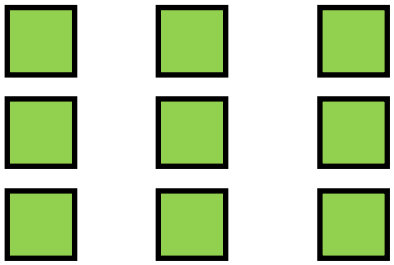

3 x 3 = 9

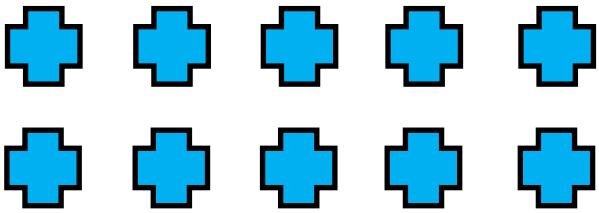

2 x 5 = 10 or
5 x 2 = 10

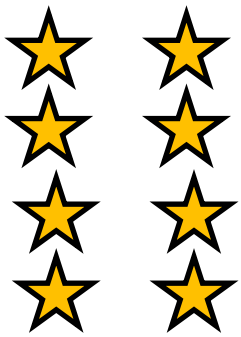

4 x 2 = 8 or
2 x 4 = 8

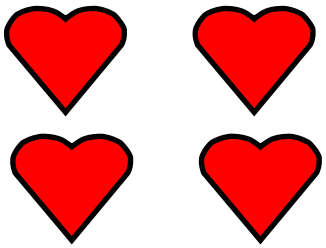

2 x 2 = 4

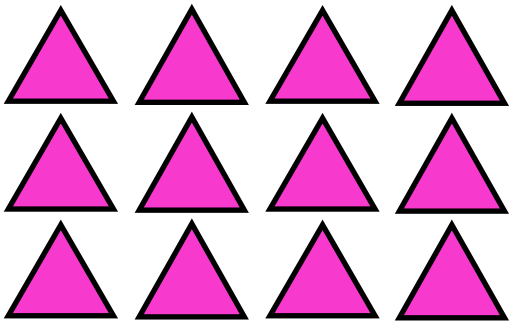

3 x 4 = 12 or
4 x 3 = 12

© www.k5learning.com