Multiply with arrays

Grade 3 Multiplication Worksheet

Color in squares to solve the multiplication question.

3 x 3 = _____

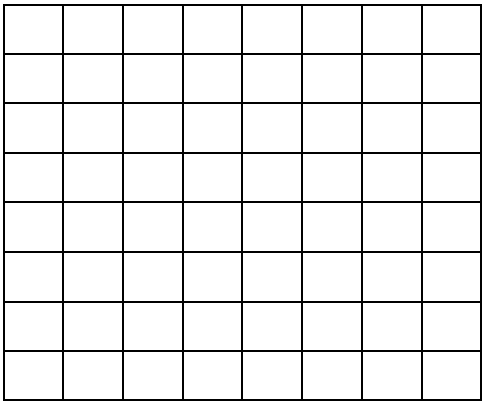

2 x 4 = _____

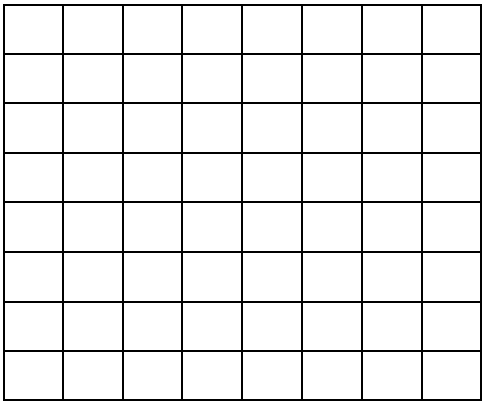

4 x 5 = _____

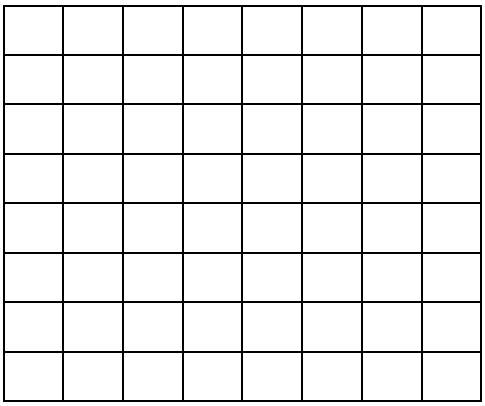

3 x 6 = _____

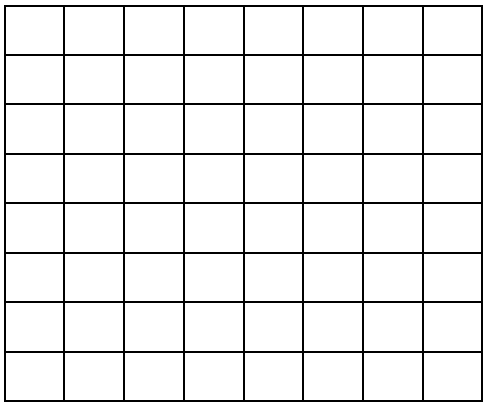

5 x 2 = _____

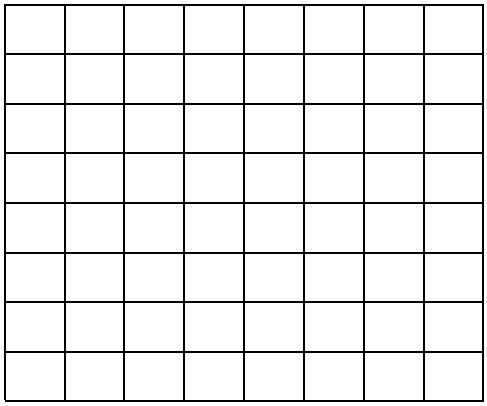

6 x 4 = _____

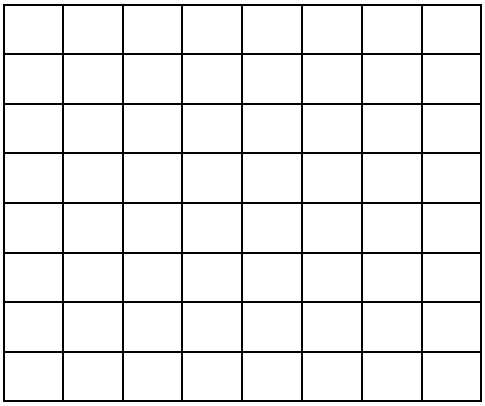

© www.k5learning.com

Answers

3 x 3 = 9

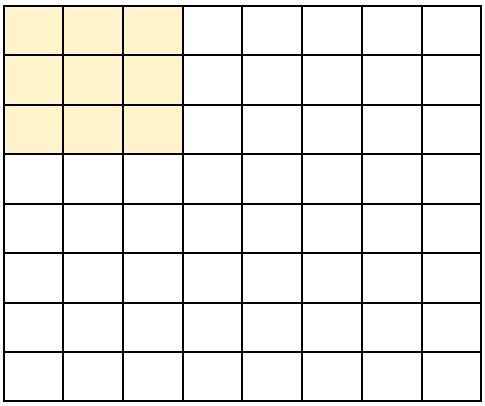

2 x 4 = 8

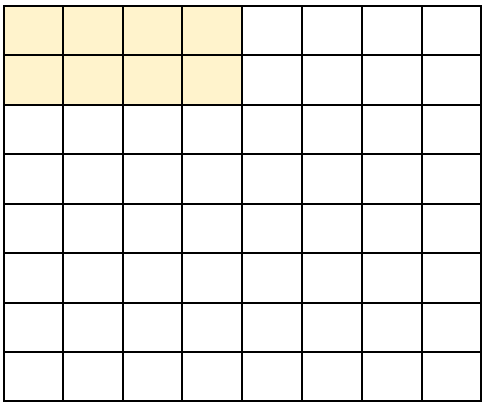

4 x 5 = 20

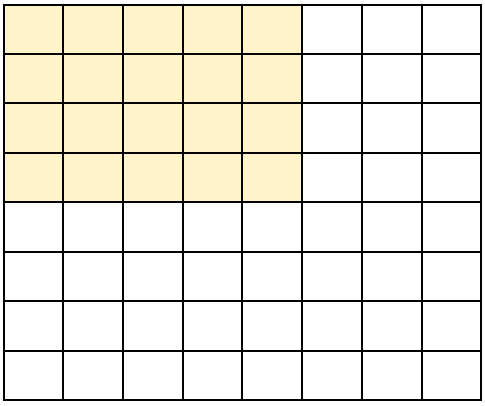

3 x 6 = 18

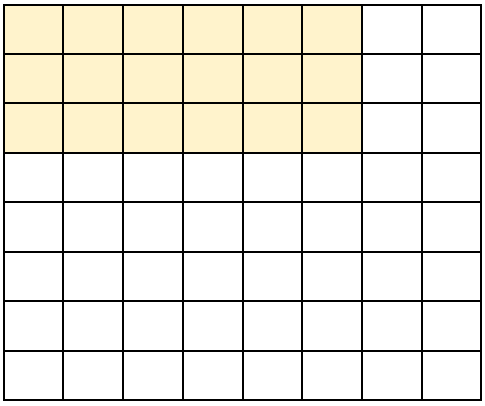

5 x 2 = 10

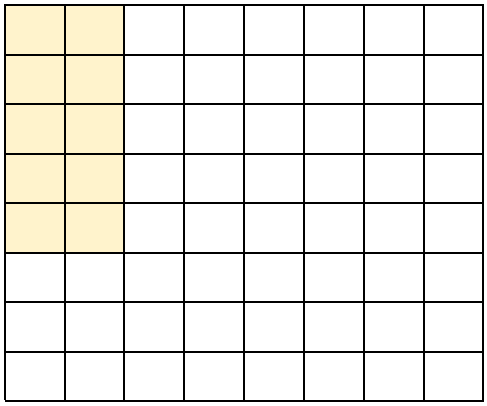

6 x 4 = 24

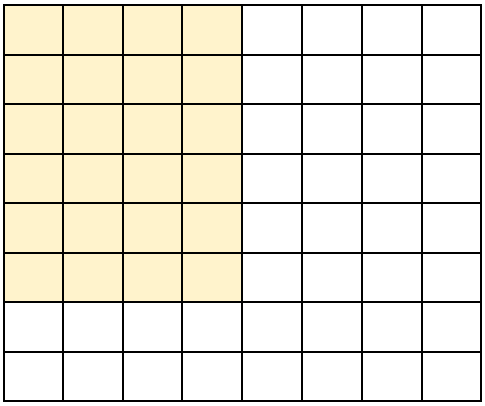

© www.k5learning.com