Telling time - 5 minute intervals

Grade 3 Time Worksheet

Write the time below each clock.

1.

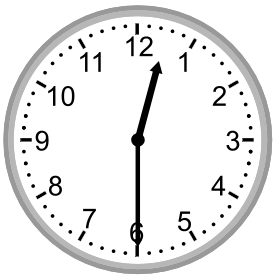

2.

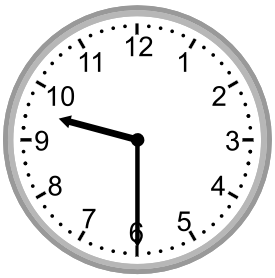

3.

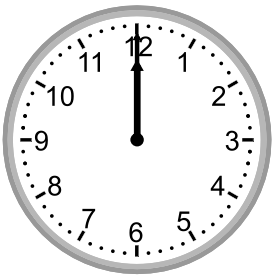

4.

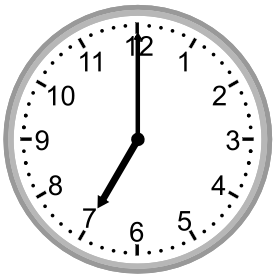

5.

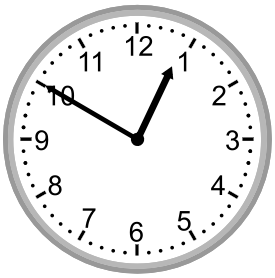

6.

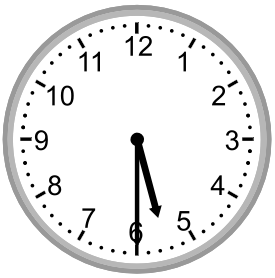

7.

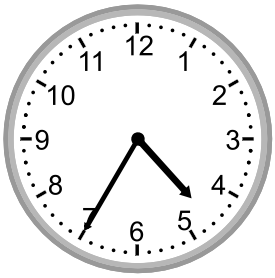

8.

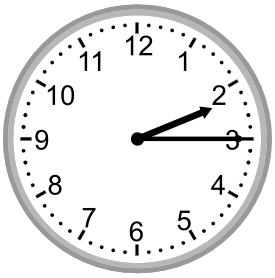

9.

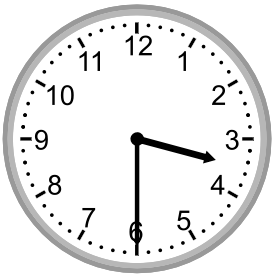

© www.k5learning.com

Telling time - 5 minute intervals

Grade 3 Time Worksheet

Write the time below each clock.

1.

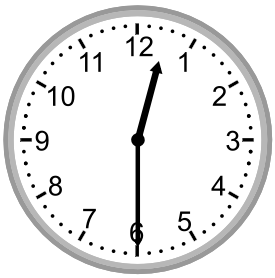

12:30

2.

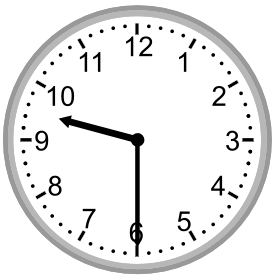

9:30

3.

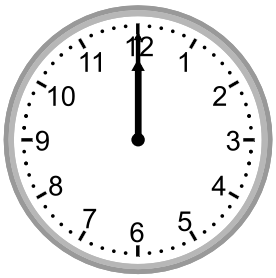

12:00

4.

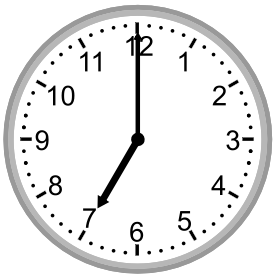

7:00

5.

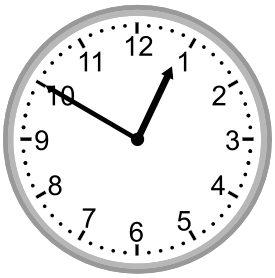

12:50

6.

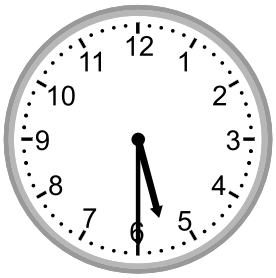

5:30

7.

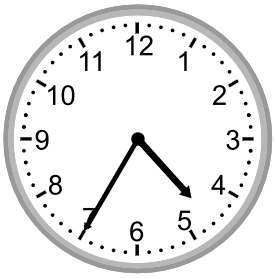

4:35

8.

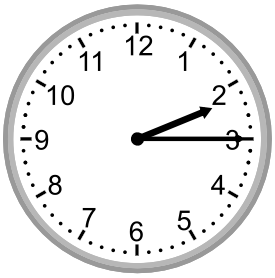

2:15

9.

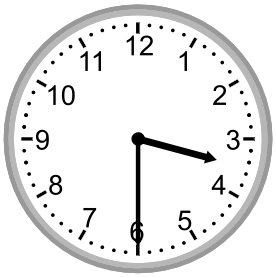

3:30

© www.k5learning.com