Telling time - 5 minute intervals

Grade 3 Time Worksheet

Write the time below each clock.

1.

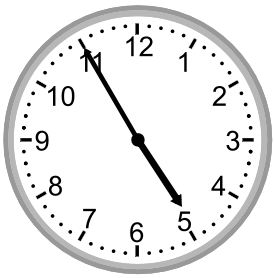

2.

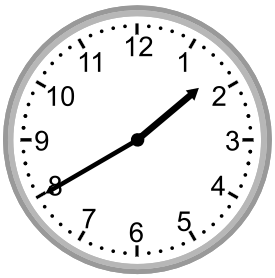

3.

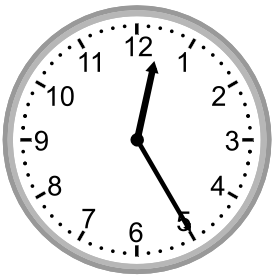

4.

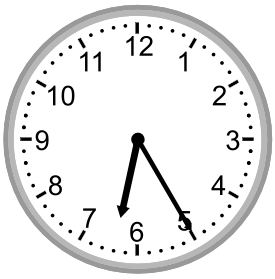

5.

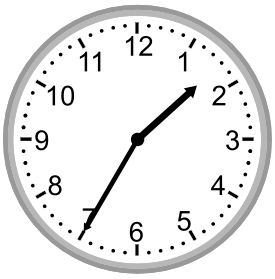

6.

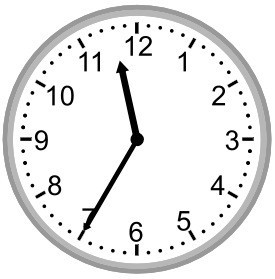

7.

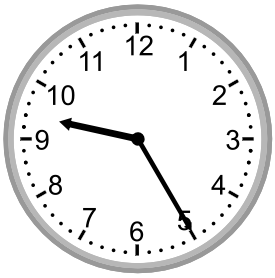

8.

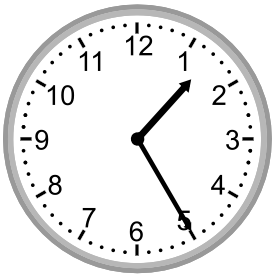

9.

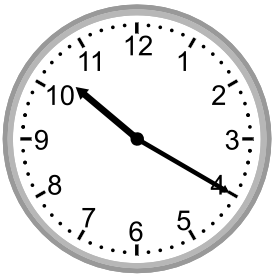

© www.k5learning.com

Telling time - 5 minute intervals

Grade 3 Time Worksheet

Write the time below each clock.

1.

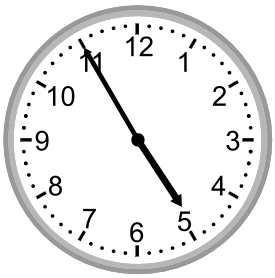

4:55

2.

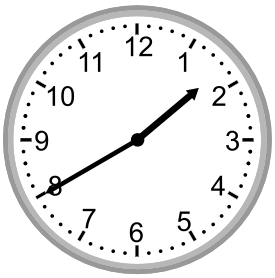

1:40

3.

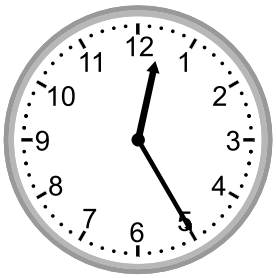

12:25

4.

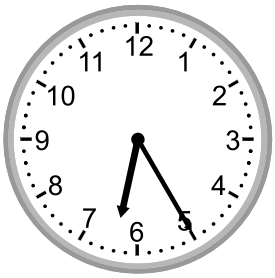

6:25

5.

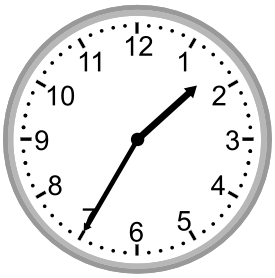

1:35

6.

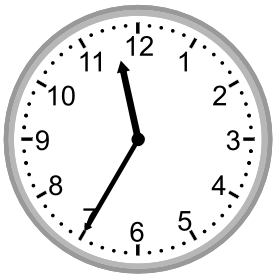

11:35

7.

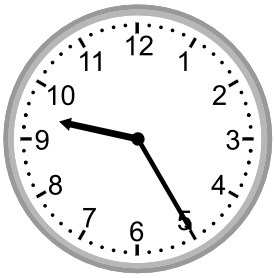

9:25

8.

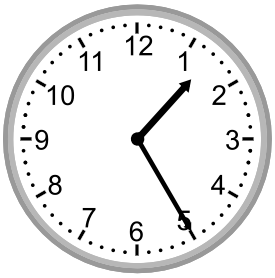

1:25

9.

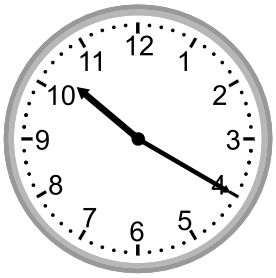

10:20

© www.k5learning.com