Reading a scale (pounds)

Grade 3 Measurement Worksheet

Find the weight of the following objects.

1)

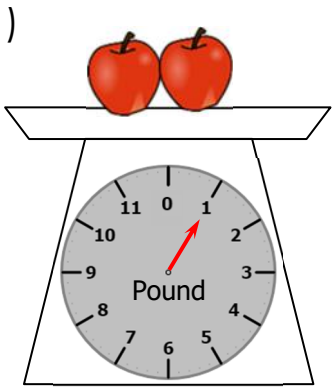

_____ pounds

2)

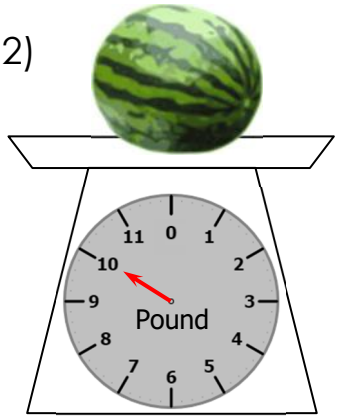

_____ pounds

3)

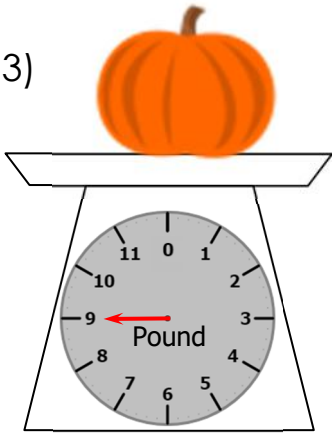

_____ pounds

4)

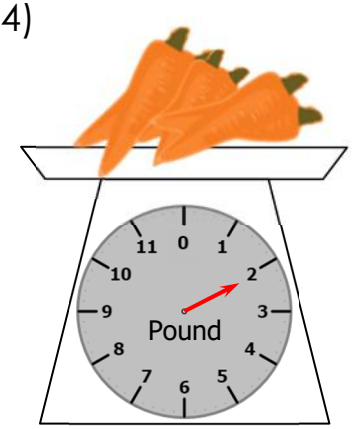

_____ pounds

5)

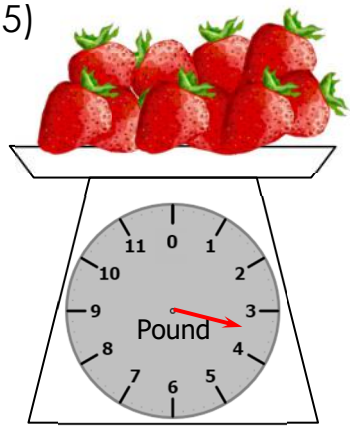

_____ pounds

6)

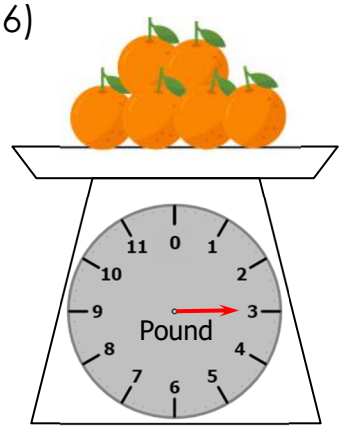

_____ pounds

7)

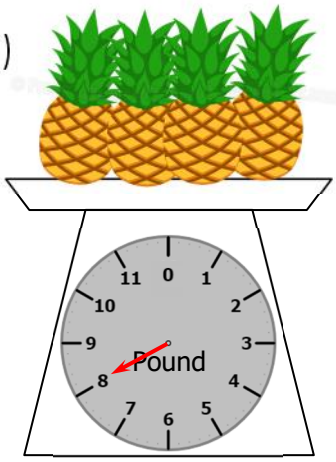

_____ pounds

8)

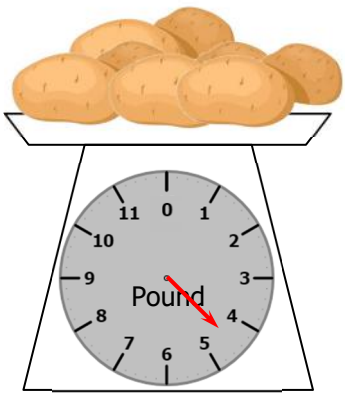

_____ pounds

9)

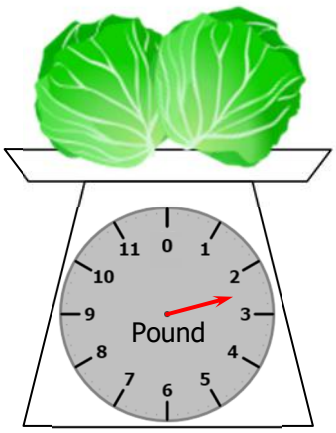

_____ pounds

© www.k5learning.com

Answers

1) 1 pound
2) 10 pounds
3) 9 pounds
4) 2 pounds
5) 3.5 pounds
6) 3 pounds
7) 8 pounds
8) 4.5 pounds
9) 2.5 pounds

© www.k5learning.com