Area of Isosceles and Right Triangles

Grade 5 Geometry Worksheet

Find the area of each triangle.

1)

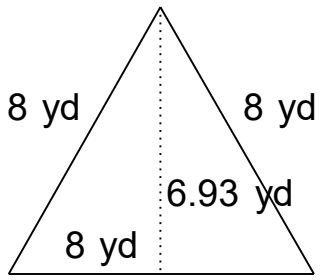

2)

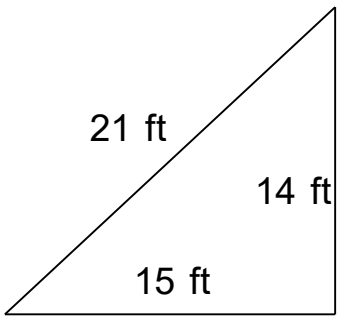

3)

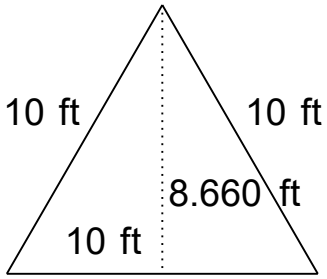

4)

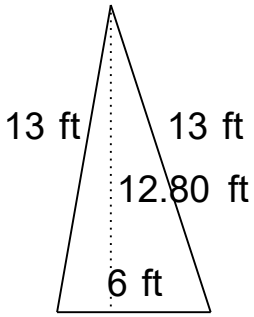

5)

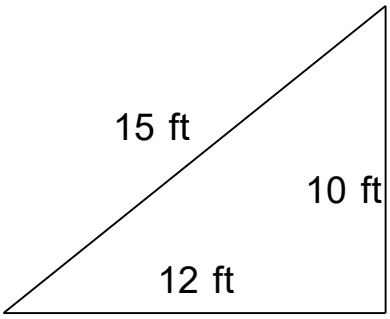

6)

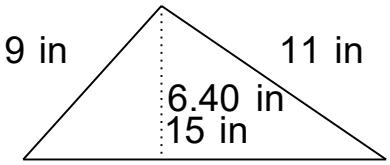

© www.k5learning.com

Area of Isosceles and Right Triangles

Grade 5 Geometry Worksheet

Find the area of each triangle.

1)

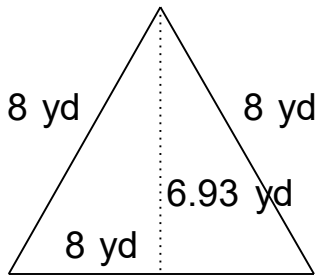

A = 27.72 yd²

2)

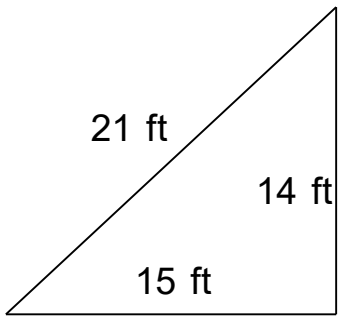

A = 105 ft²

3)

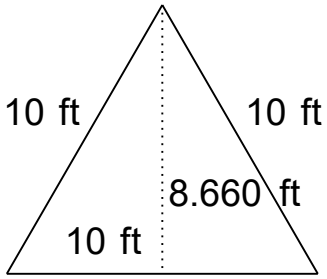

A = 43.3 ft²

4)

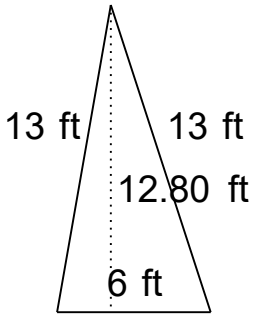

A = 38.4 ft²

5)

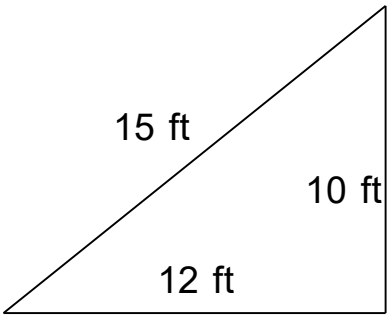

A = 60 ft²

6)

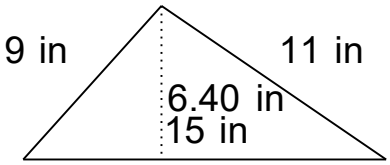

A = 48 in²

© www.k5learning.com