Rectangles - area and perimeter

Grade 5 Geometry Worksheet

Find the perimeter and area of each rectangle.

1.

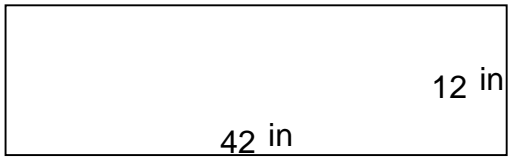

2.

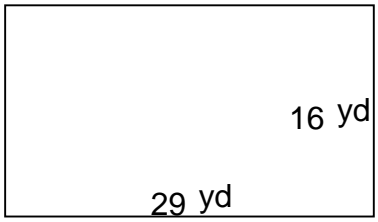

3.

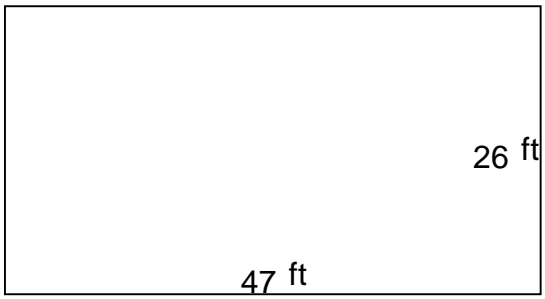

4.

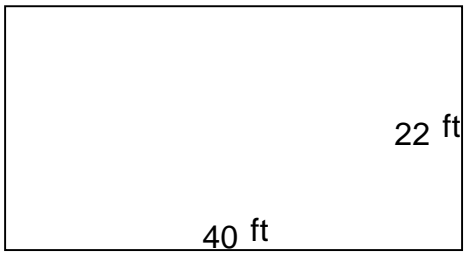

5.

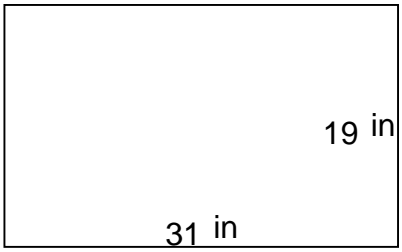

6.

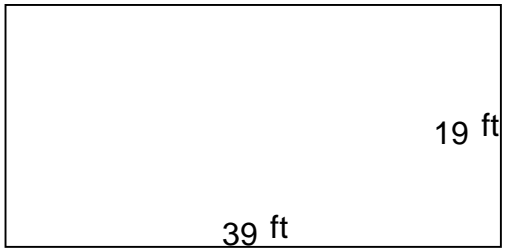

7.

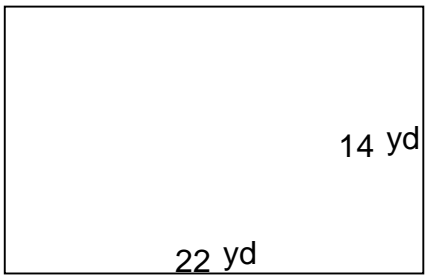

8.

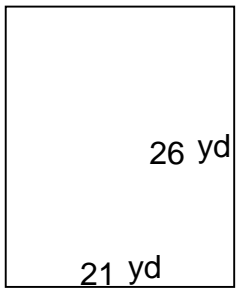

© www.k5learning.com

Rectangles - area and perimeter

Grade 5 Geometry Worksheet

Find the perimeter and area of each rectangle.

1.

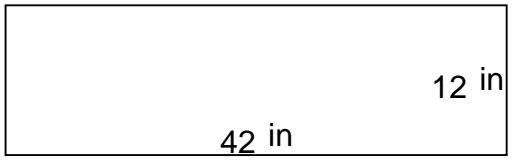

P = 108 in A = 504 in²

2.

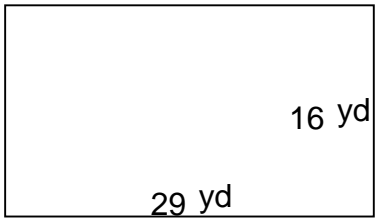

P = 90 yd A = 464 yd²

3.

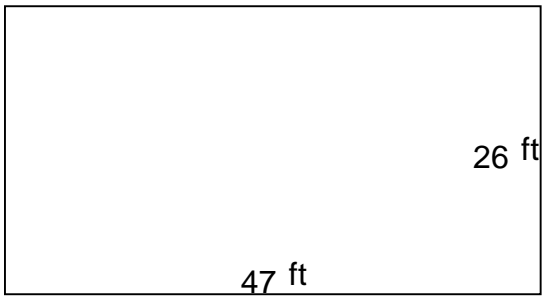

P = 146 ft A = 1,222 ft²

4.

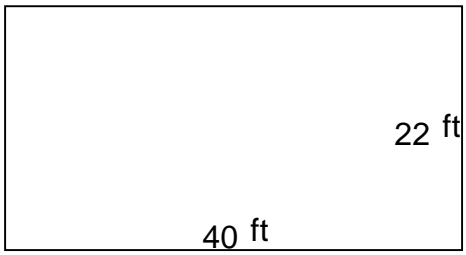

P = 124 ft A = 880 ft²

5.

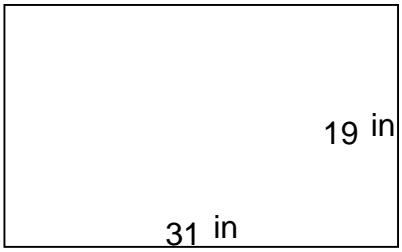

P = 100 in A = 589 in²

6.

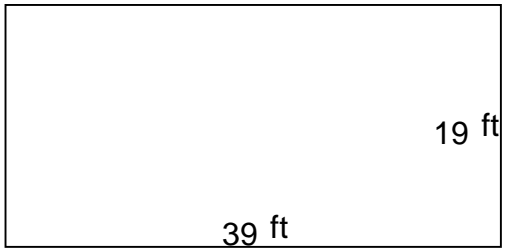

P = 116 ft A = 741 ft²

7.

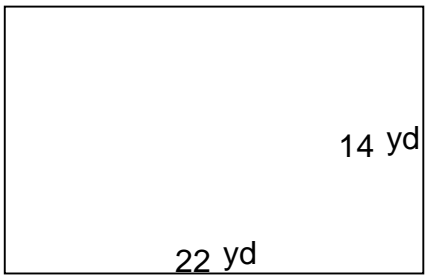

P = 72 yd A = 308 yd²

8.

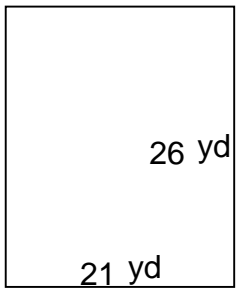

P = 94 yd A = 546 yd²

© www.k5learning.com