Rectangular prism - volume & surface area

Grade 6 Geometry Worksheet

Find the volume and surface area.

1.

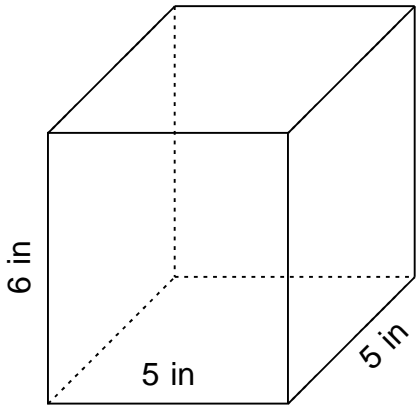

2.

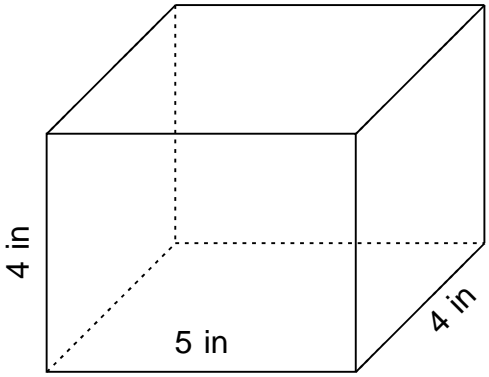

3.

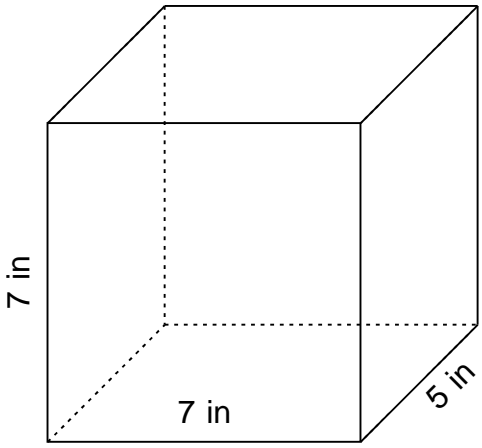

4.

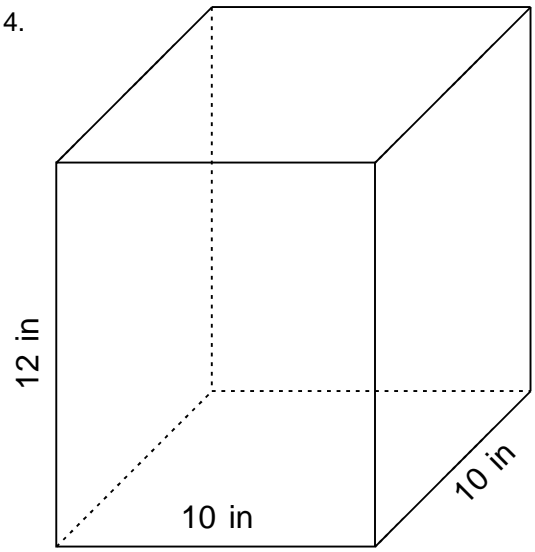

© www.k5learning.com

Rectangular prism - volume & surface area

Grade 6 Geometry Worksheet

Find the volume and surface area.

1.

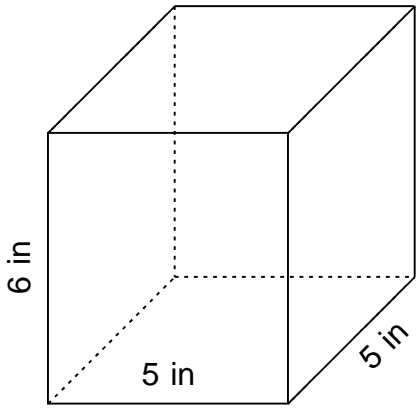

V = 150 in³ SA = 170 in²

2.

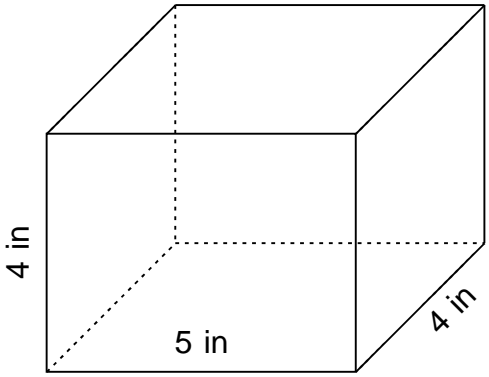

V = 80 in³ SA = 112 in²

3.

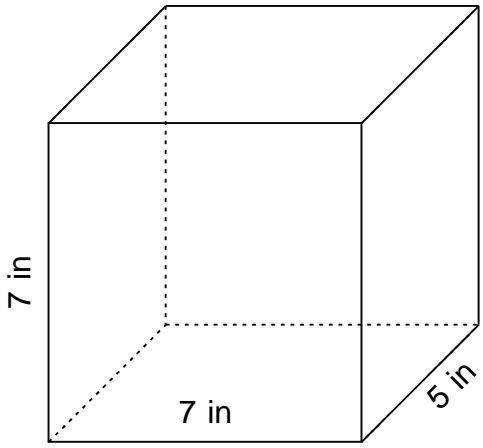

V = 245 in³ SA = 238 in²

4.

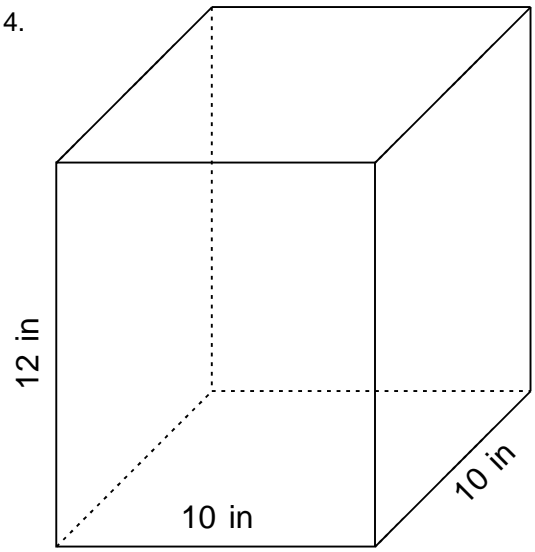

V = 1,200 in³ SA = 680 in²

© www.k5learning.com