Rectangular prism - volume & surface area

Grade 6 Geometry Worksheet

Find the volume and surface area.

1.

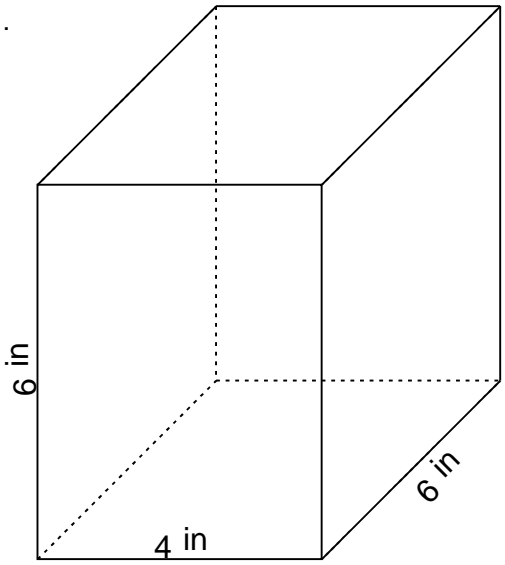

2.

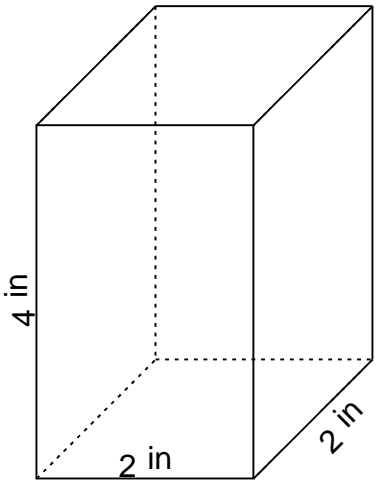

3.

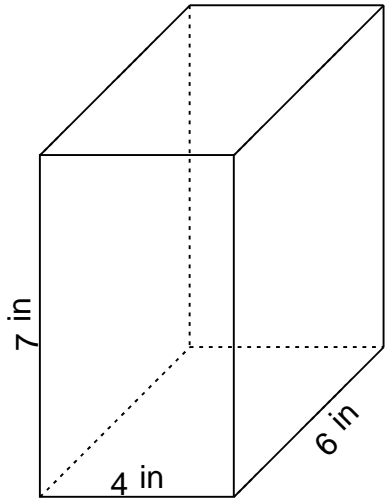

4.

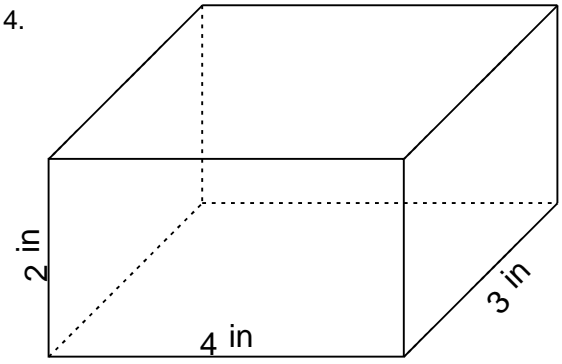

© www.k5learning.com

Rectangular prism - volume & surface area

Grade 6 Geometry Worksheet

Find the volume and surface area.

1.

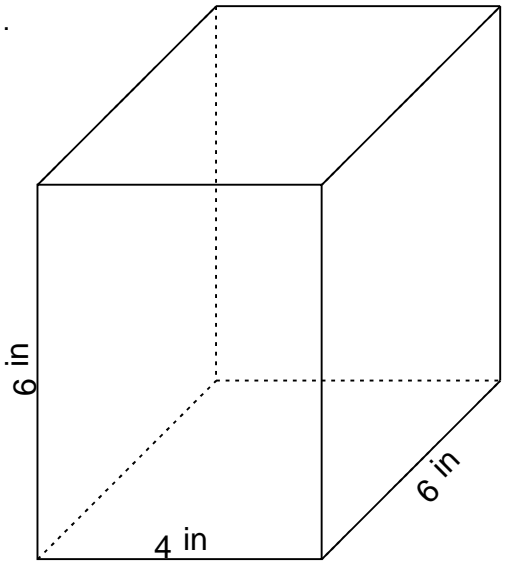

V = 144 in^3 SA = 168 in^2

2.

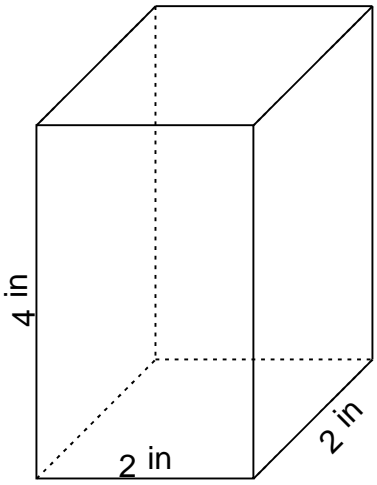

V = 16 in^3 SA = 40 in^2

3.

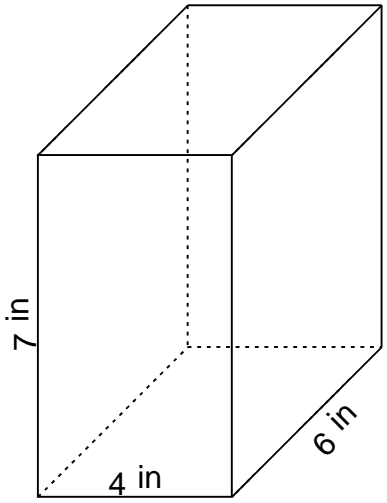

V = 168 in^3 SA = 188 in^2

4.

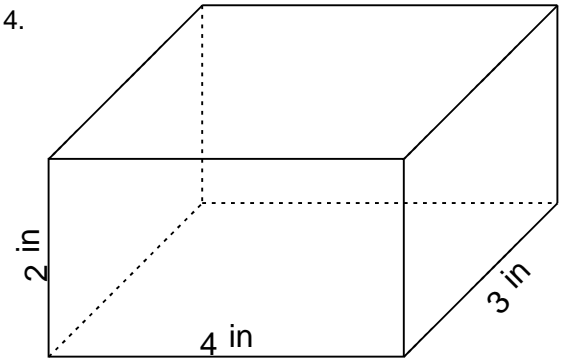

V = 24 in^3 SA = 52 in^2

© www.k5learning.com